Monster Word Problems Within 10

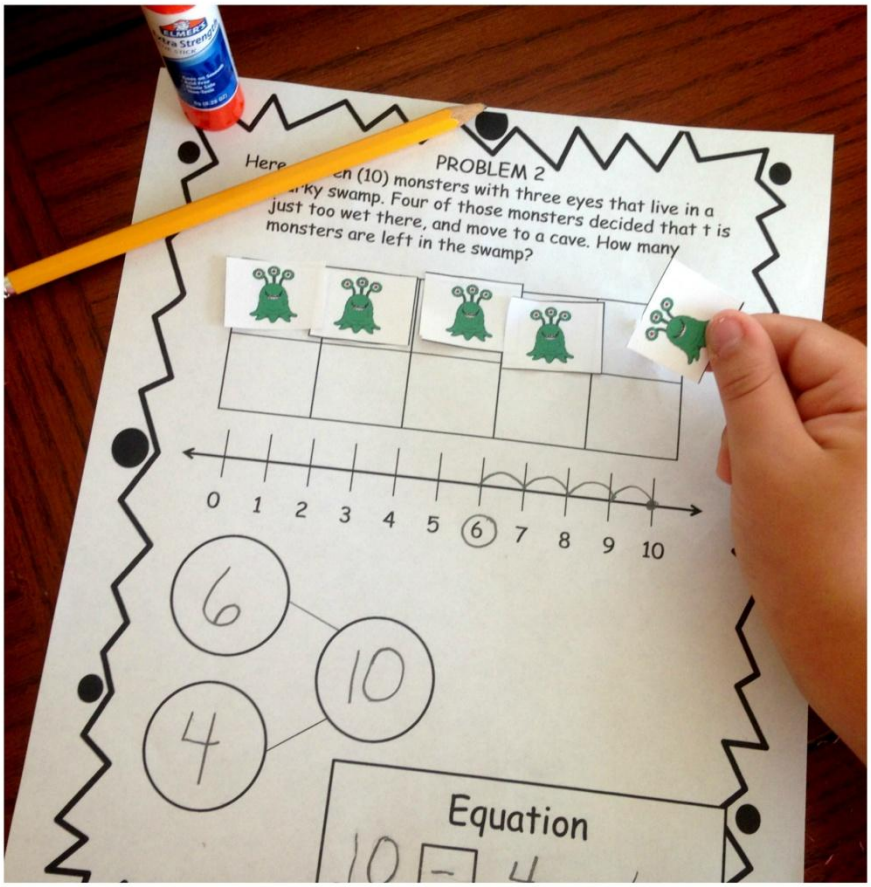

Free Monster Word Problems

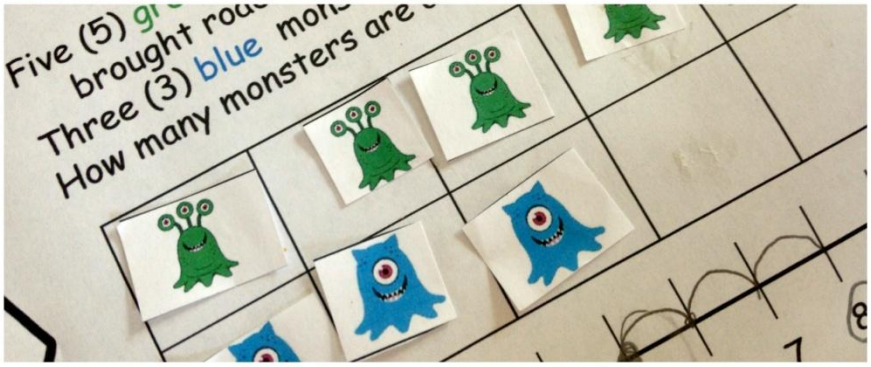

Check out more freebies at You've Got This

Directions:
Use the monsters provided on page 5 for problems 1,2, and 3. Use the monsters on page 9 for problems 4,5,and 6. Have students cut out the correct amount of monsters and put in the ten frame. They can cross off if subtracting or line them up to see how many more.

Have students use the number line and number bonds circle to prove their answer.

Use numbers from first three exercises to create an equation.

YOU MAY…
Print as many copies as you would like for your OWN personal use
Save this file on YOUR computer
Share on a blog, facebook page, ect as long as there is a direct link to You've Got This

PLEASE DO NOT…
Make copies to give to your fellow teachers or friends. Please share the link with them so they can download their own personal copy.
Save to any file that can be accessed by anyone besides you. This includes dropbox, 4shared, facebook groups, shared drives, ect
E-mail just the PDF
Claim this printable as your own
Post just the PDF on your blog, facebook page, ect
Sell or profit in any way from the PDF

Clip Art by Catherine S and

PROBLEM 1

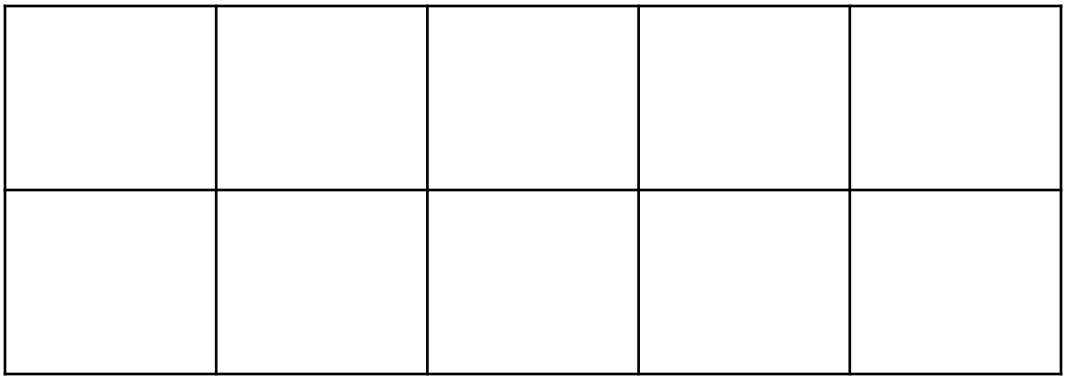

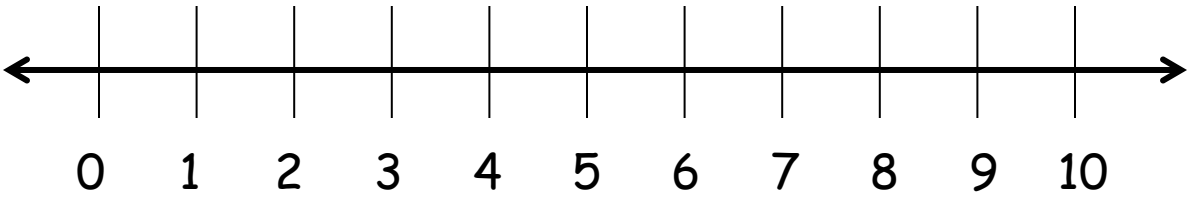

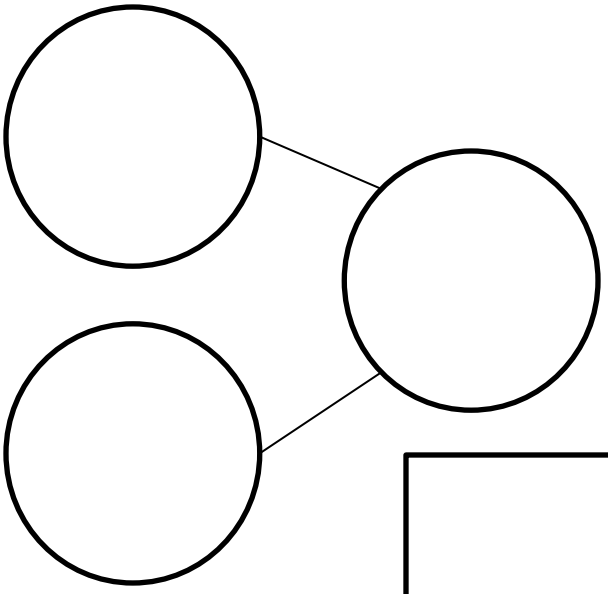

Five (5) green monsters came to the picnic and brought roaches.

Three (3) blue monster came and brought snails.

How many monsters are at the picnic?

Equation

_____ □ _____ = _____

PROBLEM 2

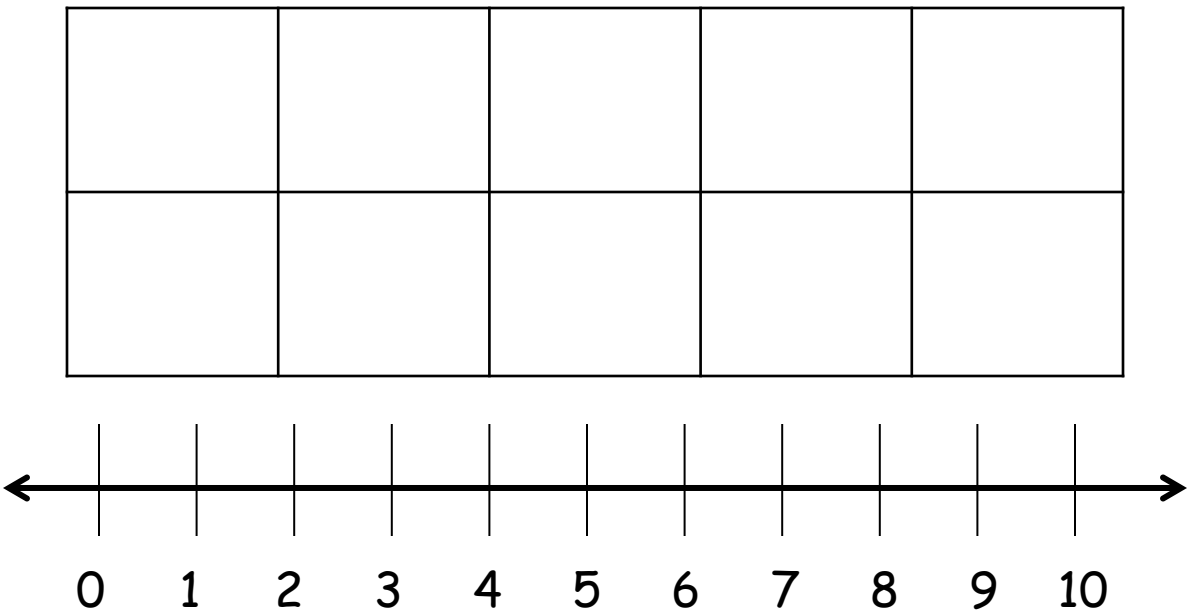

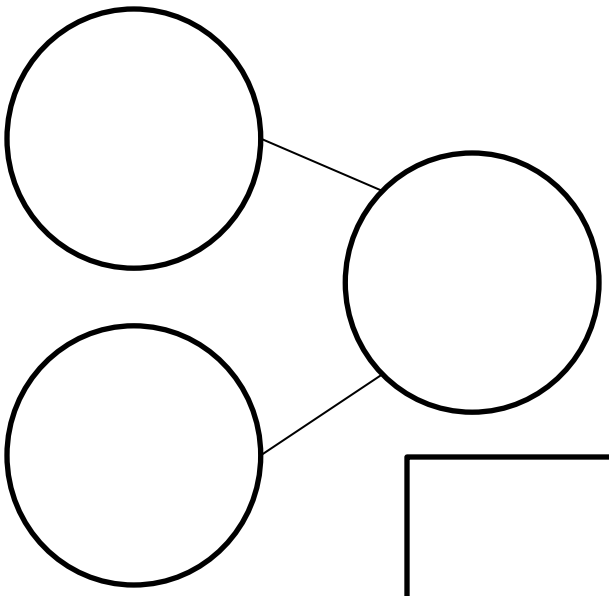

Here are ten (10) monsters with three eyes that live in a murky swamp. Four of those monsters decided that it is just too wet there, and move to a cave. How many monsters are left in the swamp?

Equation

_____ ☐ _____ = _____

PROBLEM 3

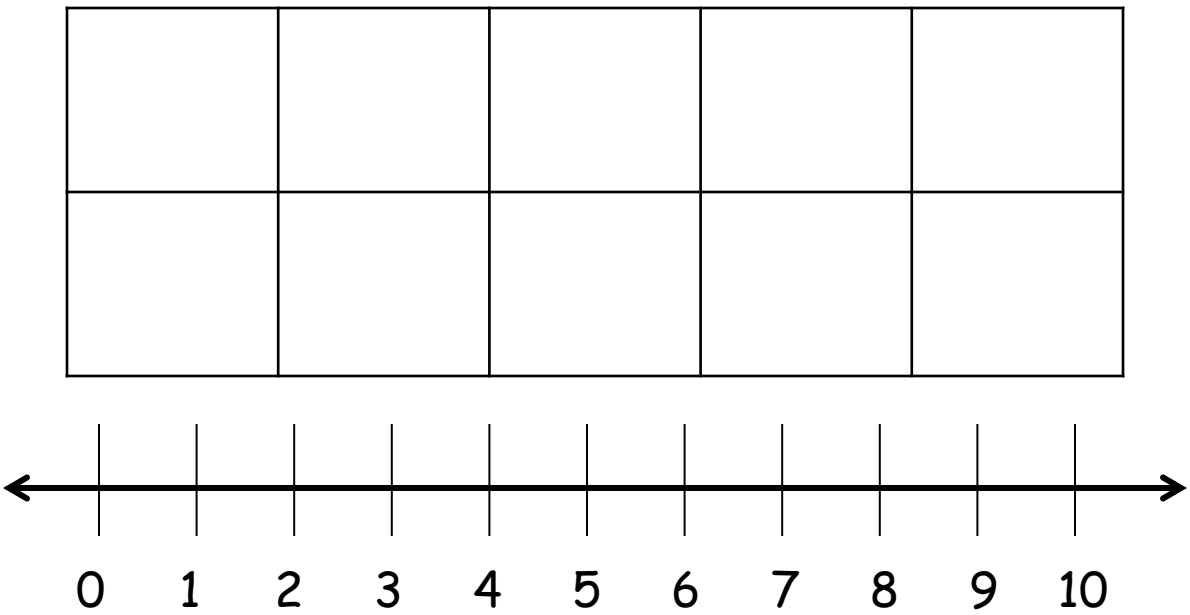

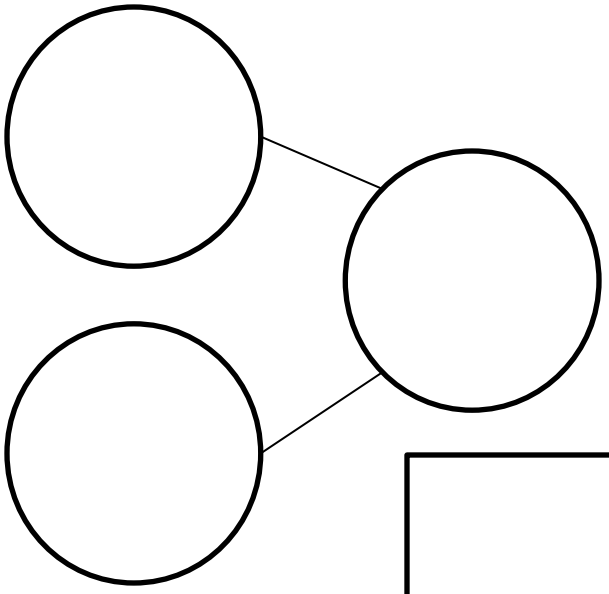

Five (5) yellow monsters go out to scare children and hide under beds. The other three (3) yellow monsters hide in closets. How many more monsters like hiding under the bed than in the closest?

Equation

_____ □ _____ = _____

Problem 1

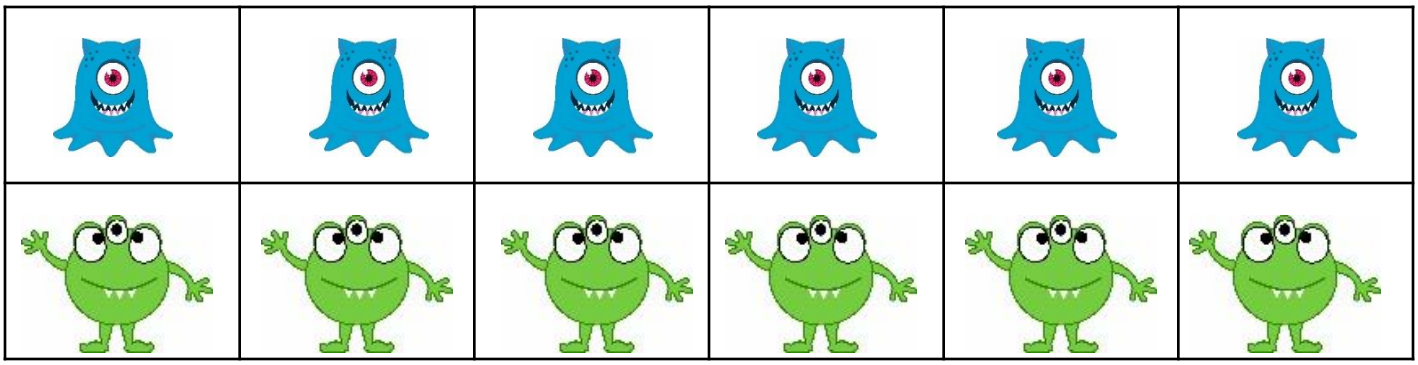

Problem 2

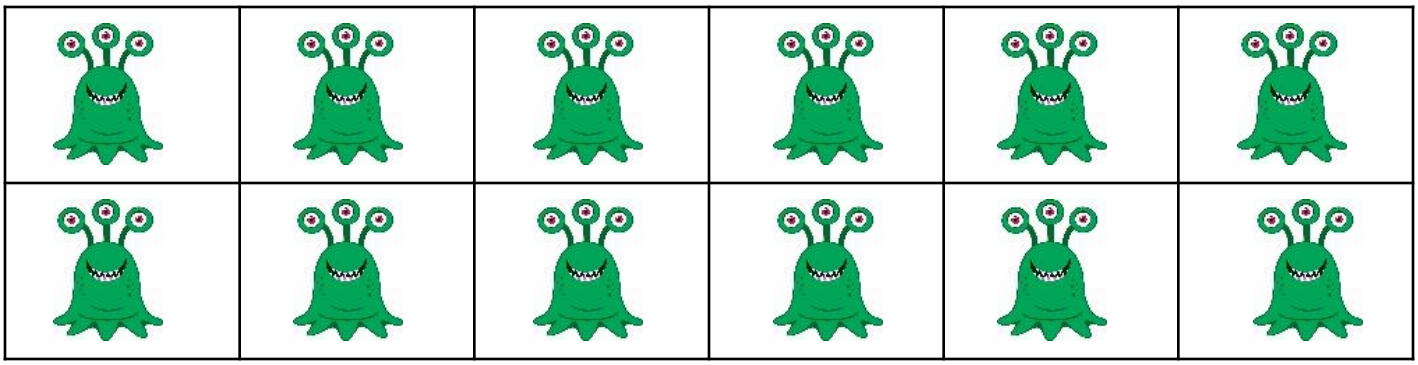

Problem 3

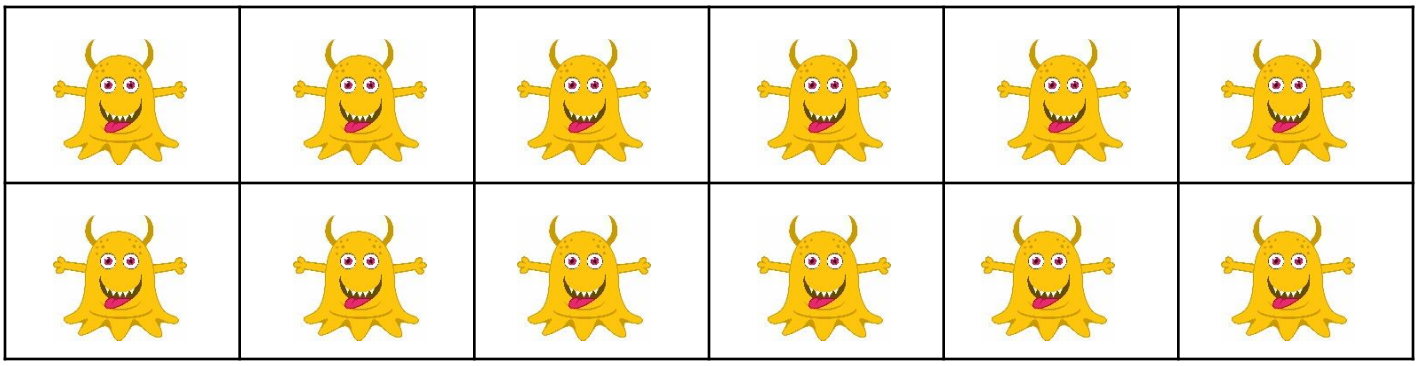

PROBLEM 4

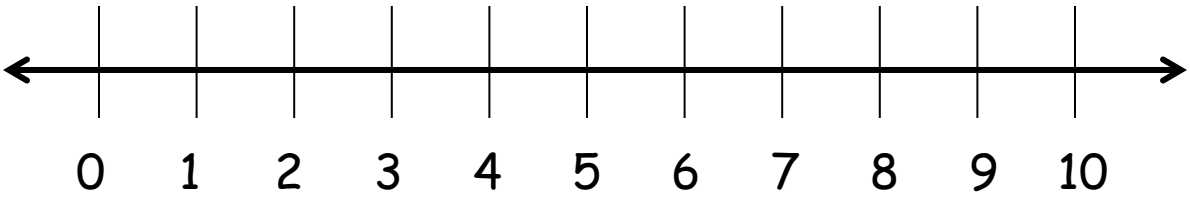

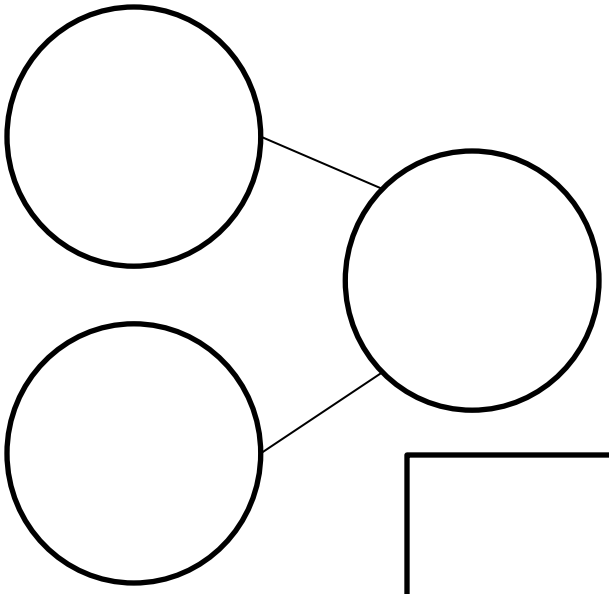

Four (4) purple monsters have dragons for pets. Three (3) green monsters have rattle snakes for pets. The two (2) yellow monsters don't have any pets. How many of the monsters have pets?

Equation

_____ □ _____ = _____

PROBLEM 5

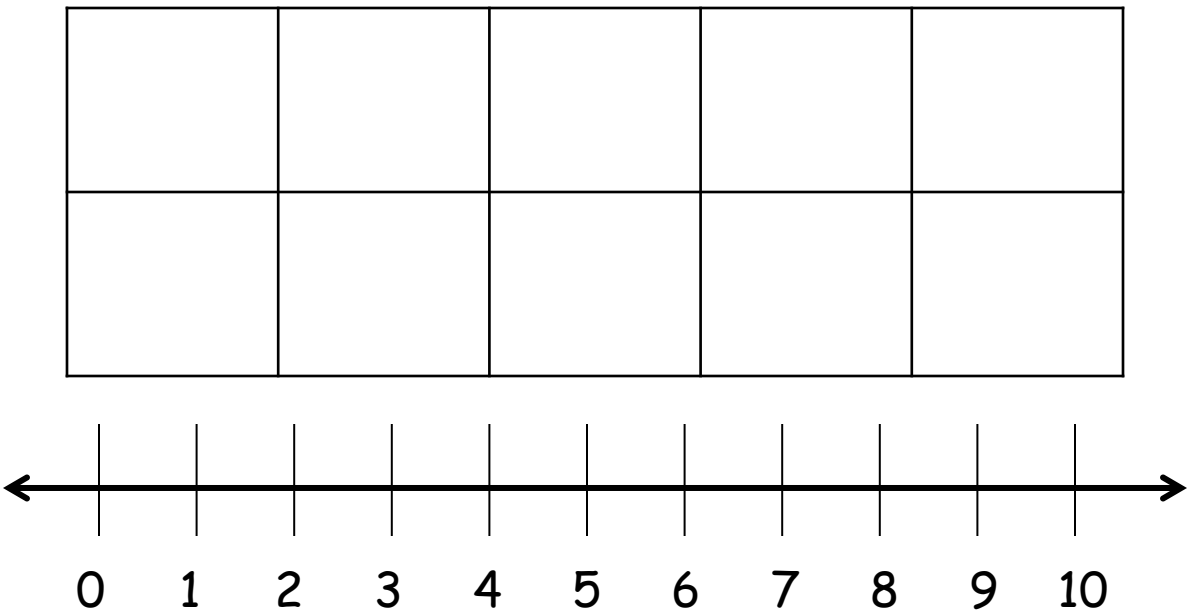

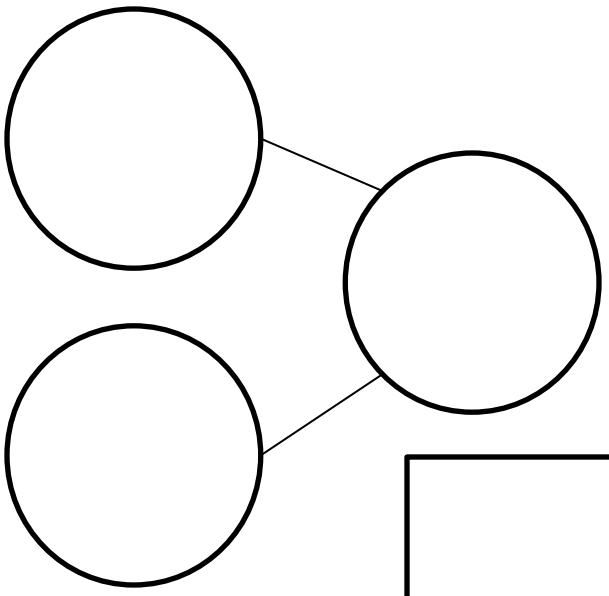

There are five (5) monsters with two arms and three (3) monsters with no arms. How many more monsters have three arms?

Equation

_____ □ _____ = _____

PROBLEM 6

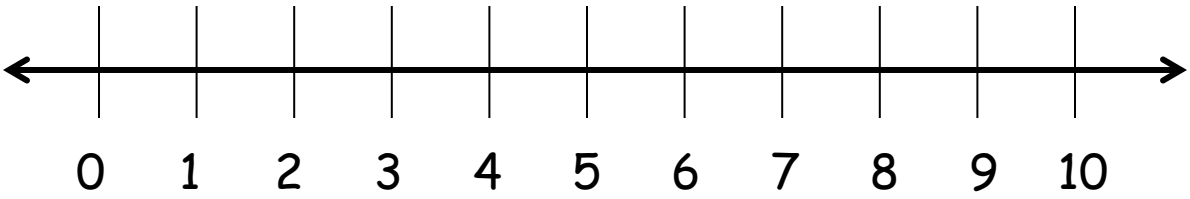

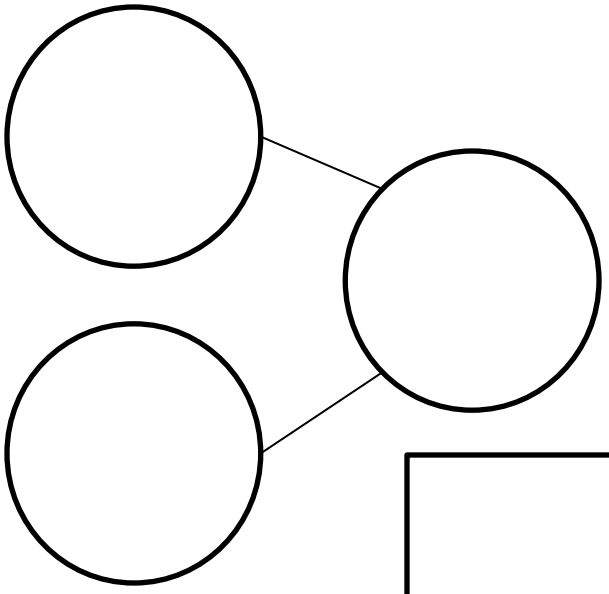

Ten monsters are at school to learn how to scary people. Three (3) get sick and have to go home. How many monsters are still at school?

Equation

_____ ☐ _____ = _____

Problem 4

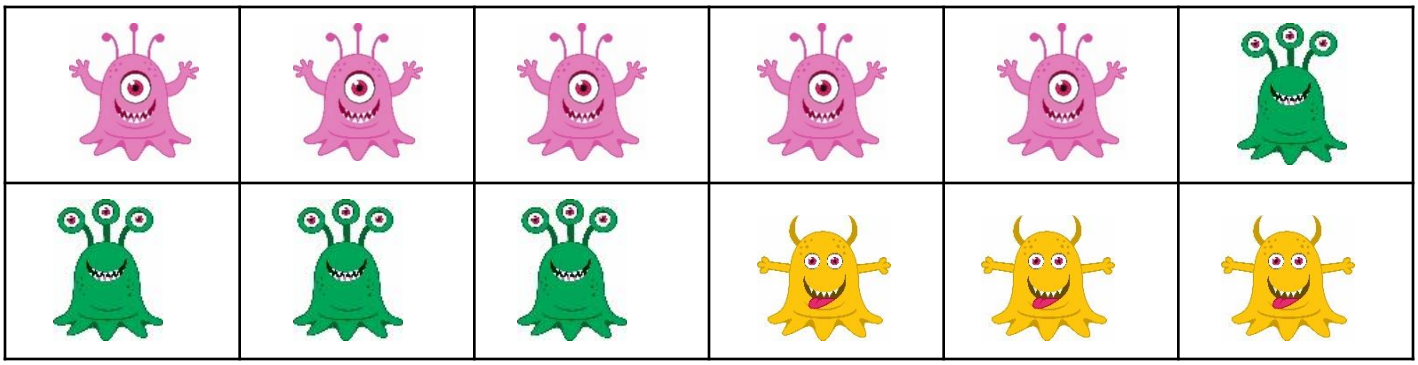

Problem 5

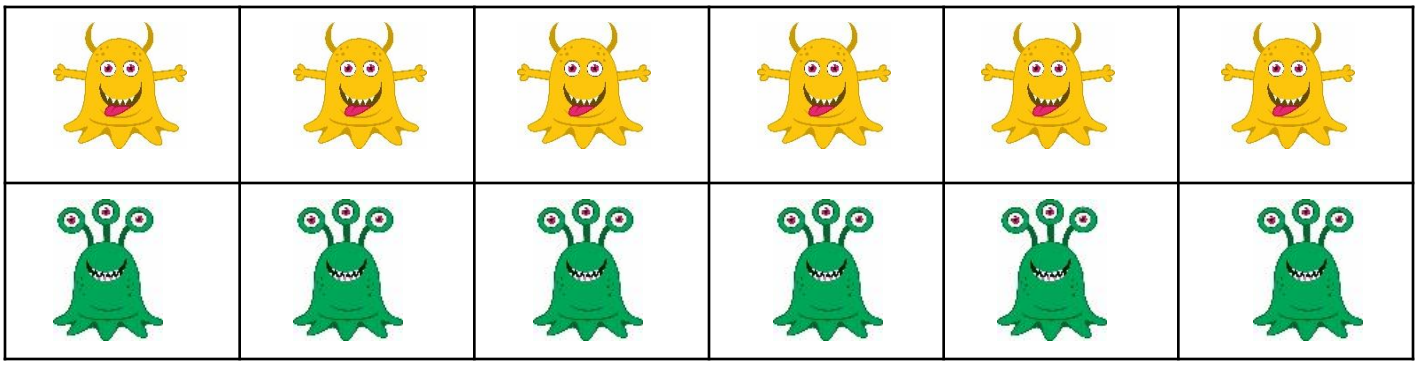

Problem 6

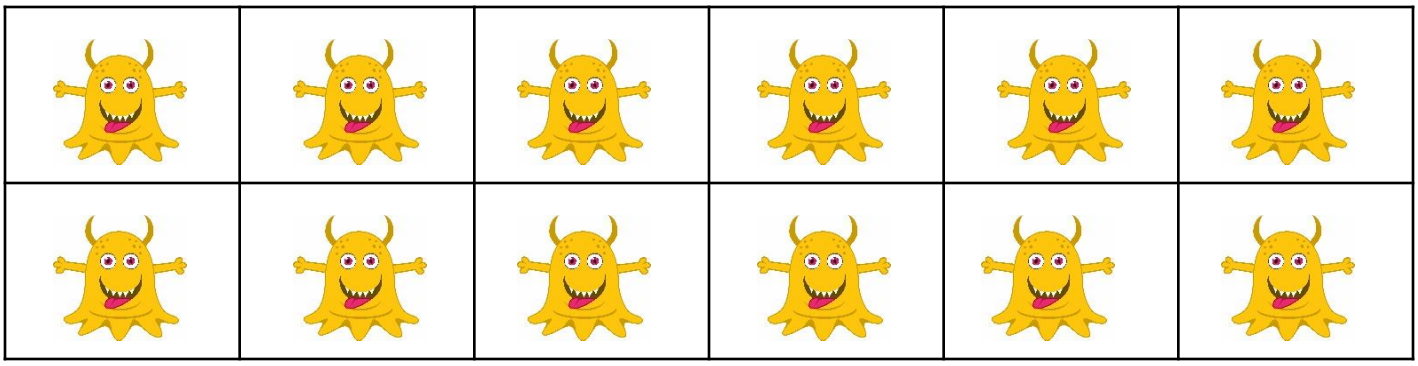