Determine the Products of 6 Times Multiplications

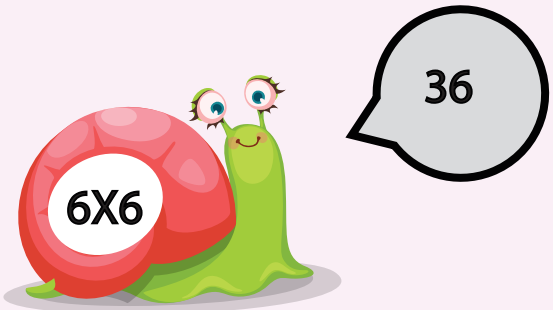

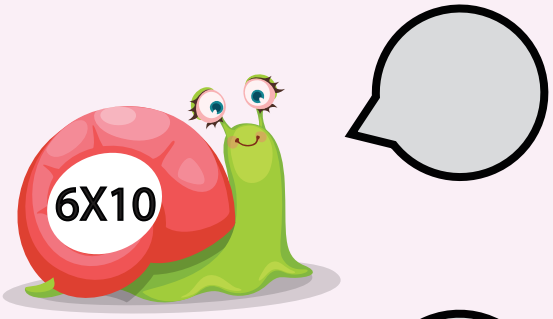

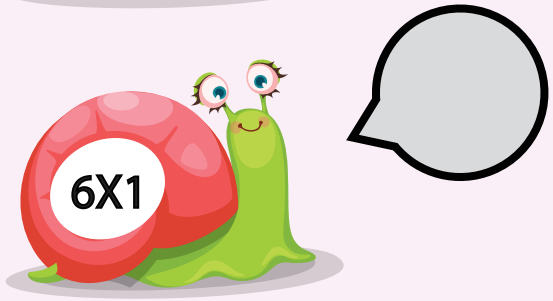

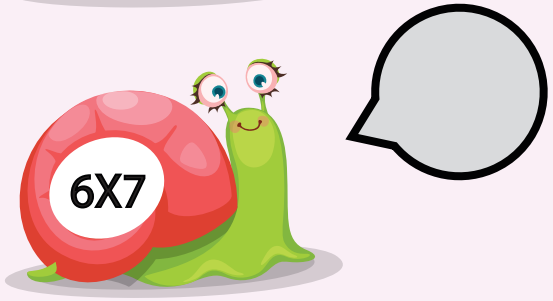

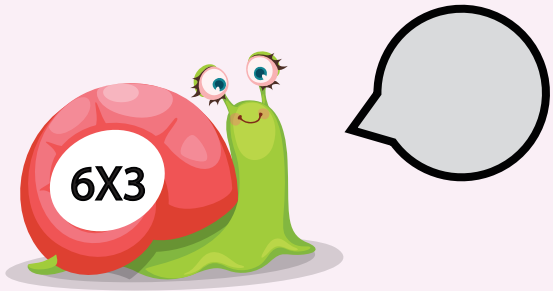

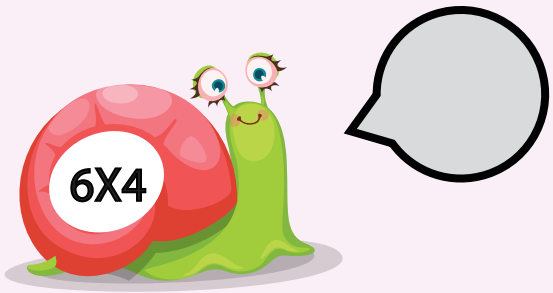

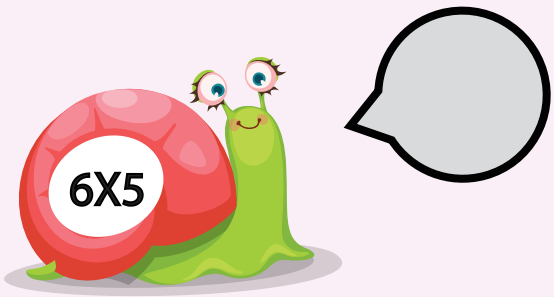

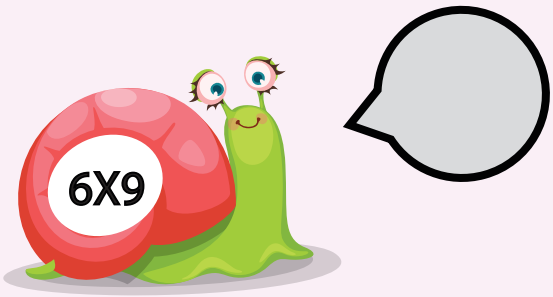

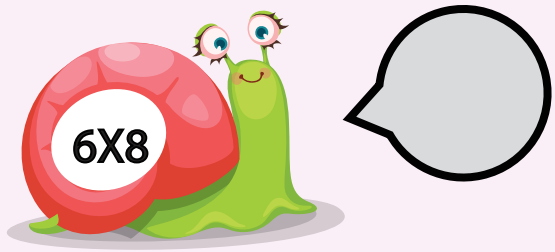

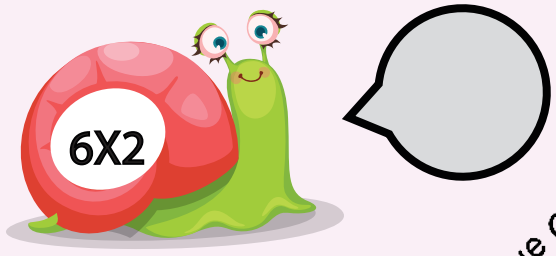

You've Got This Math

Math and More for Teachers and Parents

Determine the Products of 6 Times Multiplications

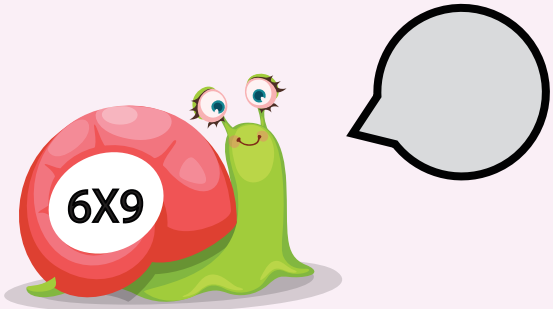

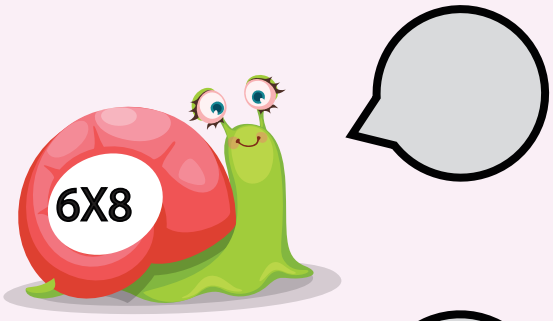

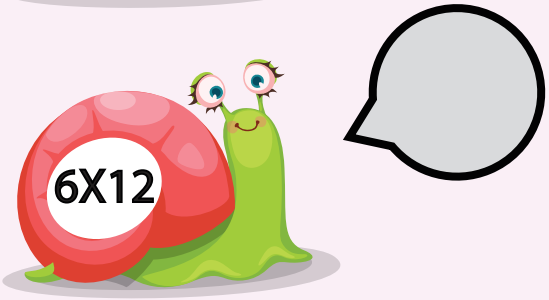

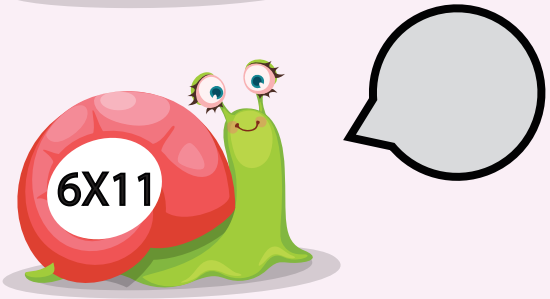

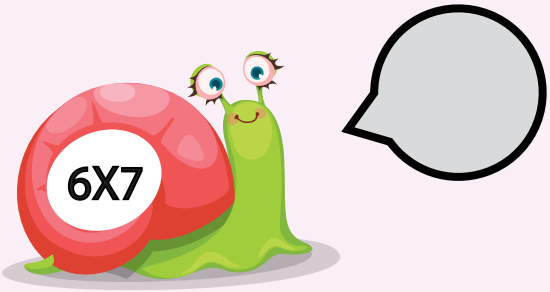

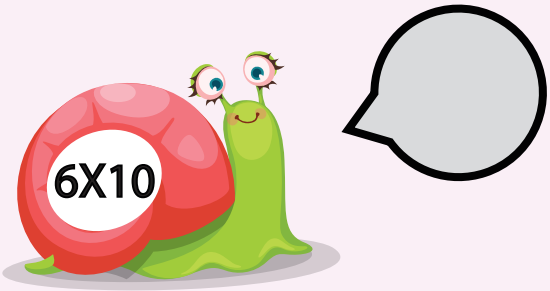

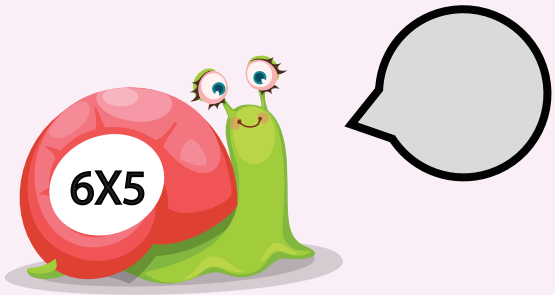

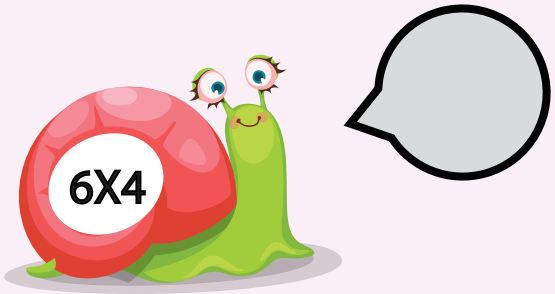

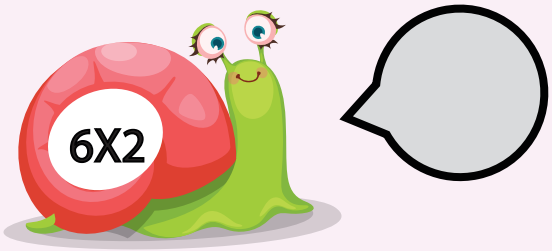

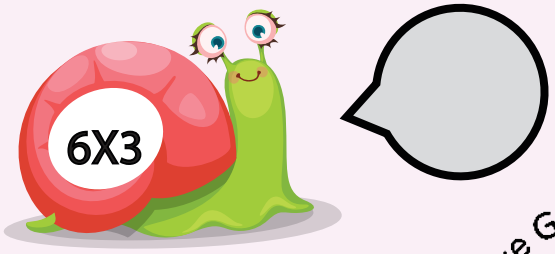

You've Got This Math

Math and More for Teachers and Parents