Identify the Following Polygons and Write the Number of Sides for Each of Them

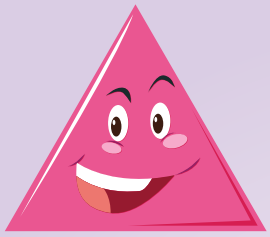	Polygon Type _____ Number of Sides _____
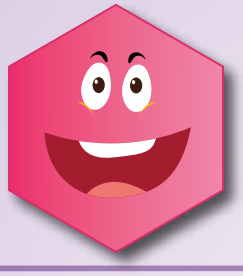	Polygon Type _____ Number of Sides _____
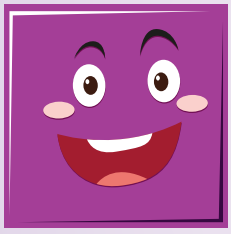	Polygon Type _____ Number of Sides _____
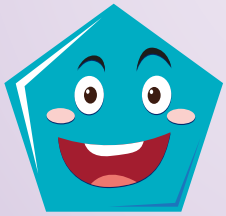	Polygon Type _____ Number of Sides _____
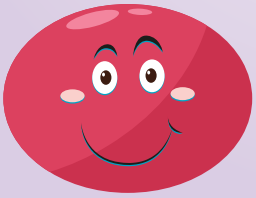	Polygon Type _____ Number of Sides _____

You've Got This Math

Math and More for Teachers and Parents

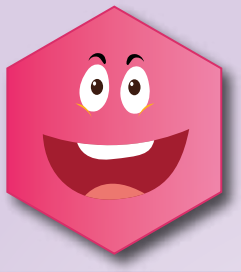	Polygon Type _____ Number of Sides _____
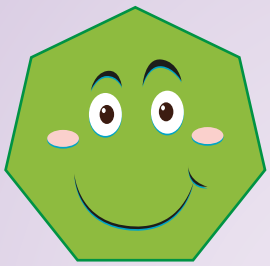	Polygon Type _____ Number of Sides _____
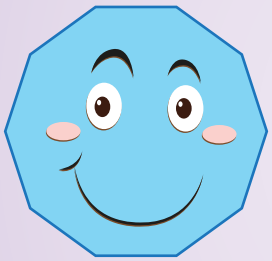	Polygon Type _____ Number of Sides _____
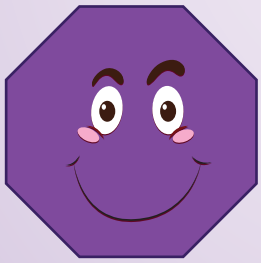	Polygon Type _____ Number of Sides _____
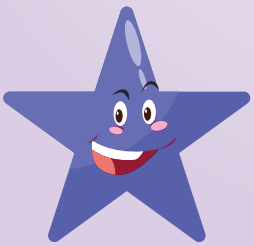	Polygon Type _____ Number of Sides _____

You've Got This Math

Math and More for Teachers and Parents