# Identify the Following Solid Shapes and Write Their Correct Names

1. 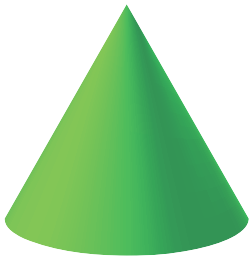

_____

2. 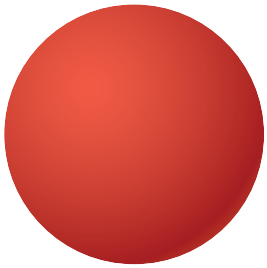

_____

3. 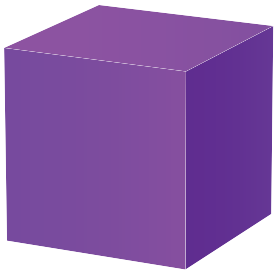

_____

4. 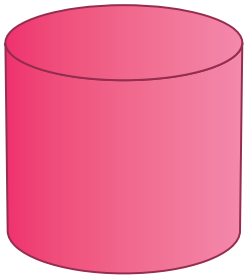

_____

5. 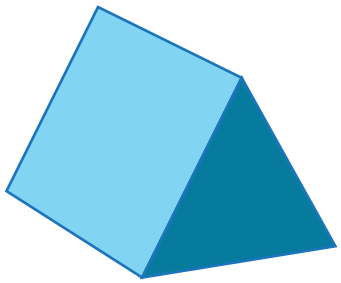

_____

6. 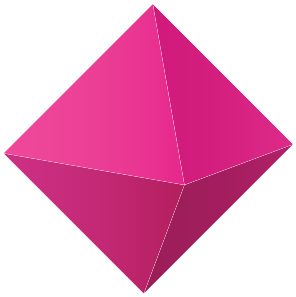

_____

| | | |
|---|---|---|
| Prism | Cylinder | Cone |
| Cube | Rectangular Prism | Sphere |

You've Got This Math
Math and More for Teachers and Parents