Multiplication and Division of Base Ten Blocks

8x10

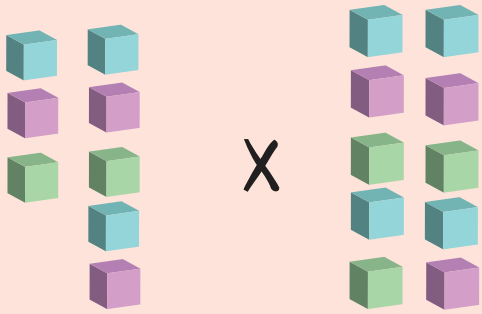

9x15

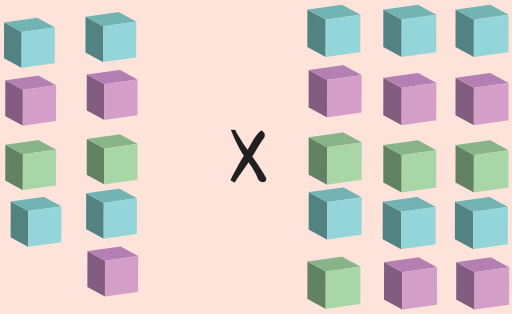

4x18

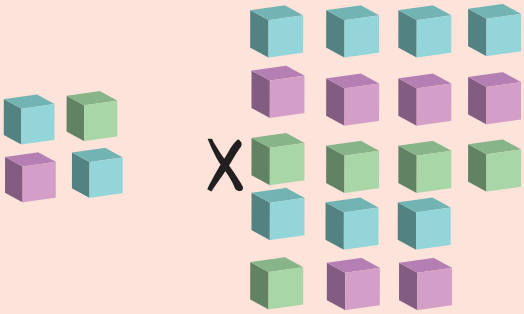

10x8

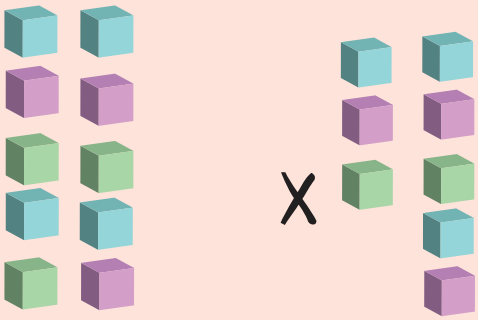

15x6

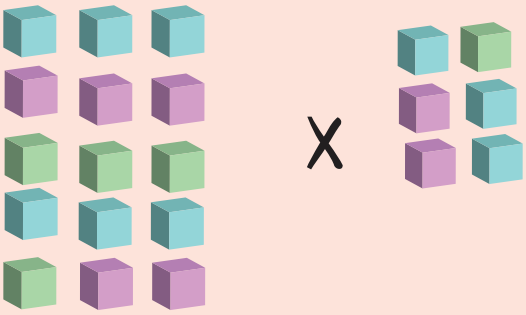

You've Got This Math

Math and More For Teachers and Parents

Multiplication and Division of Base Ten Blocks

16÷4 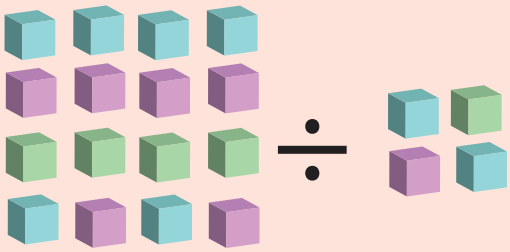 =

18÷6 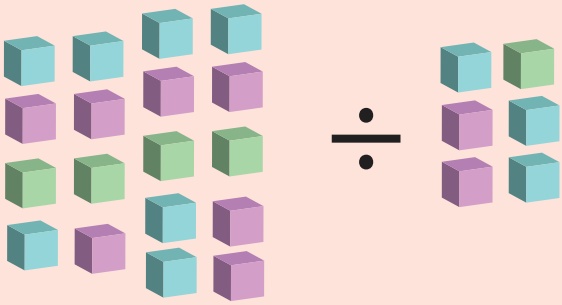 =

25÷5 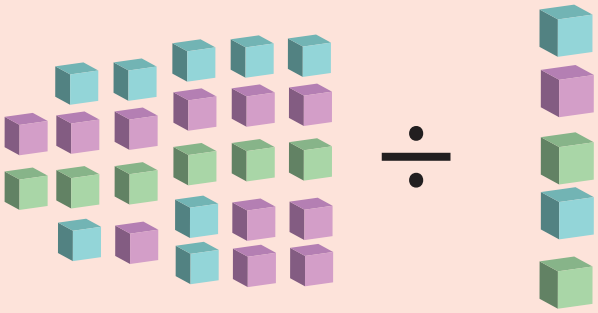 =

30÷3 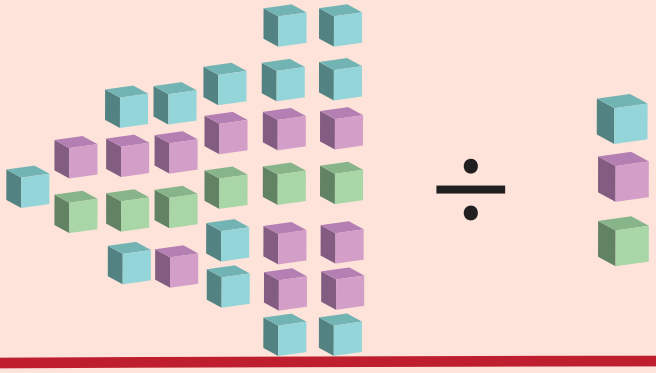 =

80÷5 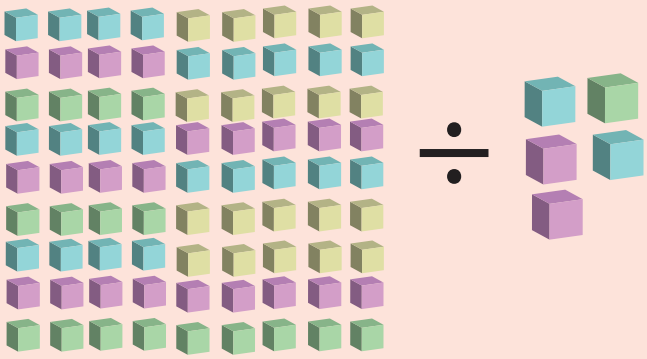 =

You've Got This Math