Count the dots and Find the 9x Multiplication Expression

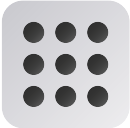	
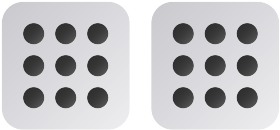	
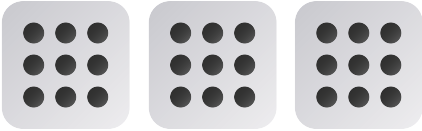	
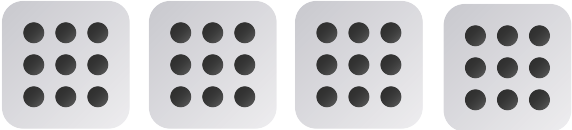	
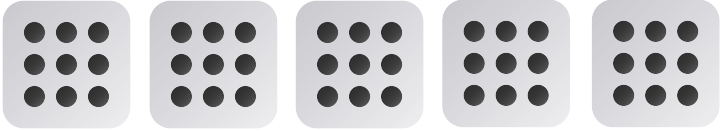	

You've Got This Math
Math and More For Teachers and Parents

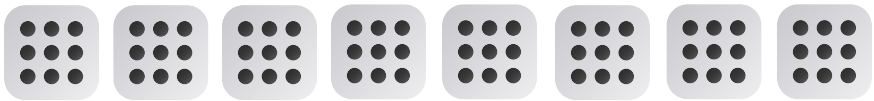	
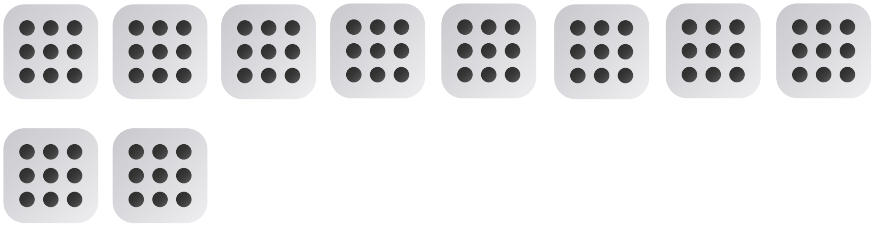	
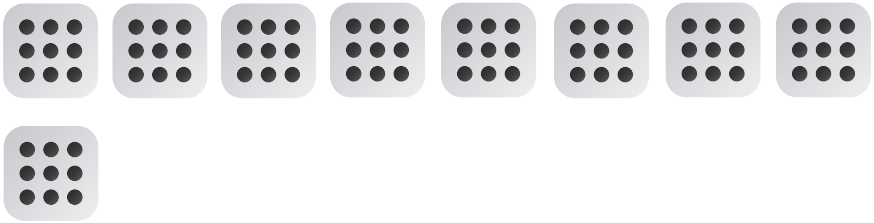	
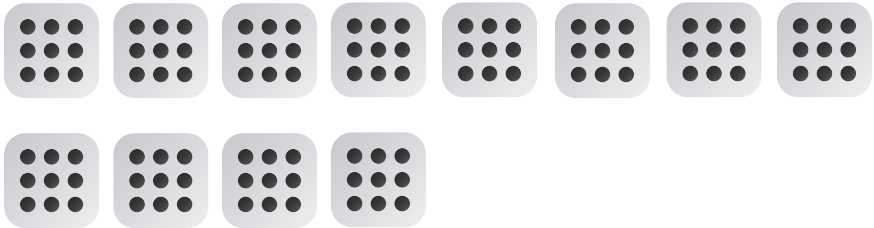	
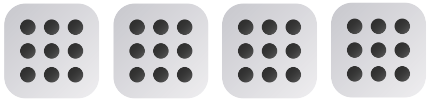	

You've Got This Math
Math and More For Teachers and Parents

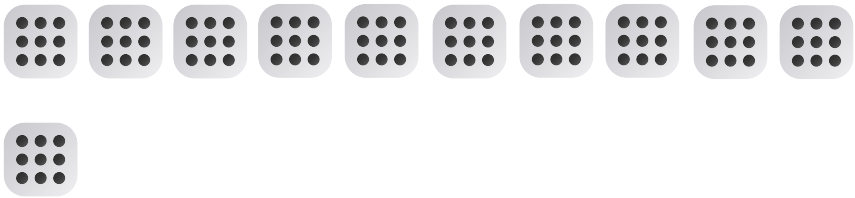	
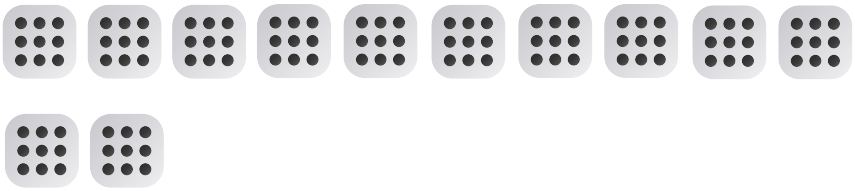	
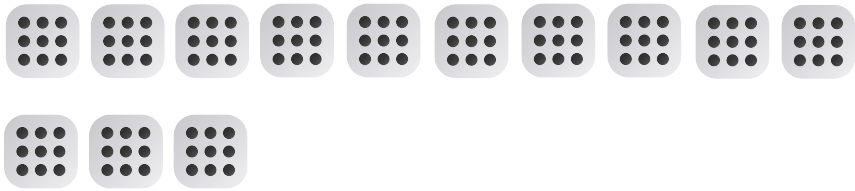	
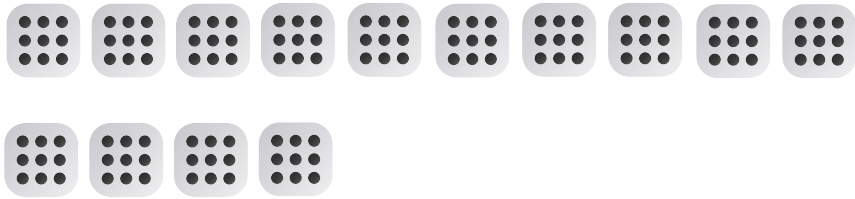	
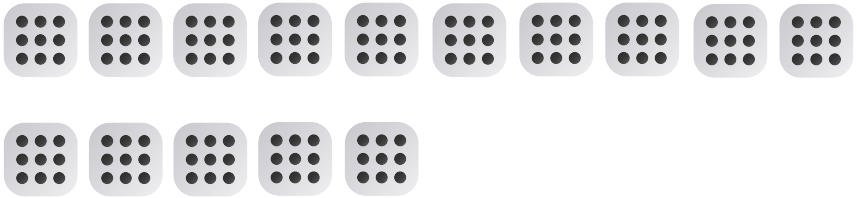	

You've Got This Math
Math and More For Teachers and Parents

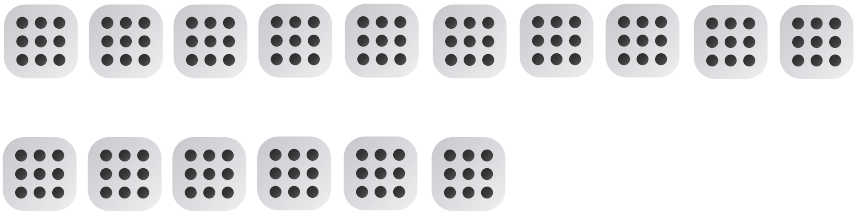	
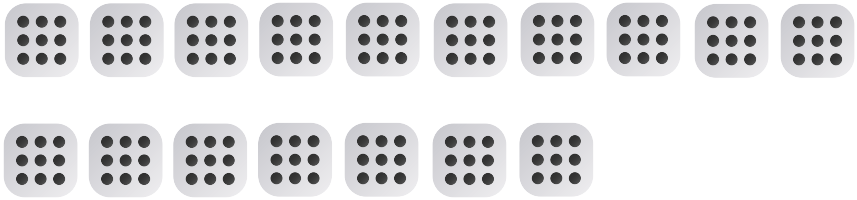	
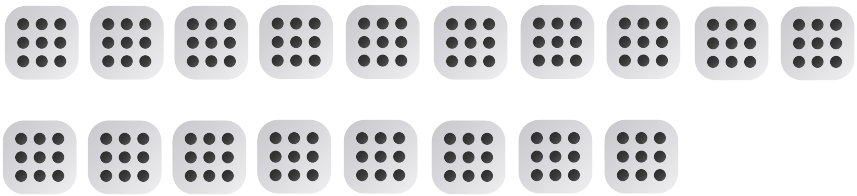	
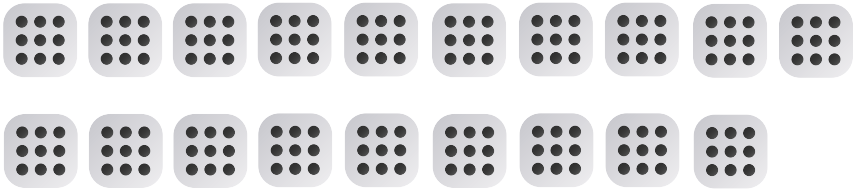	
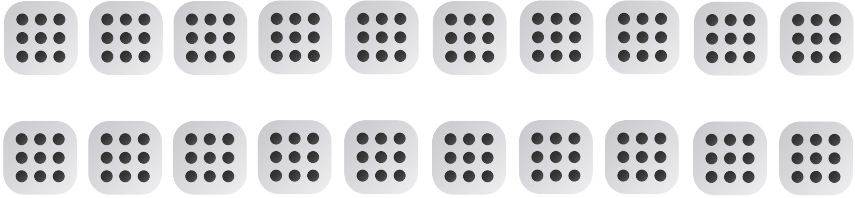	

You've Got This Math
Math and More For Teachers and Parents

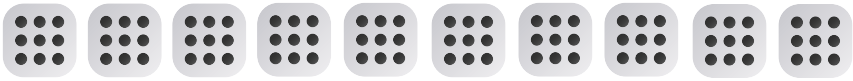	
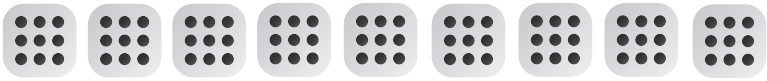	
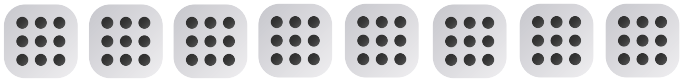	
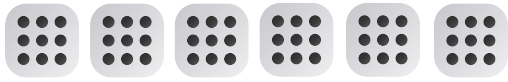	
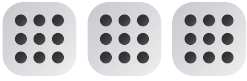	

You've Got This Math
Math and More For Teachers and Parents