Missing Addends Butterfly Game

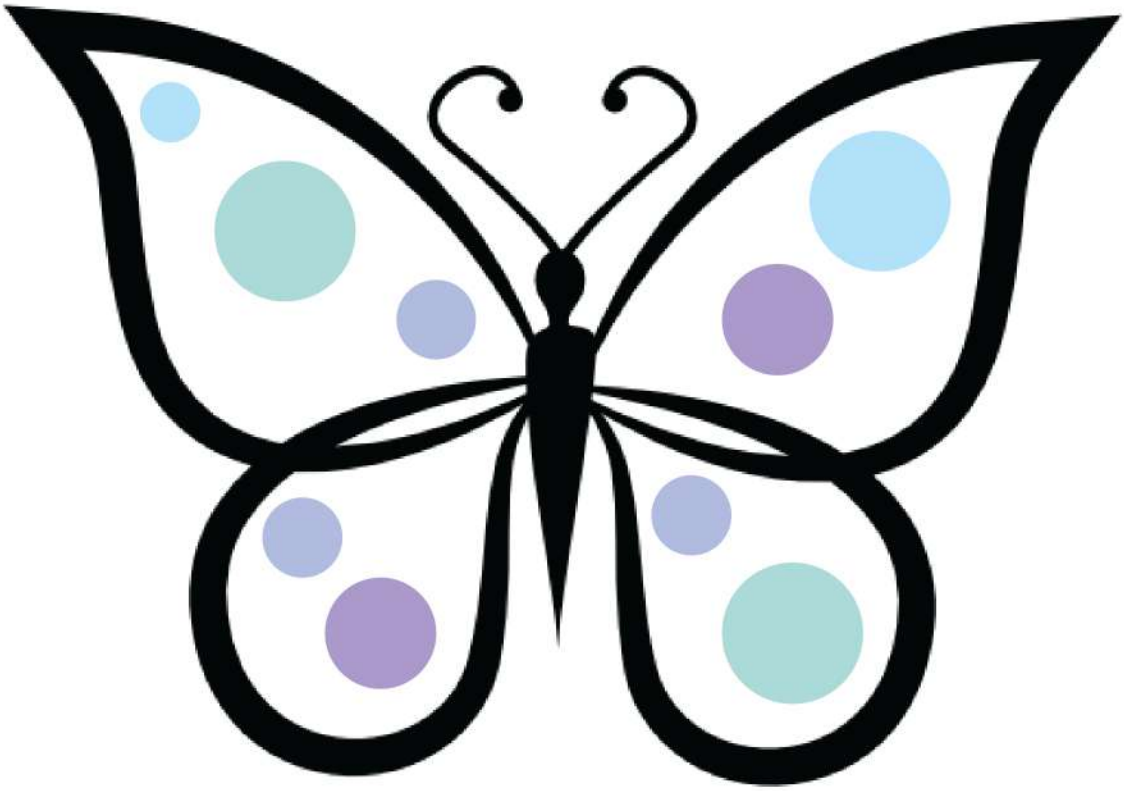

7+____=9

You've Got This Math

Math and More for Teachers and Parents

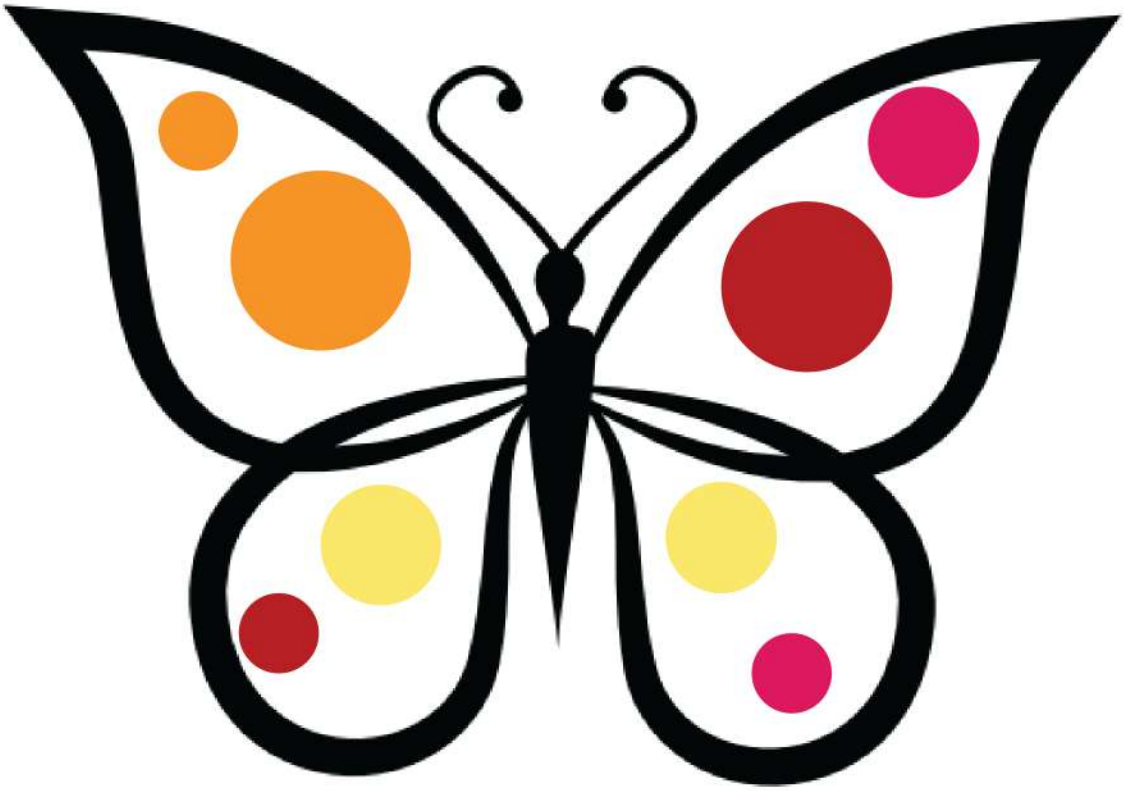

5+____=8

You've Got This Math
Math and More for Teachers and Parents

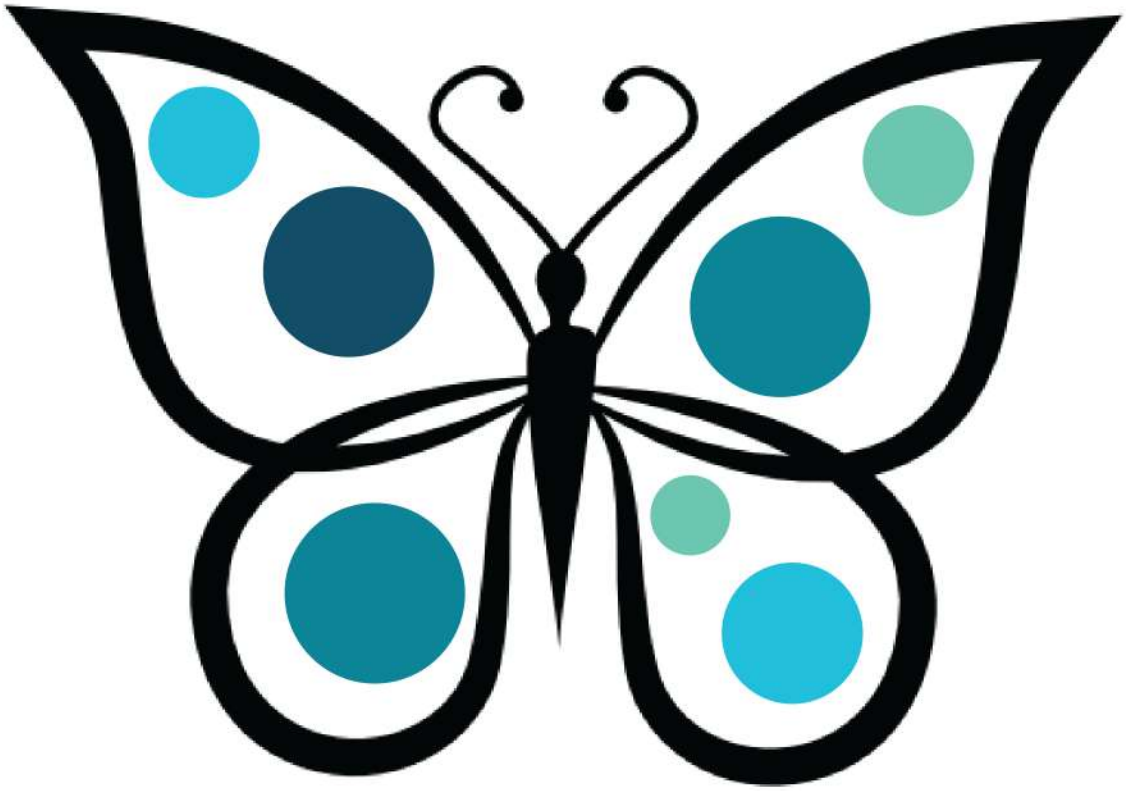

2+____=7

You've Got This Math
Math and More for Teachers and Parents

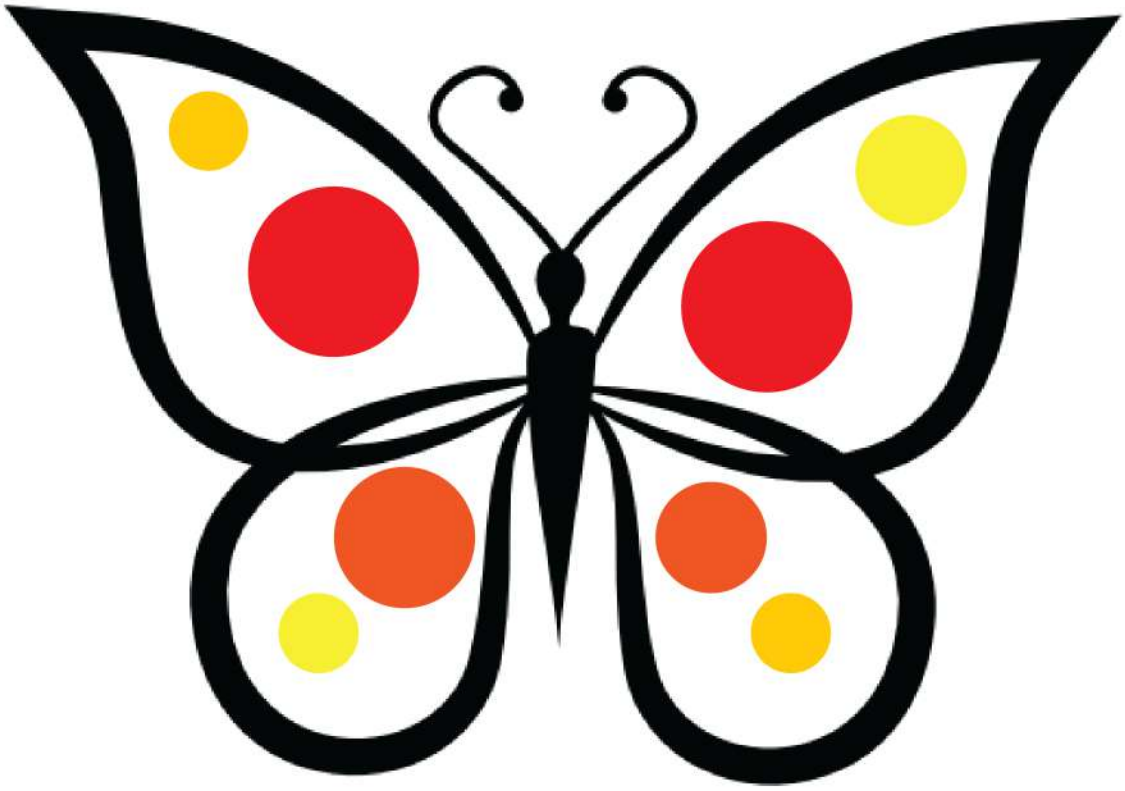

$4 + \_\_\_\_ = 8$

You've Got This Math
Math and More for Teachers and Parents

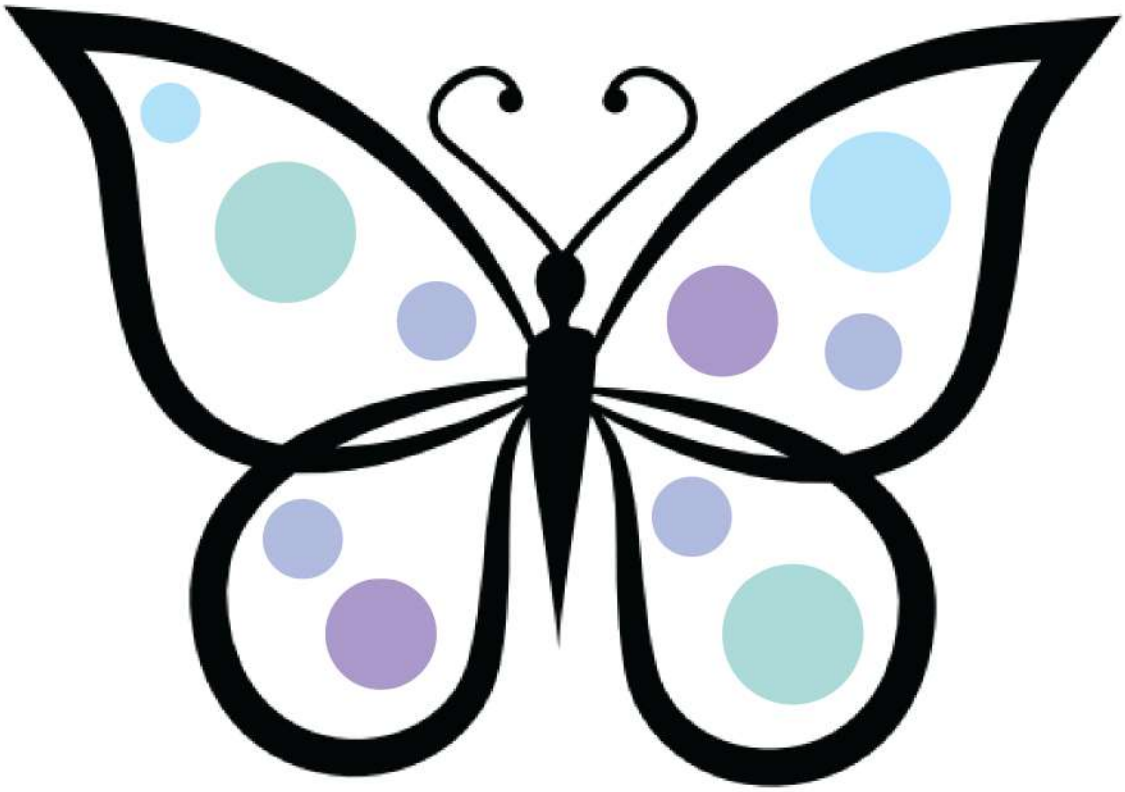

3+____=10

You've Got This Math
Math and More for Teachers and Parents

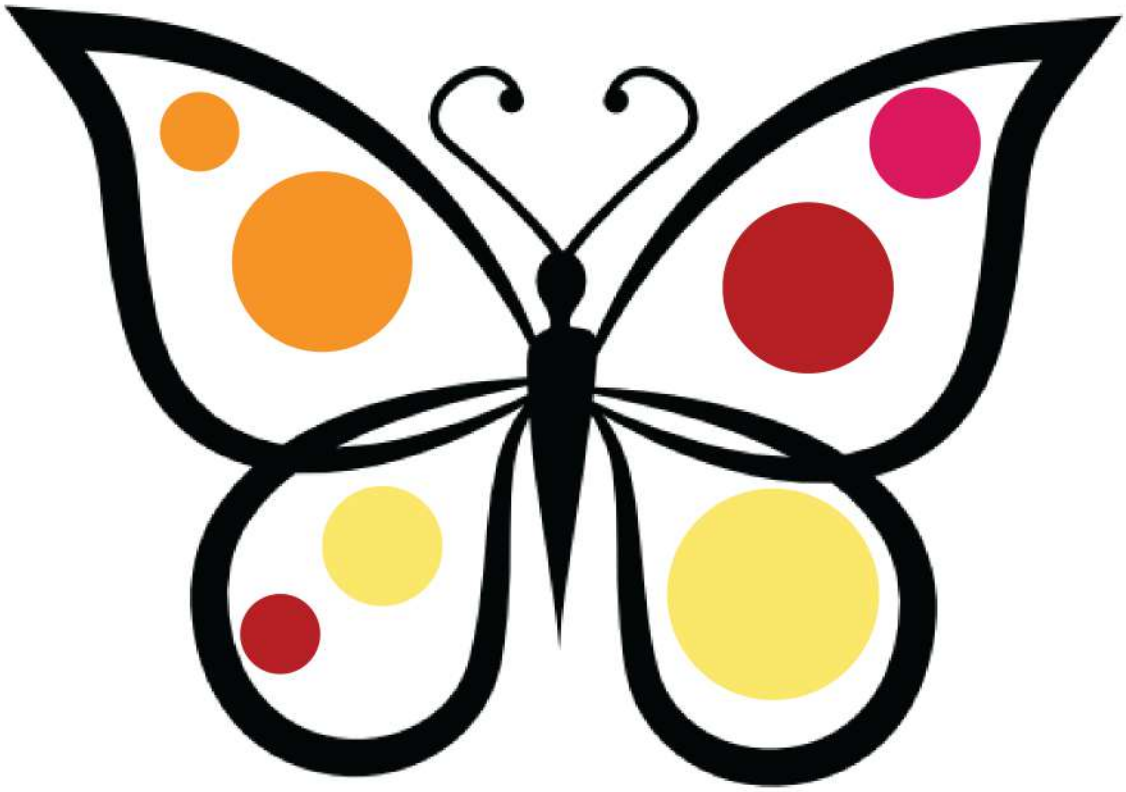

4+____=7

You've Got This Math
Math and More for Teachers and Parents

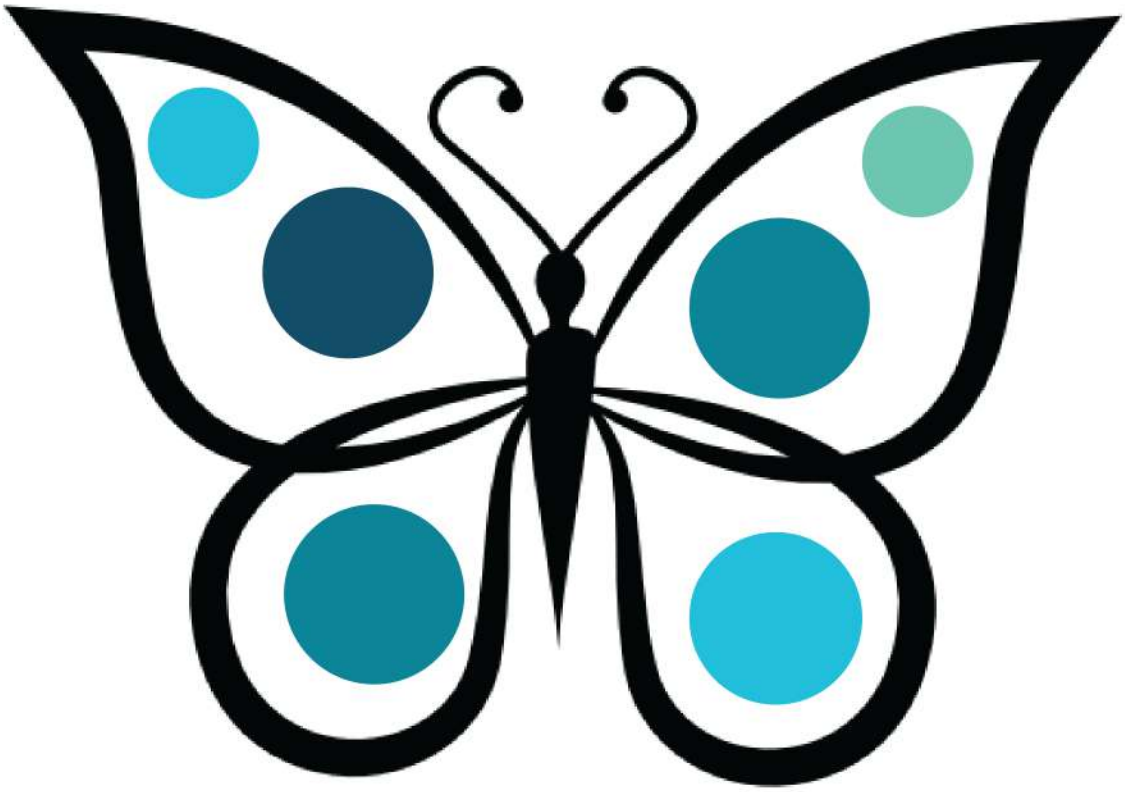

3+____=6

You've Got This Math
Math and More for Teachers and Parents

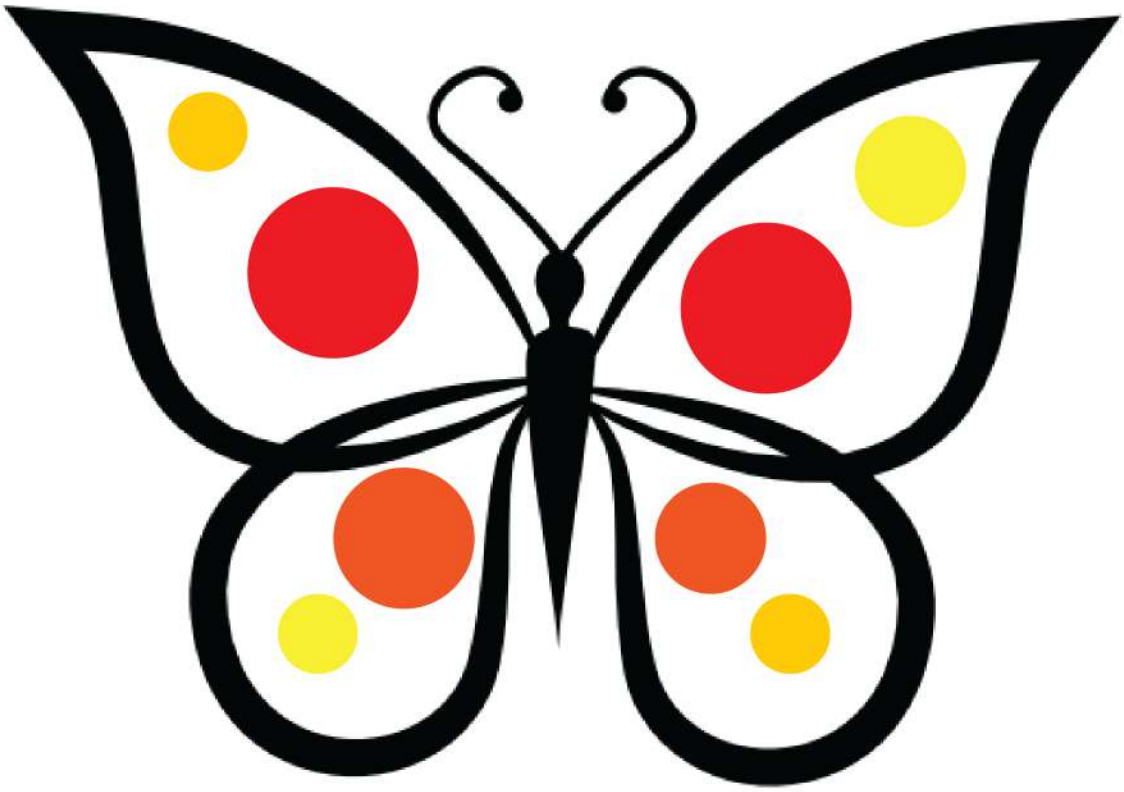

3+____=8

You've Got This Math
Math and More for Teachers and Parents

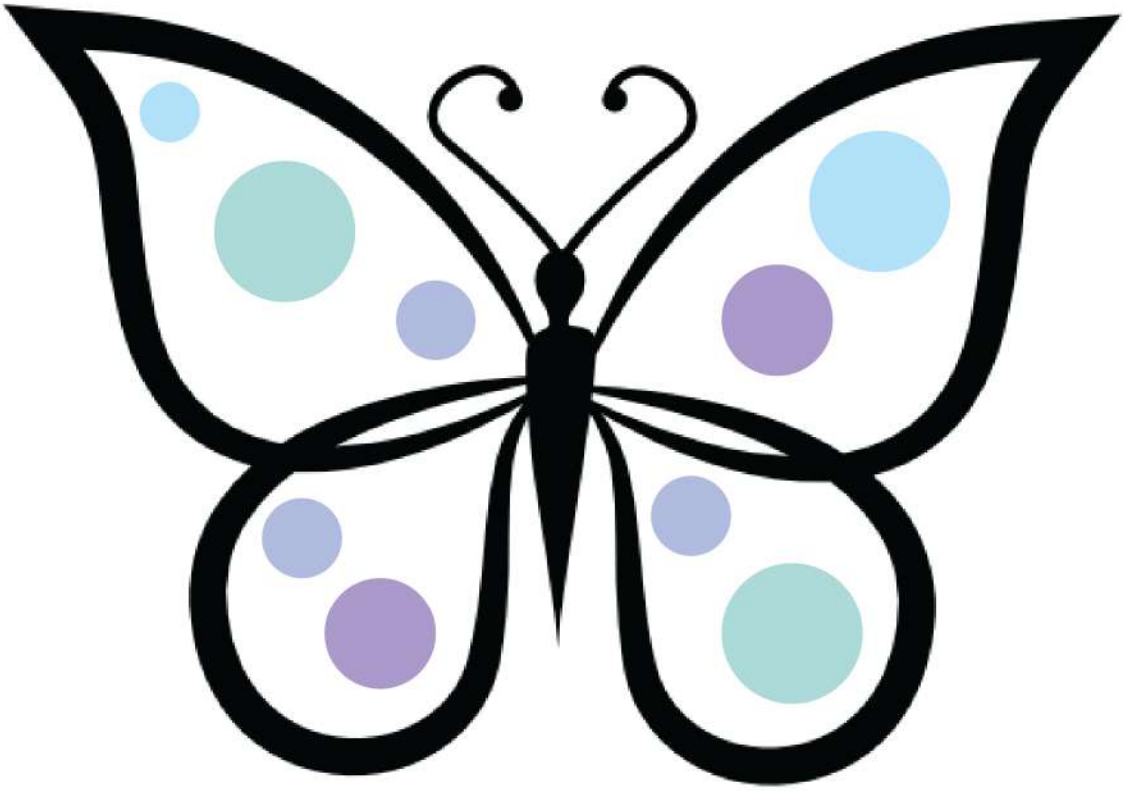

4+____=9

You've Got This Math
Math and More For Teachers and Parents

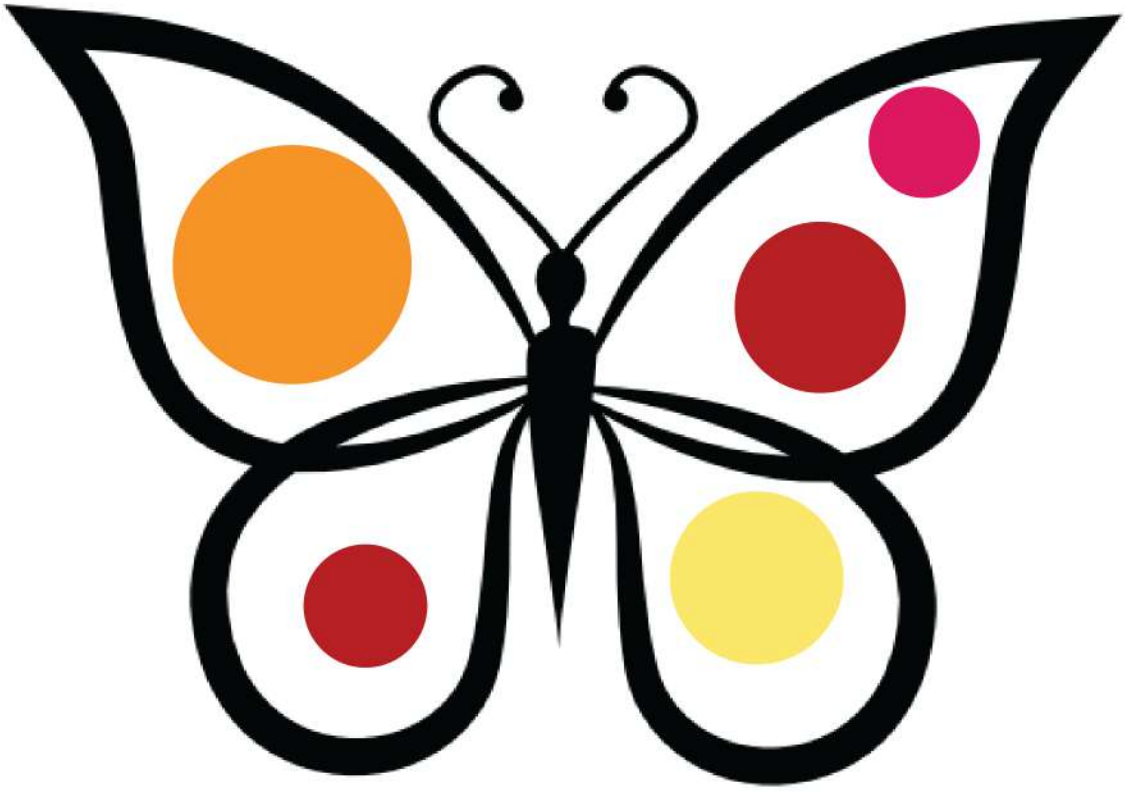

1+____=5

You've Got This Math
Math and More for Teachers and Parents

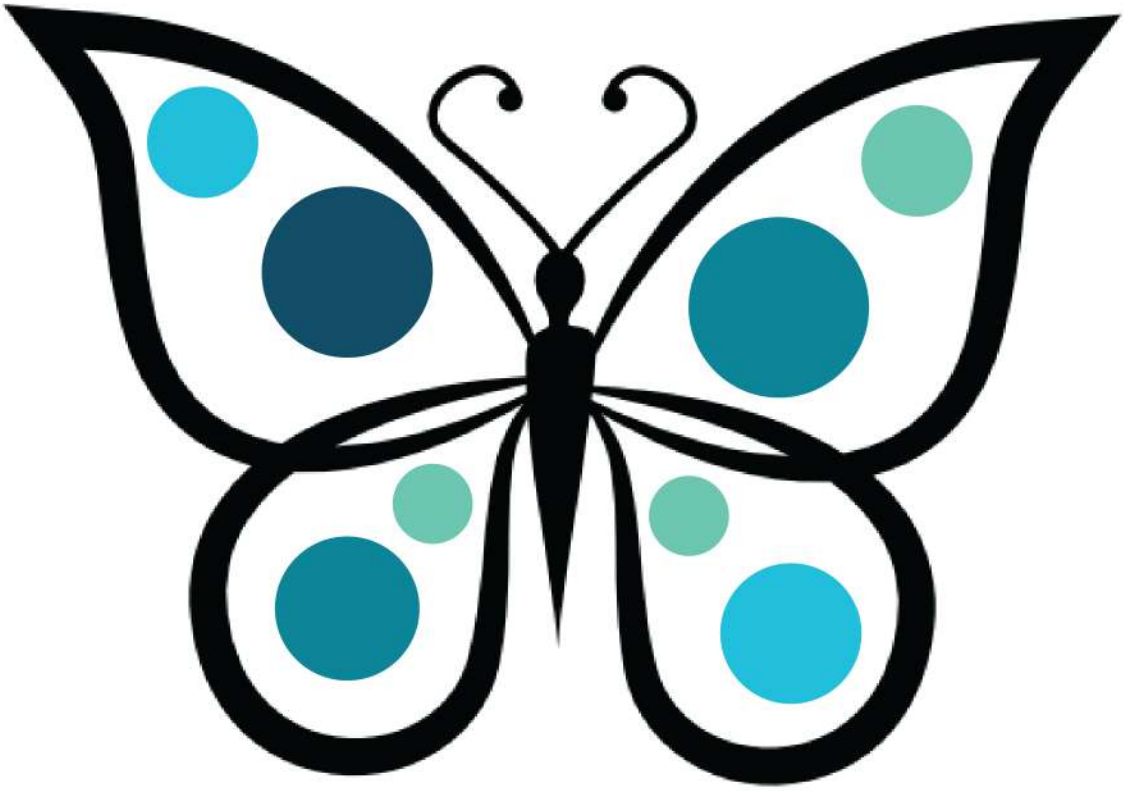

7+____=8

You've Got This Math
Math and More for Teachers and Parents

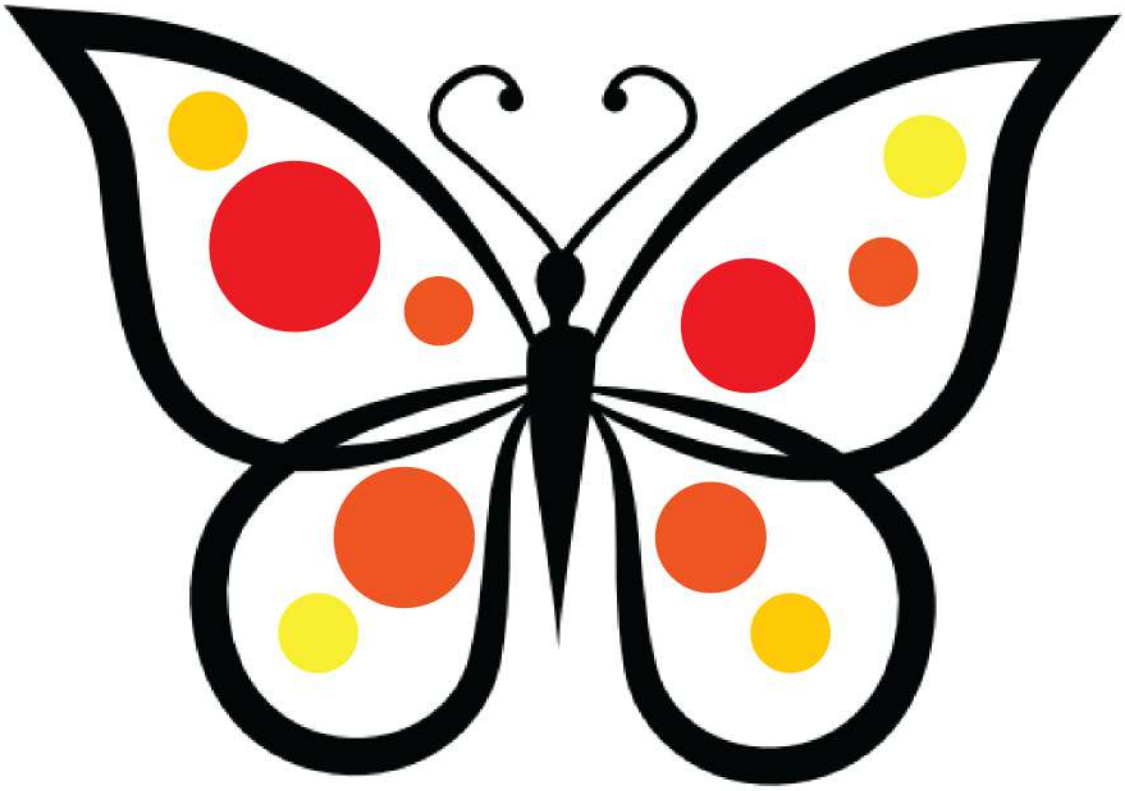

6+____=10

You've Got This Math
Math and More for Teachers and Parents