Missing Addends Flower Game

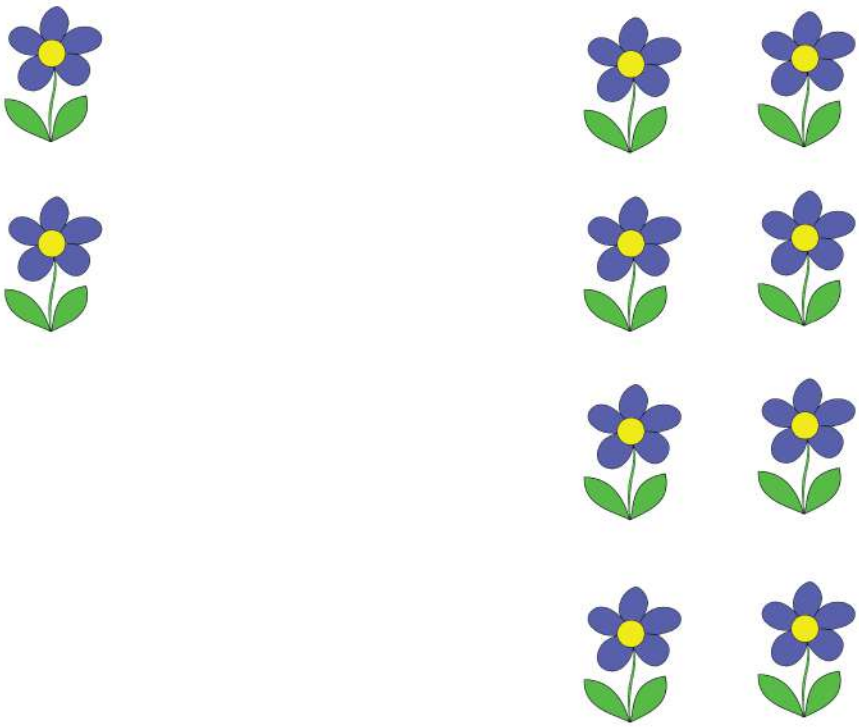

2 + _ = 8

You've Got This Math

Math and More for Teachers and Parents

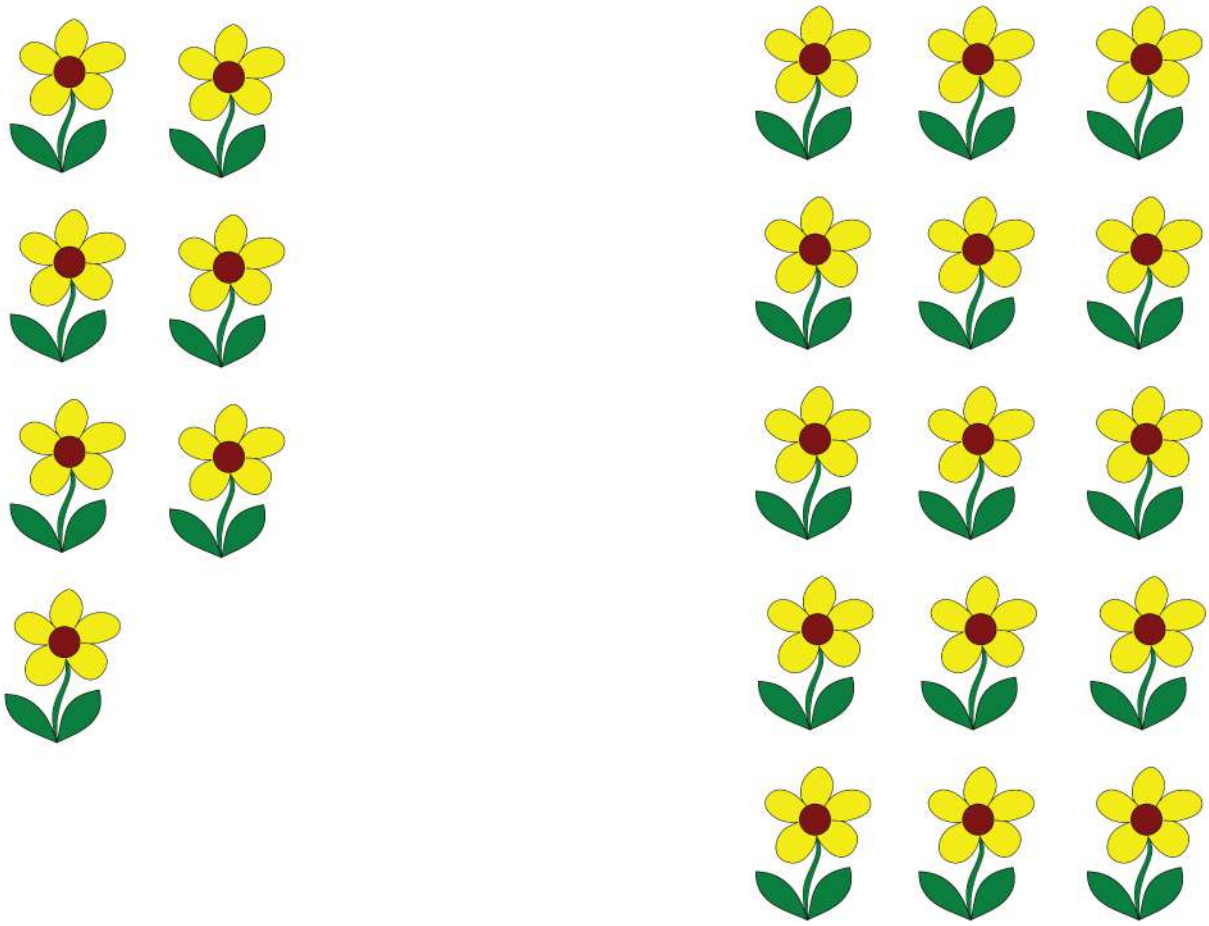

7 + _ = 15

You've Got This Math

Math and More for Teachers and Parents

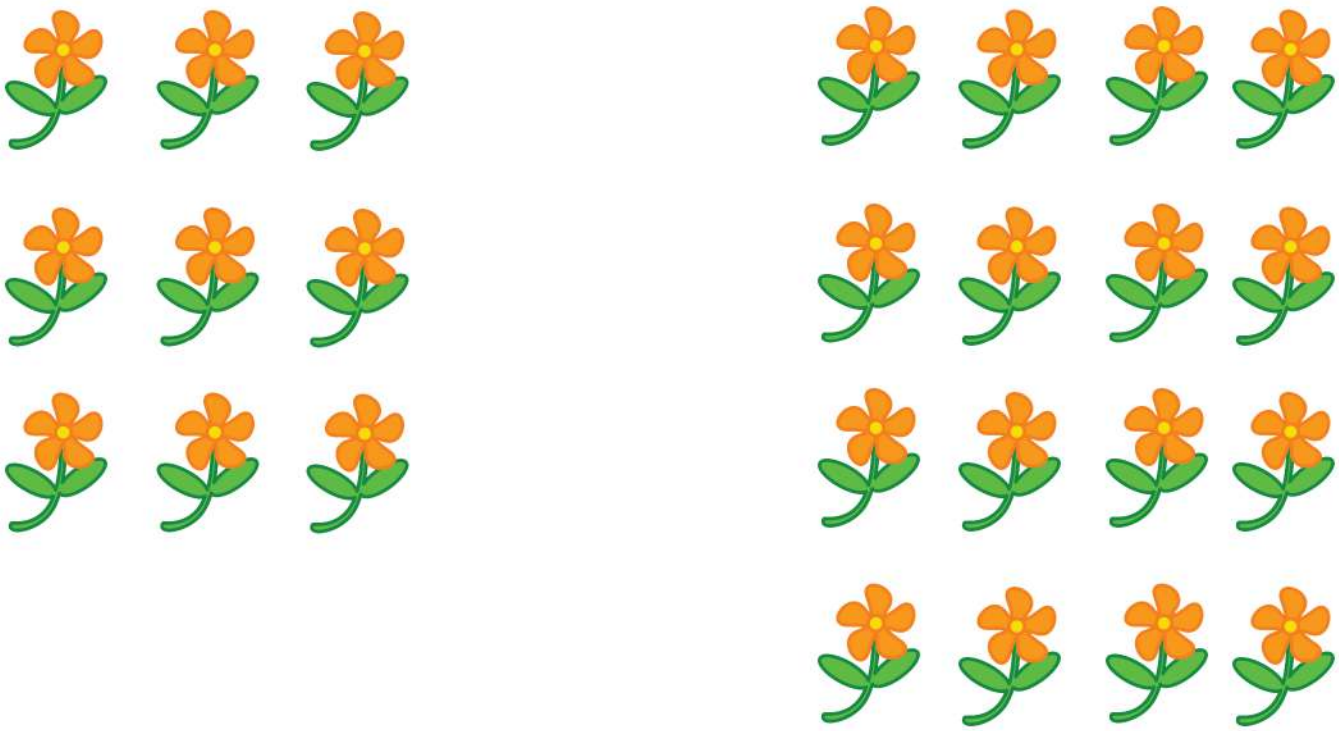

9 + _ = 16

You've Got This Math
Math and More for Teachers and Parents

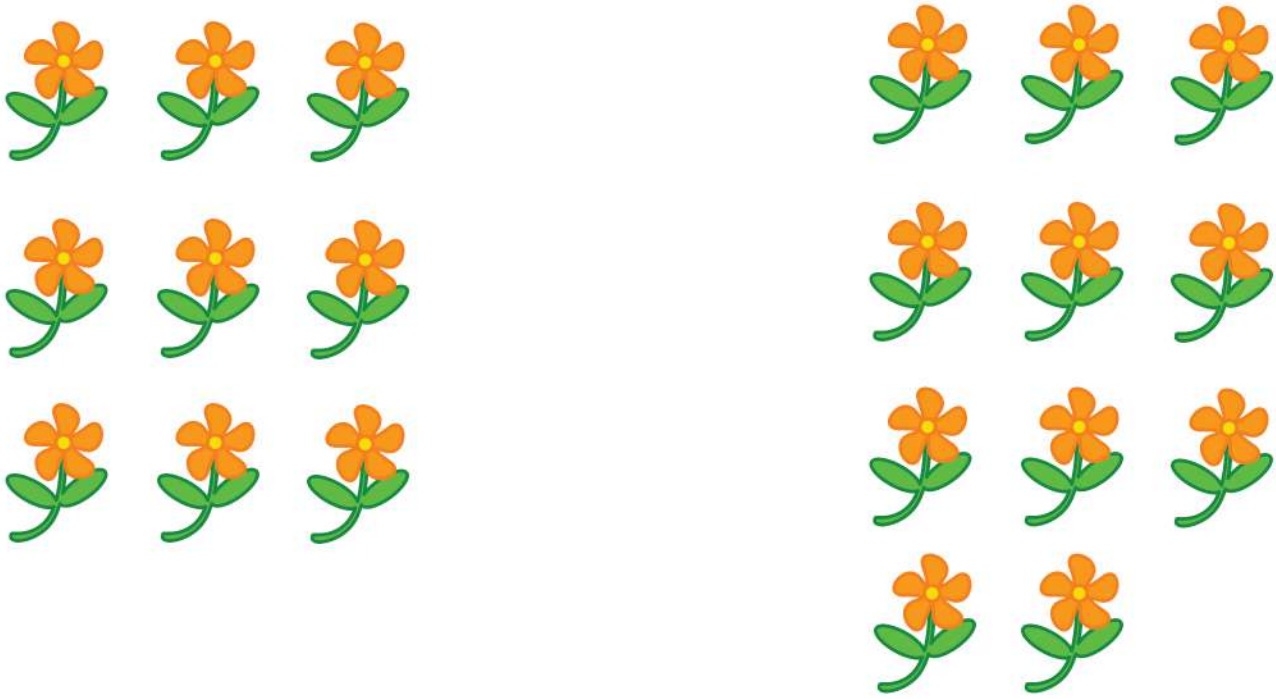

9 + _ = 11

You've Got This Math
Math and More for Teachers and Parents

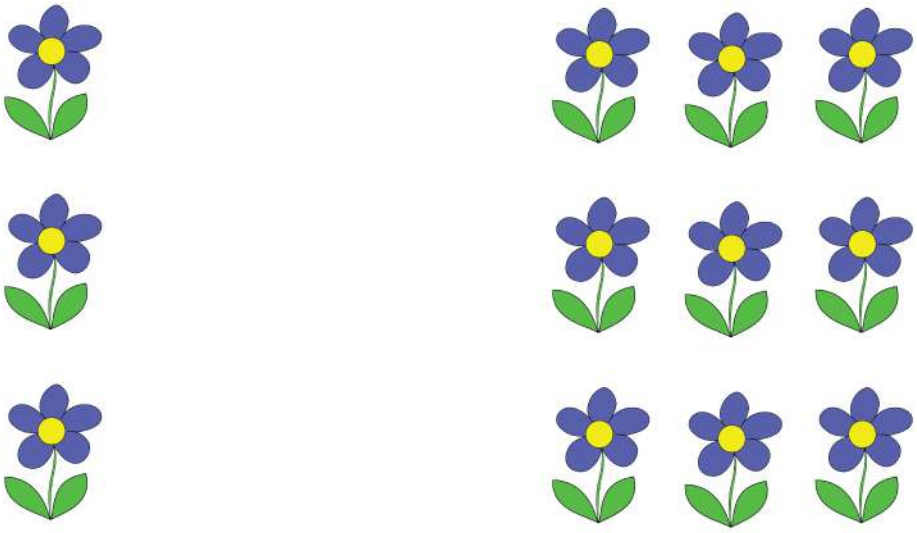

3 + _ = 9

You've Got This Math
Math and More for Teachers and Parents

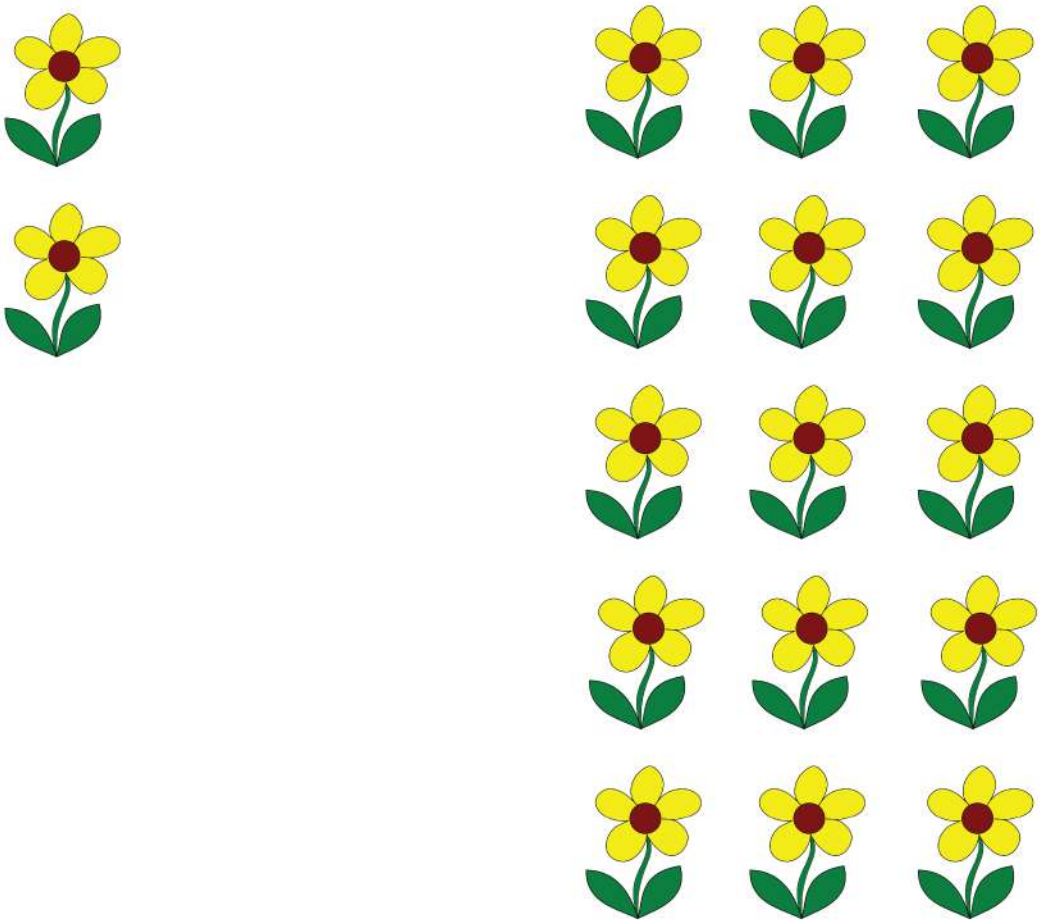

2 + _ = 15

You've Got This Math
Math and More for Teachers and Parents

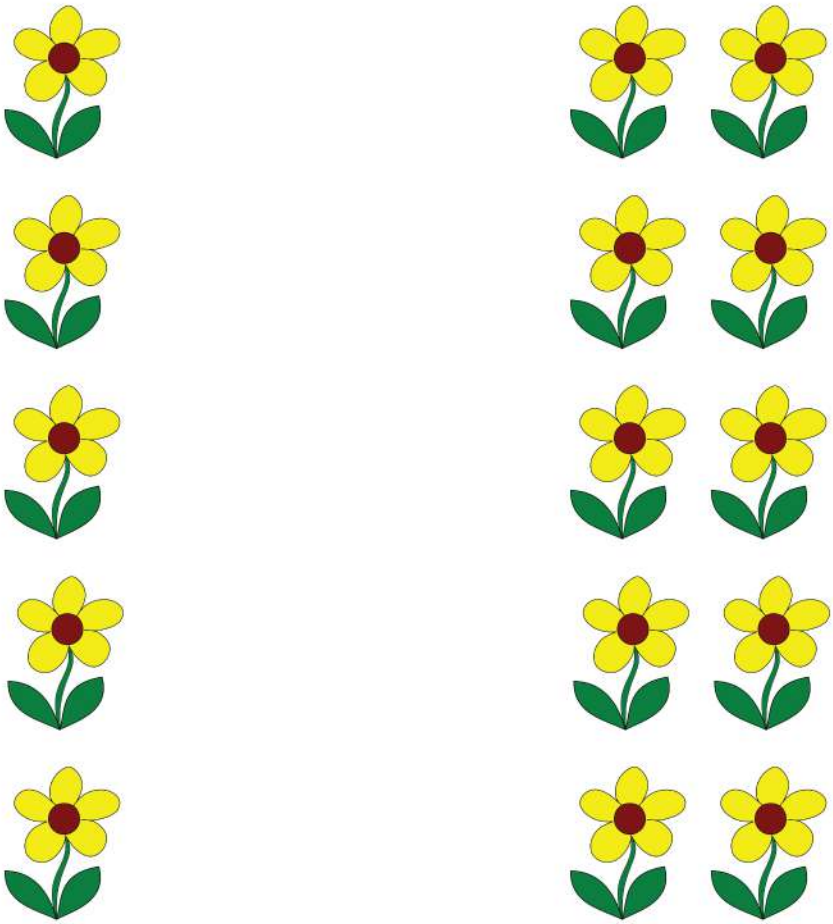

5 + _ = 10

You've Got This Math
Math and More for Teachers and Parents

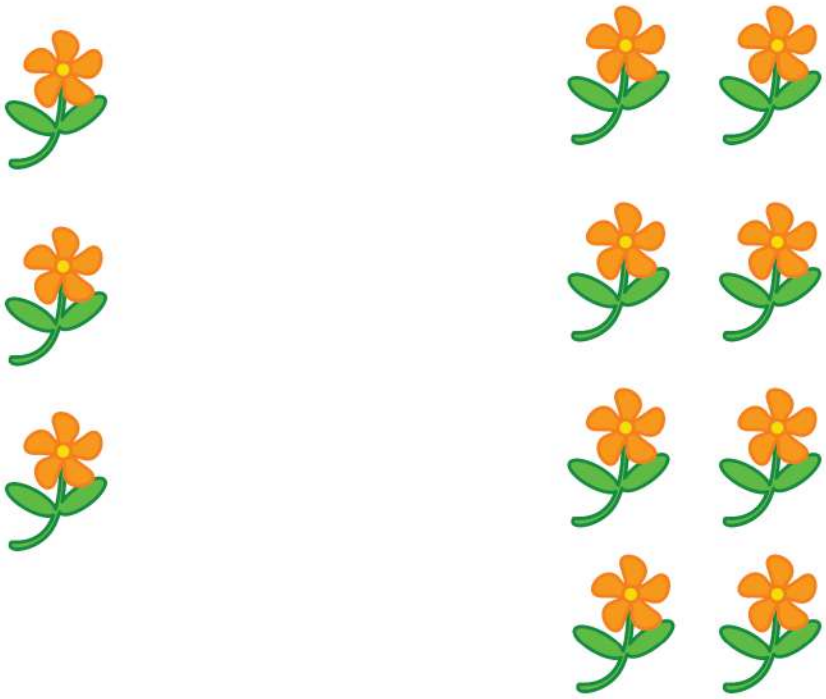

3 + _ = 8

You've Got This Math
Math and More for Teachers and Parents

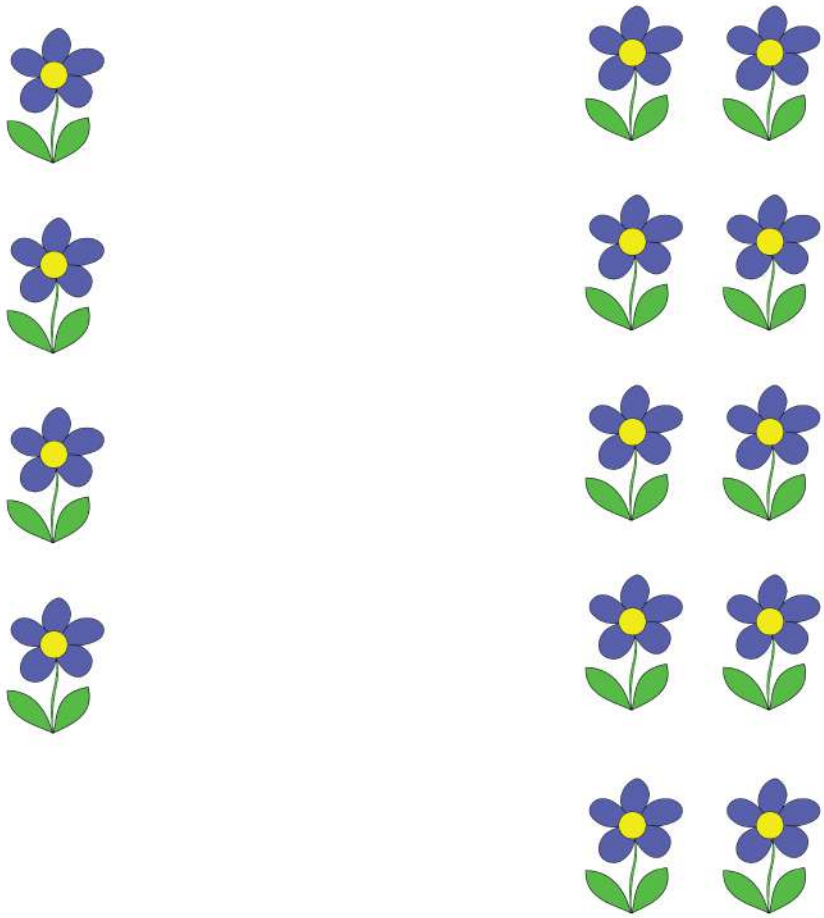

4 + _ = 10

You've Got This Math
Math and More for Teachers and Parents

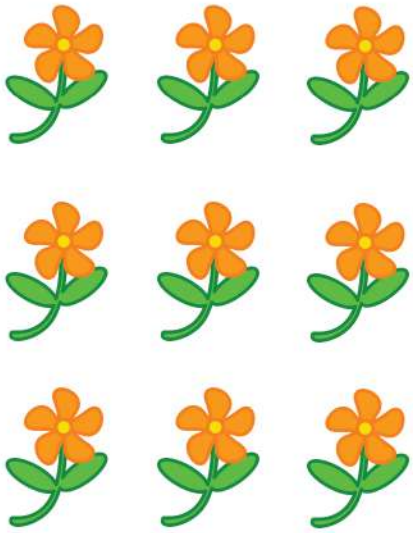

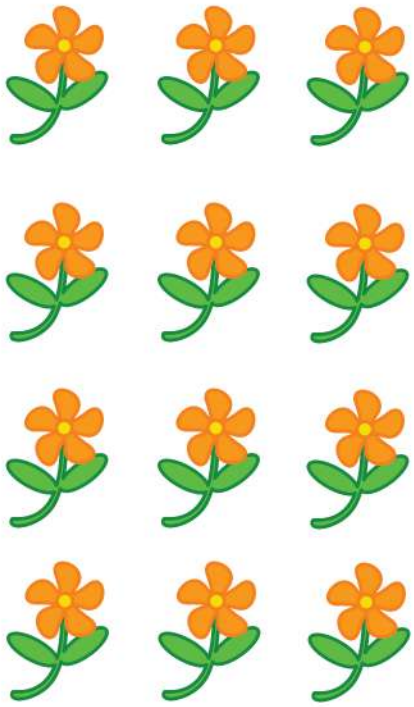

9 + _ = 12

You've Got This Math
Math and More for Teachers and Parents

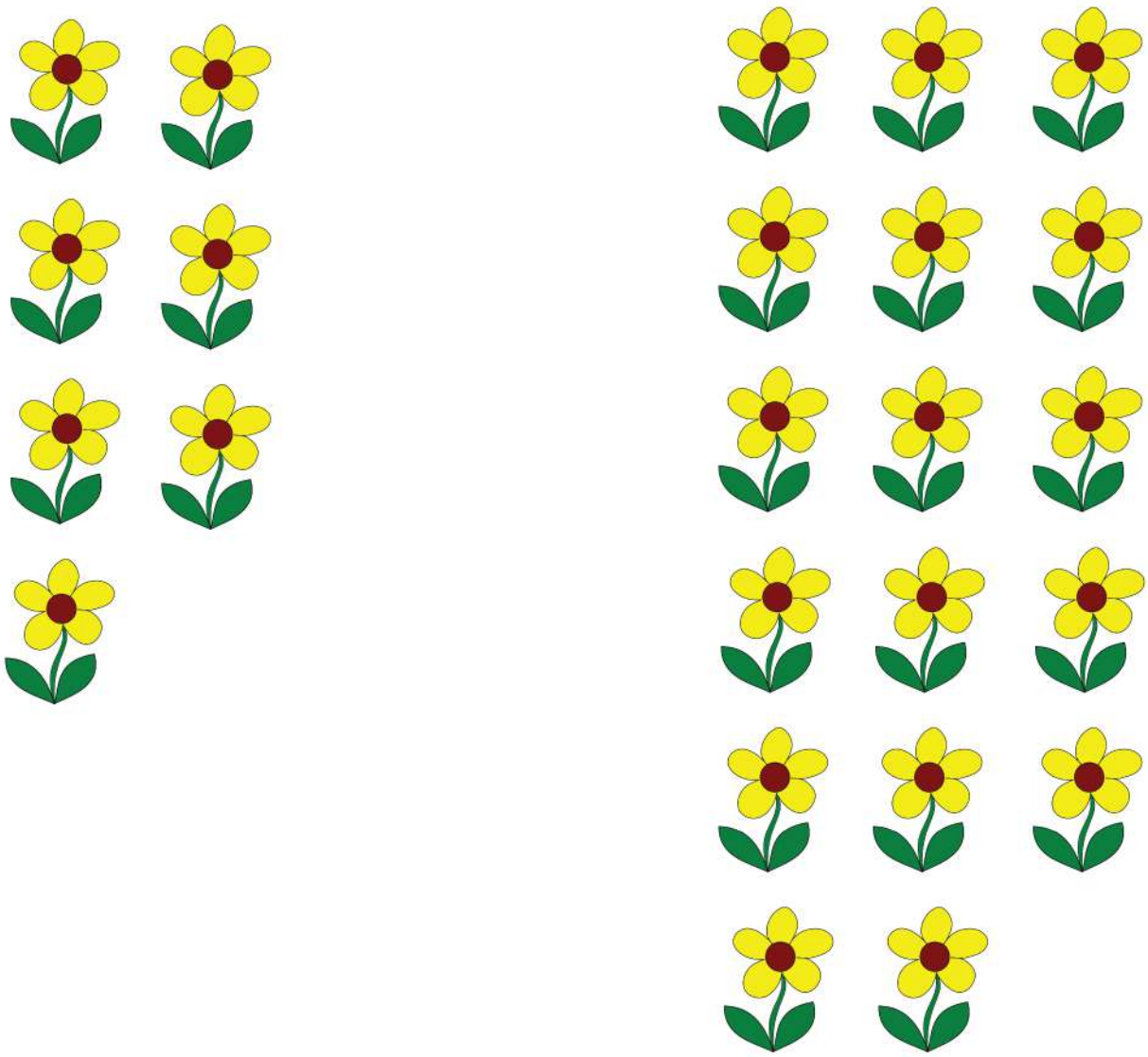

7 + _ = 17

You've Got This Math

Math and More for Teachers and Parents

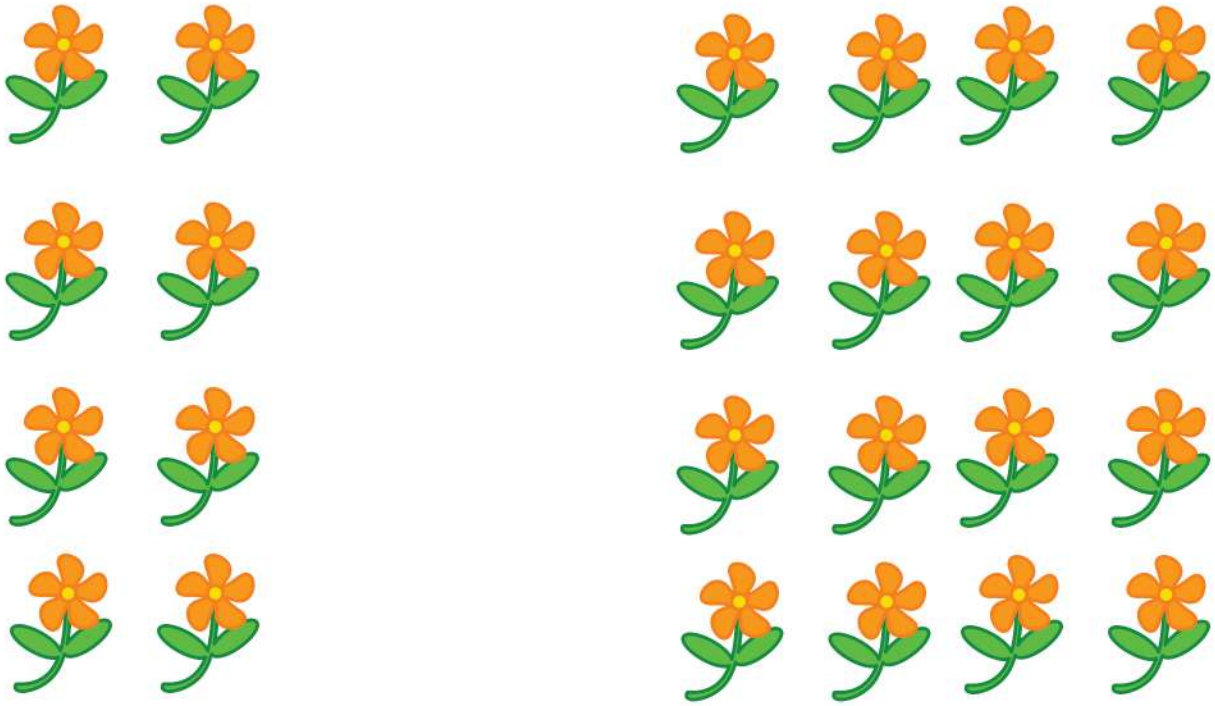

8 + _ = 16

You've Got This Math
Math and More for Teachers and Parents