Guess and write fractions from number line

1.

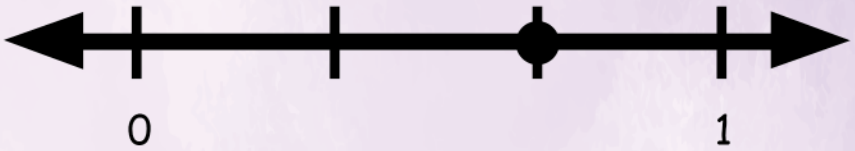

2.

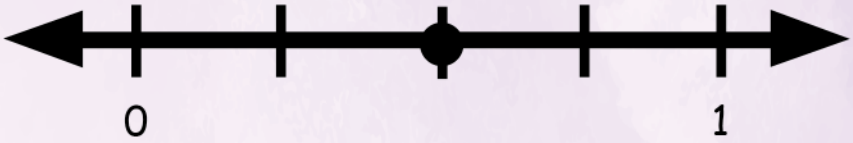

3.

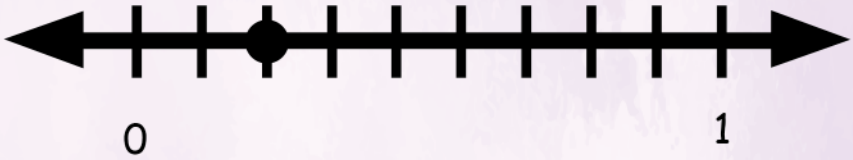

4.

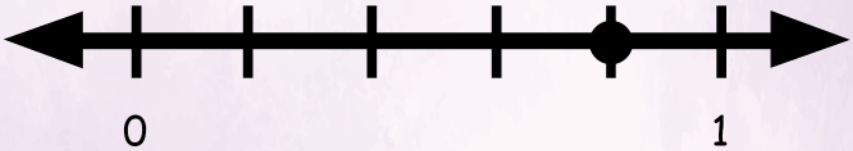

5.

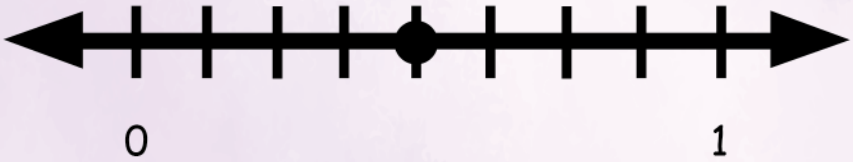

6.

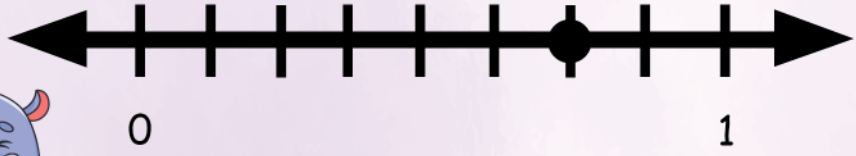

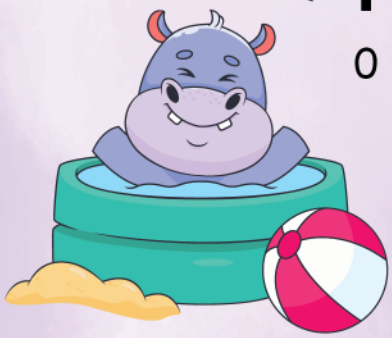

You've Got This Math
Math and More for Teachers and Parents

1.

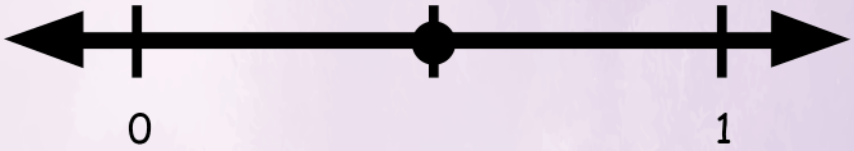

2.

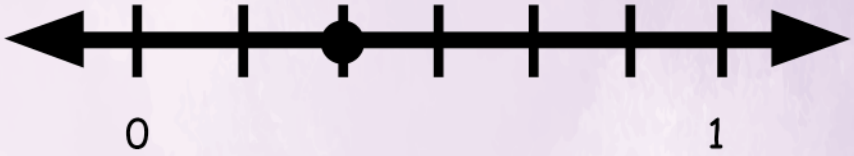

3.

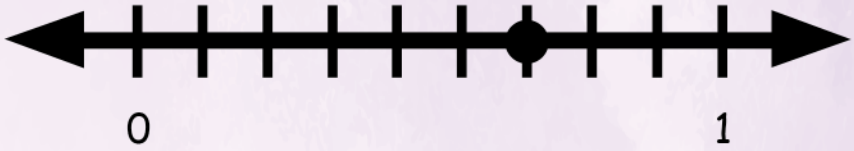

4.

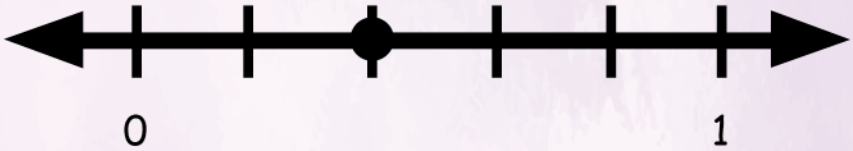

5.

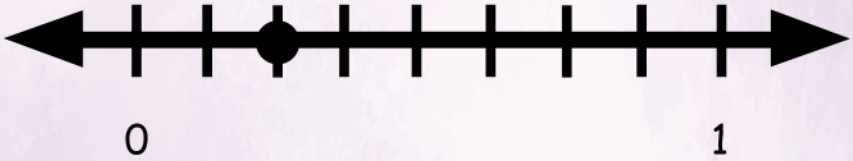

6.

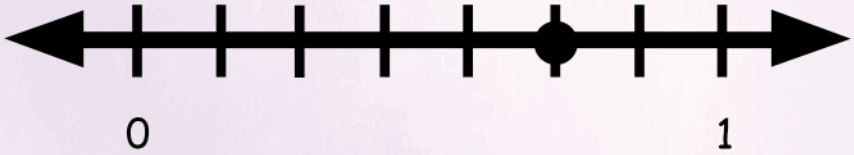

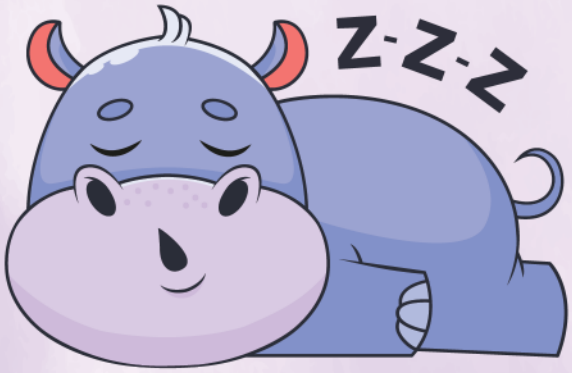

You've Got This Math
Math and More for Teachers and Parents