Name : ___

# Identifying 3D Shapes Based on Roll, Slide, and Stack

| Shapes | Roll | Slide | Stack |
|---|---|---|---|
| 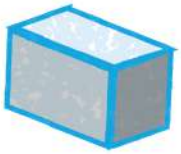 | | | |
| 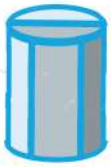 | | | |
| 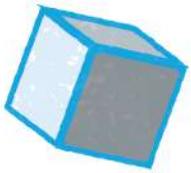 | | | |
| 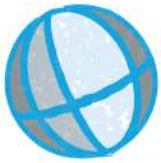 | | | |
| 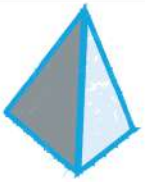 | | | |
| 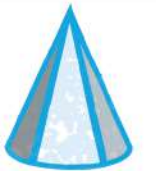 | | | |
| 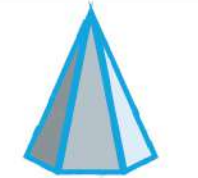 | | | |
| 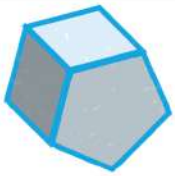 | | | |
| | | | |

Name : __

Instruction : Circle the shapes that can roll, slide, and stack

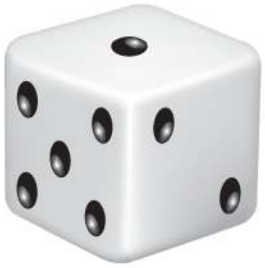

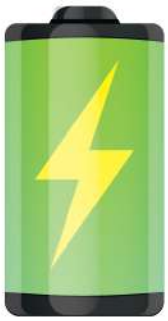

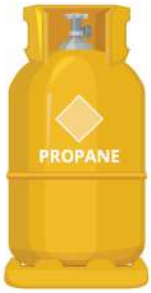


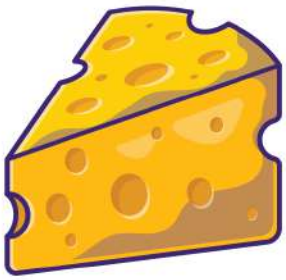

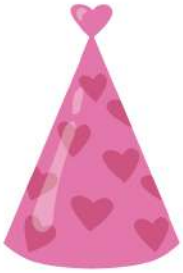

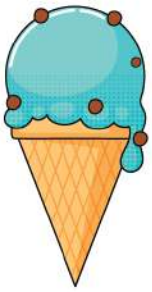

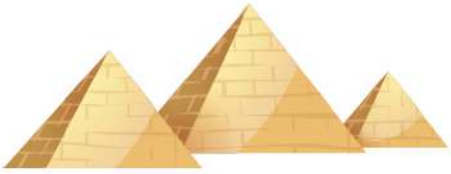

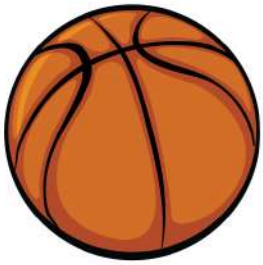

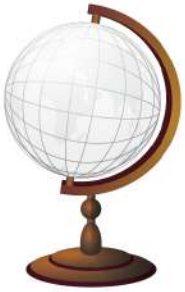

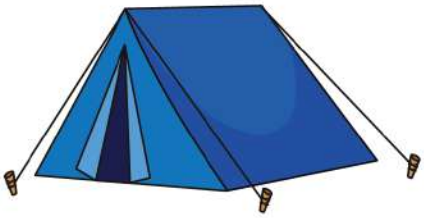

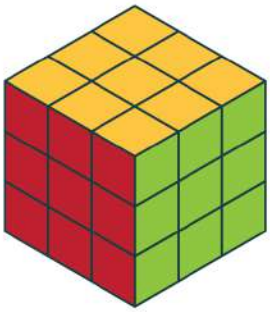

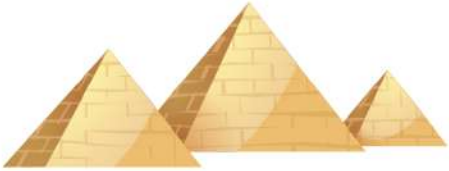