Name: _____

Compare Numbers Using Balancing Scale

Compare each pair of numbers. Write the larger and the smaller number in the appropriate pans of each balance scale.

1)

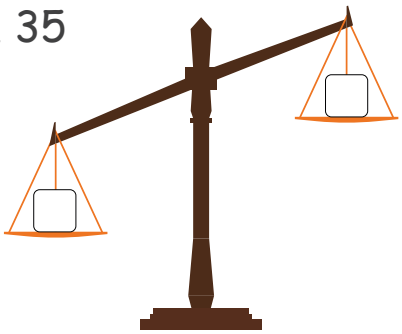

27, 35

2)

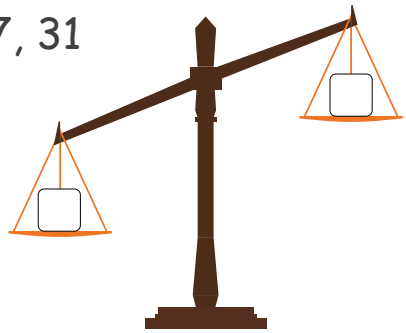

37, 31

3)

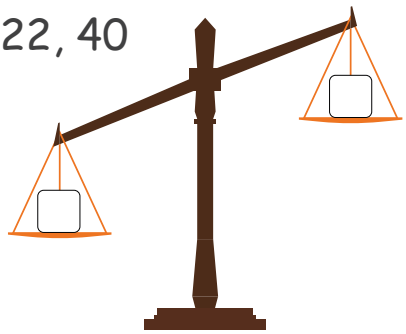

122, 40

4)

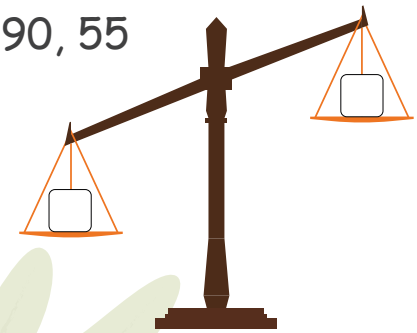

90, 55

5)

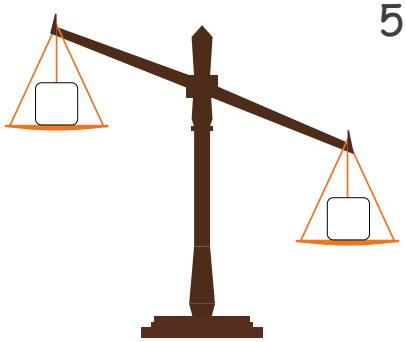

15, 20

6)

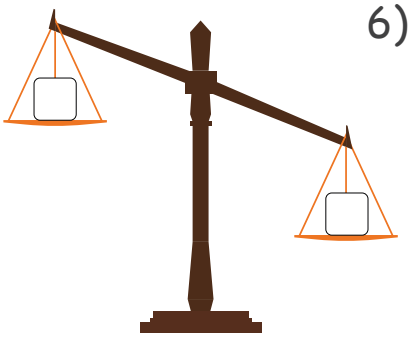

29, 105

7)

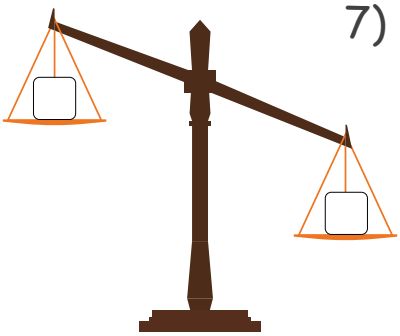

65, 56

8)

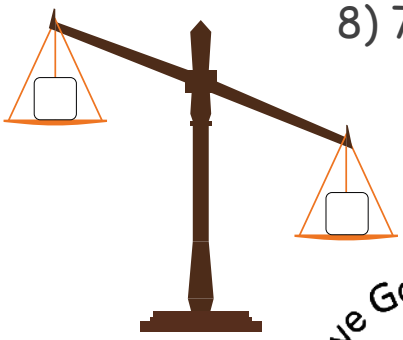

78, 82

You've Got This Math
Math and More for Teachers and Parents

Name: _____

Compare Numbers Using Balancing Scale

Compare each pair of numbers. Write the larger and the smaller number in the appropriate pans of each balance scale.

9)

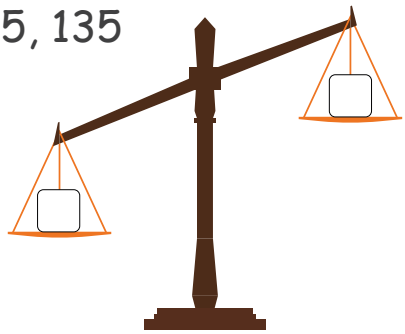

235, 135

10)

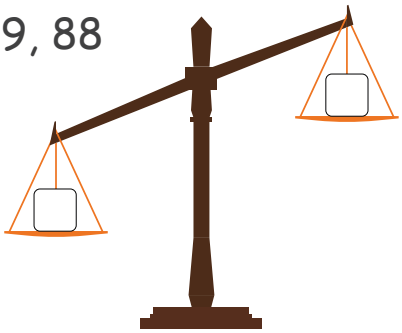

99, 88

11)

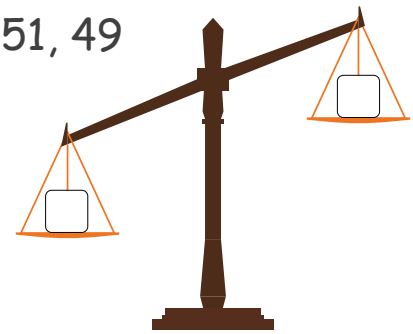

51, 49

12)

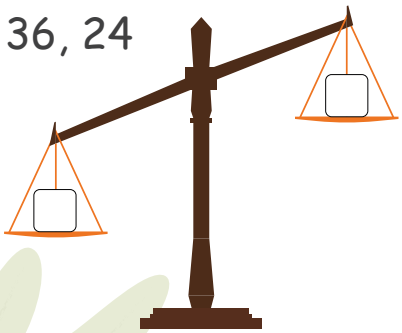

36, 24

13)

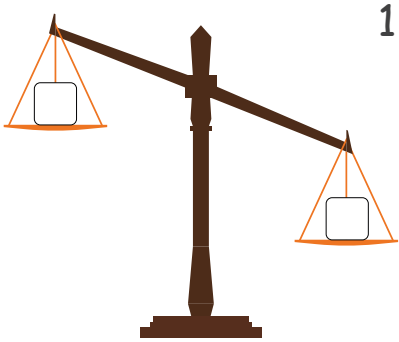

28, 12

14)

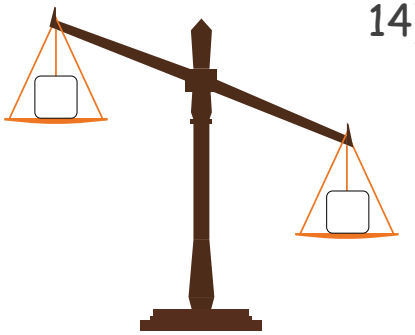

63, 36

15)

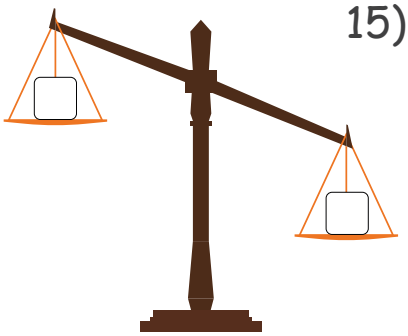

21, 60

16)

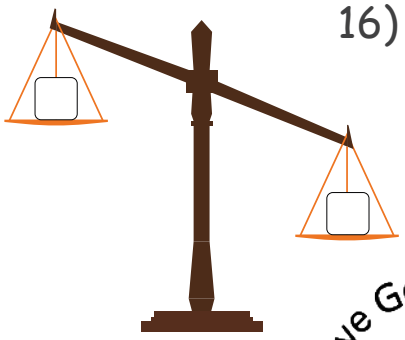

70, 100

You've Got This Math
Math and More for Teachers and Parents