Name: _____

Worksheet for Cut and Paste Bakery Items in Picture Graph

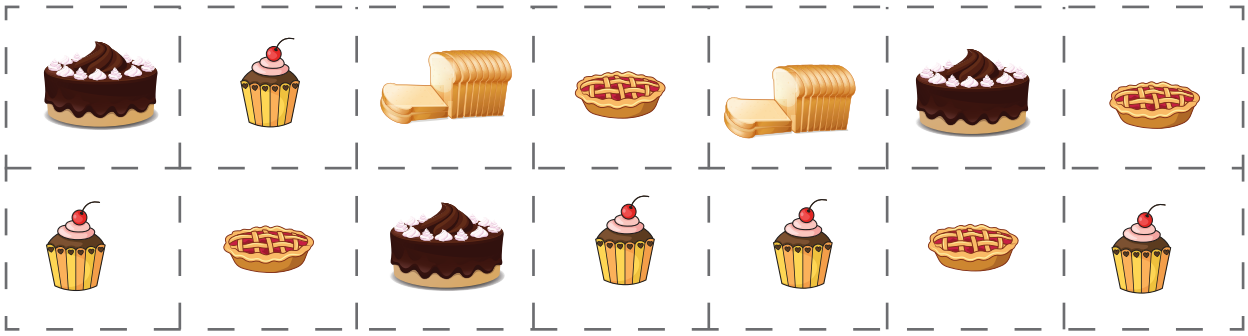

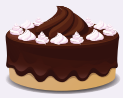	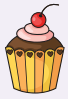	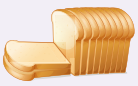	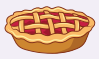

1.

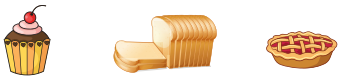

Which has the most?

2. How many more 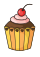 than 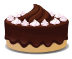 ?

_____

3. How many 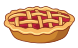 are there?

_____

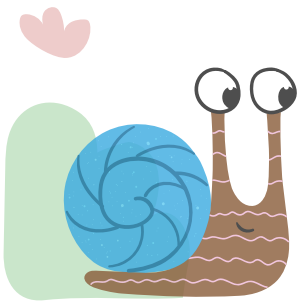

You've Got This Math
Math and More for Teachers and Parents