Name: _____

Worksheet for Finding Odd and Even Number from Given Images

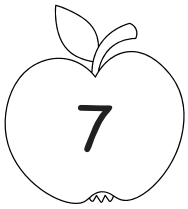

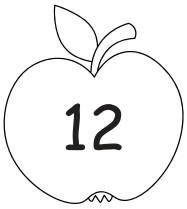

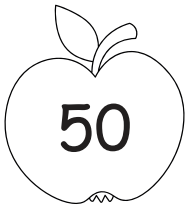

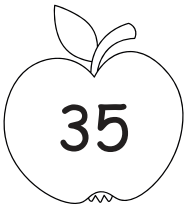

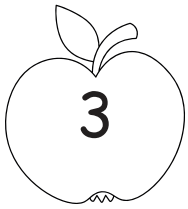

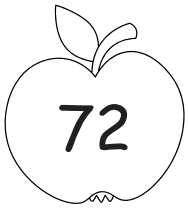

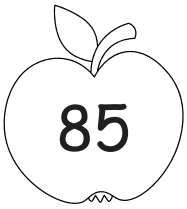

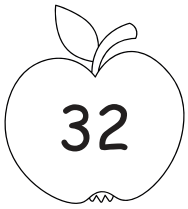

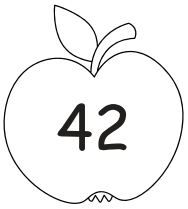

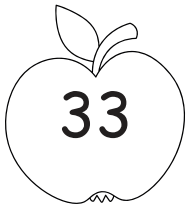

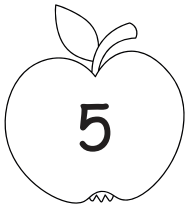

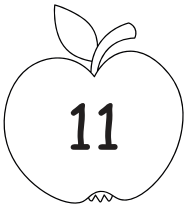

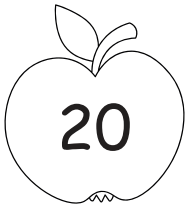

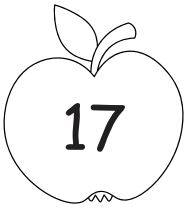

Write Odd if it is an odd number and even if it is an even number.

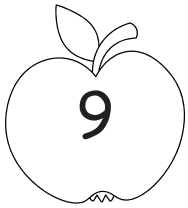

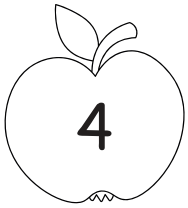

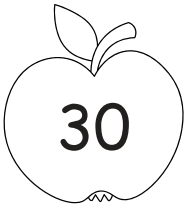

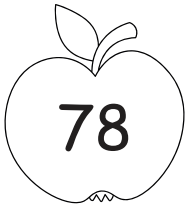

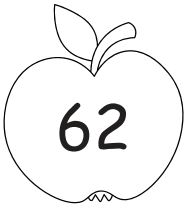

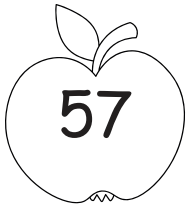

You've Got This Math
Math and More for Teachers and Parents

Name: _____

Worksheet for Finding Odd and Even Number from Given Images

Tick the Odd Numbers

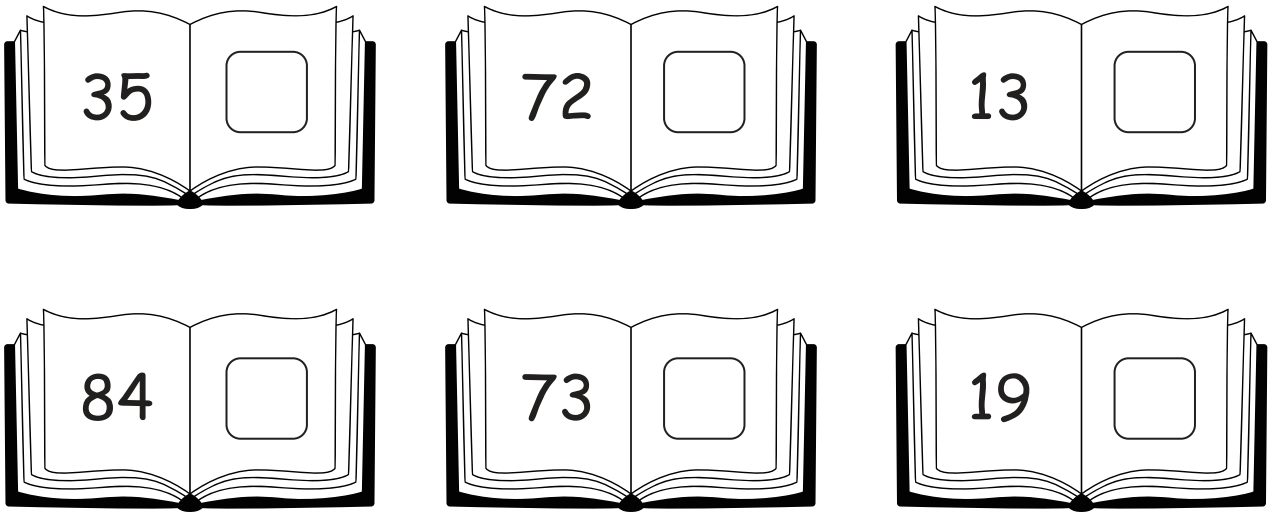

Tick the Even Numbers

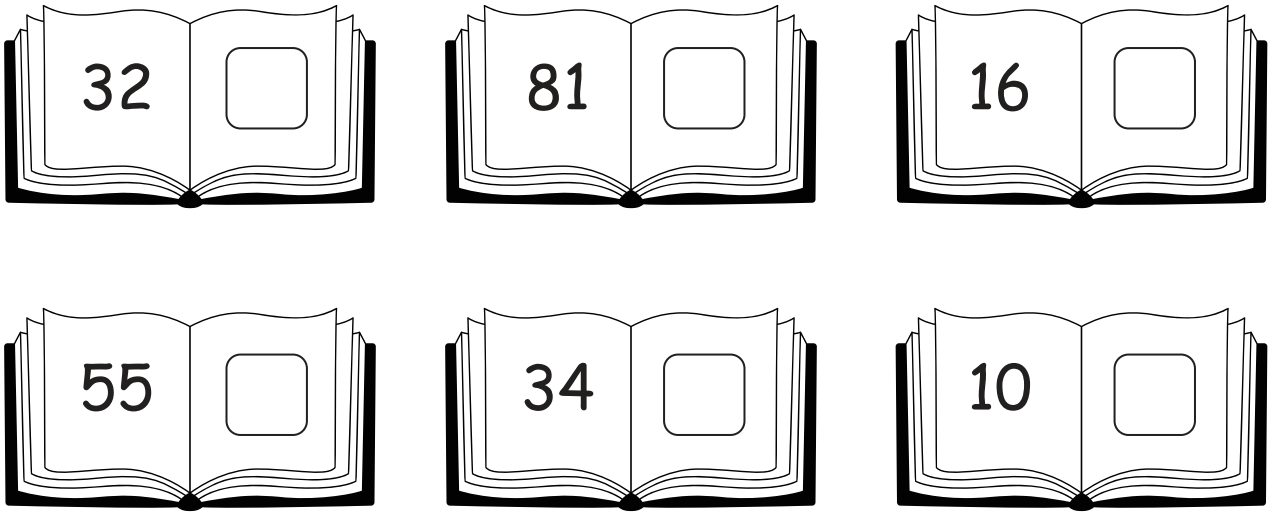

You've Got This Math
Math and More for Teachers and Parents