Name:

Bar Graphs and Pictograph

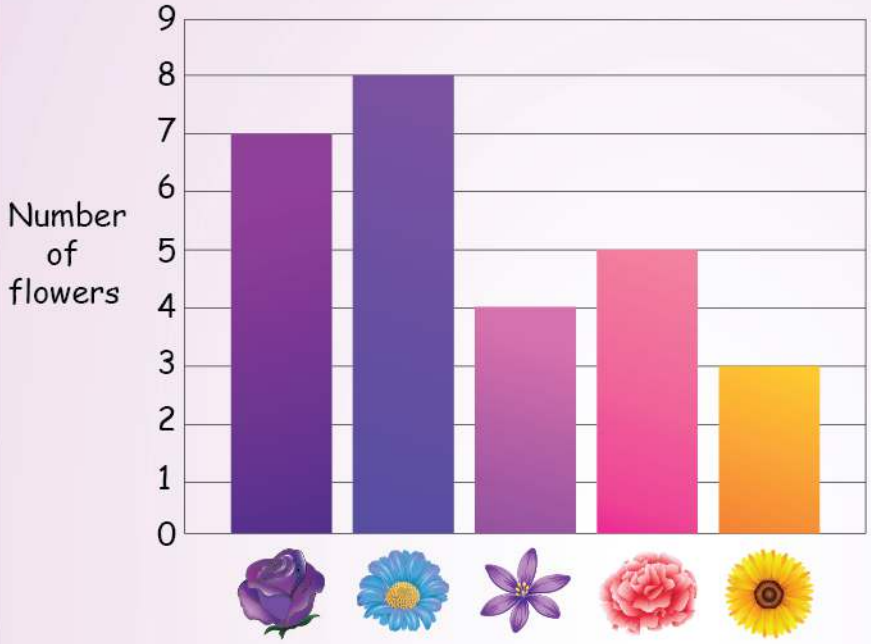

Look at the bar graph to determine how many of each variety of flower there are, then create a pictograph.

Types of Flower	Number of Flowers

Make pictograph with . Each has a value of one.

You've Got This Math

Math and More for Teachers and Parents

Name:

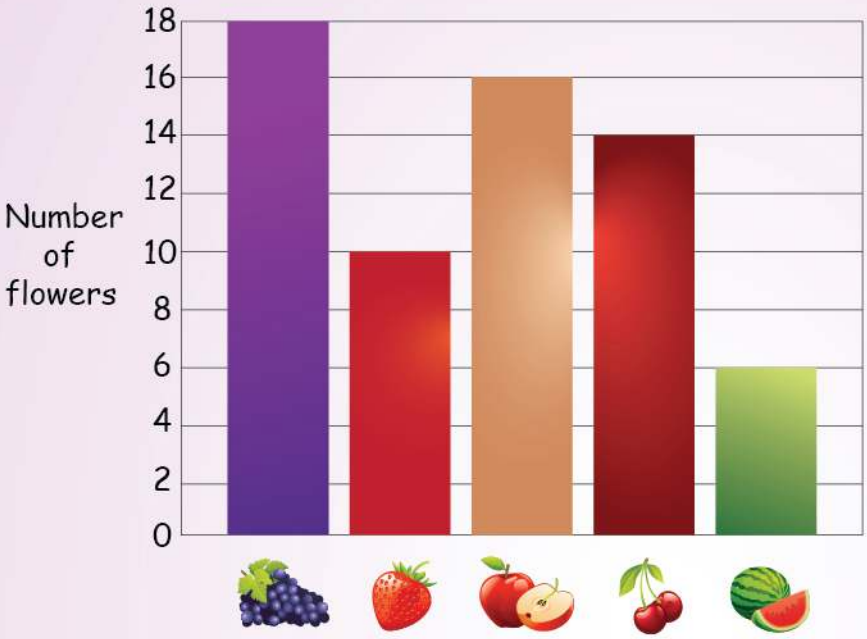

Look at the bar graph to determine how many of each variety of fruits there are, then create a pictograph.

Types of Fruits	Number of Fruits

Make pictograph with . Each has a value of two.

You've Got This Math

Math and More for Teachers and Parents