Name :

Worksheet for Drawing Hands to Nearest Hour and Half Hour

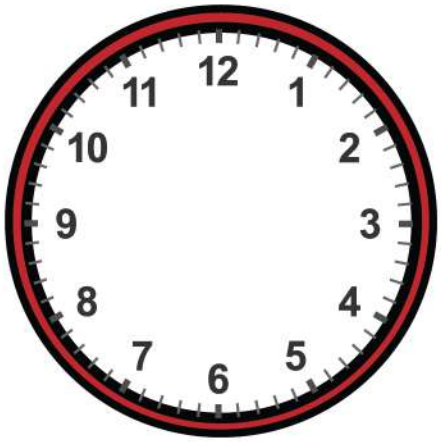

10:00

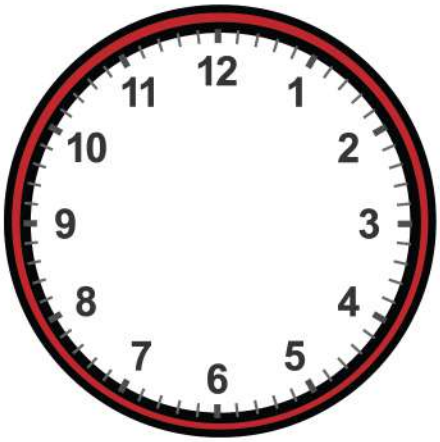

12:30

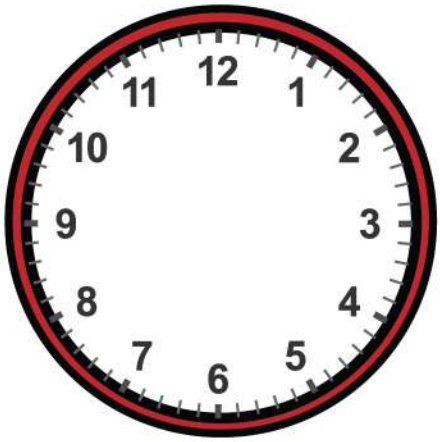

1:30

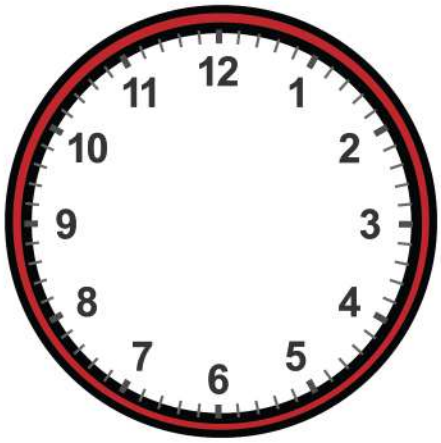

2:30

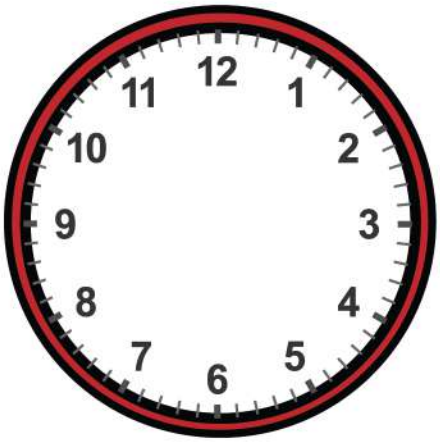

4:00

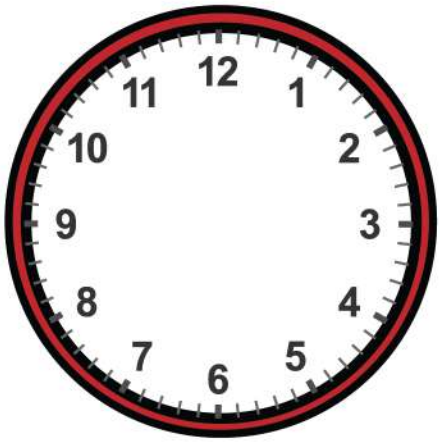

6:30

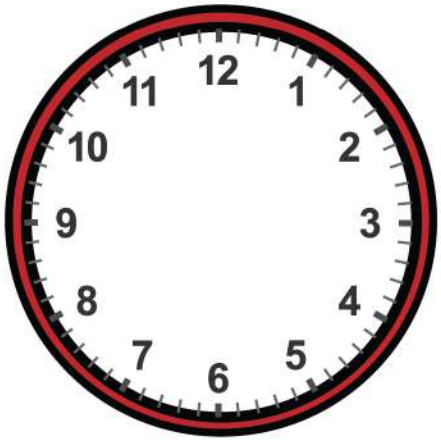

5:30

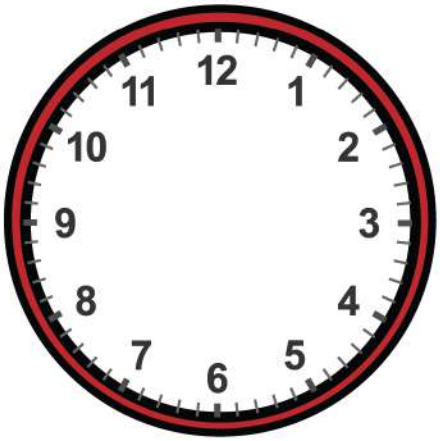

11:30

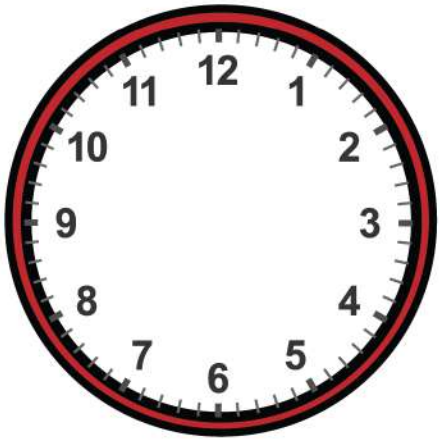

3:30

You've Got This Math
Math and More for Teachers and Parents

Name :

Worksheet for Drawing Hands to Nearest Hour and Half Hour

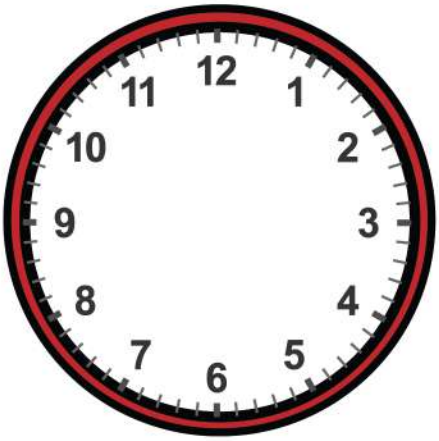

5:00

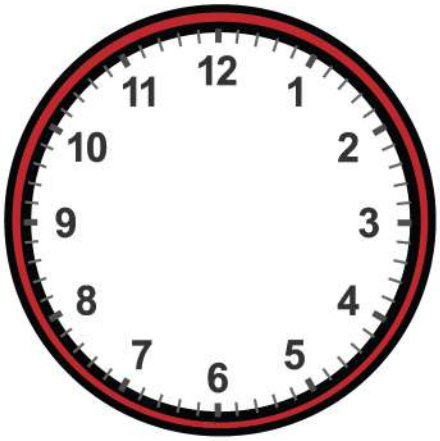

6:00

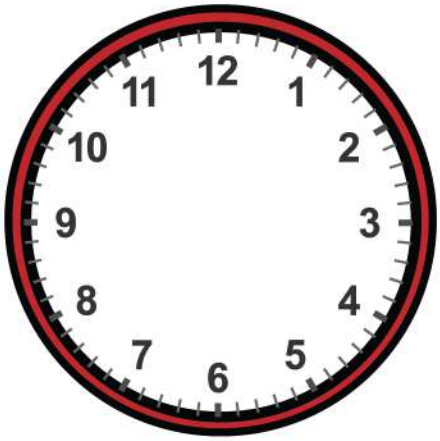

7:00

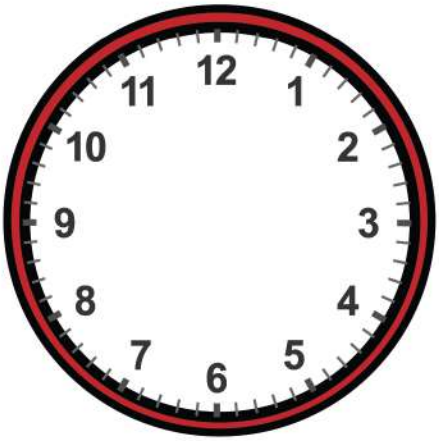

8:00

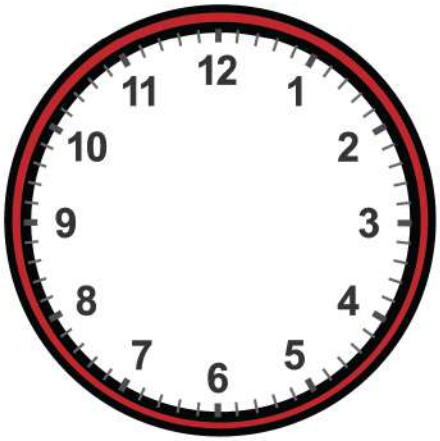

4:30

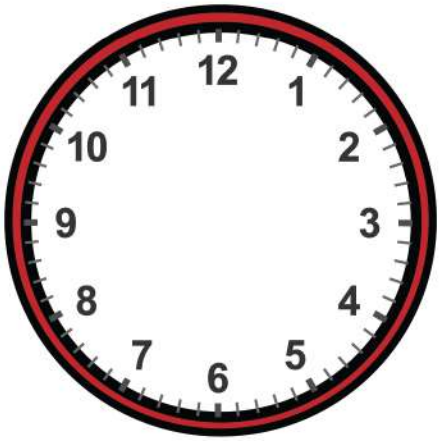

1:30

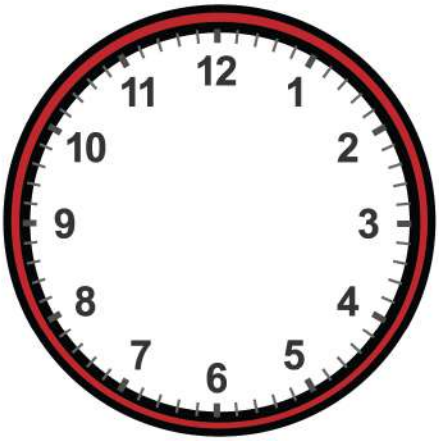

8:30

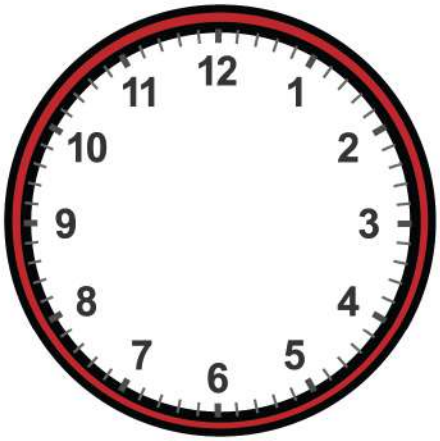

6:30

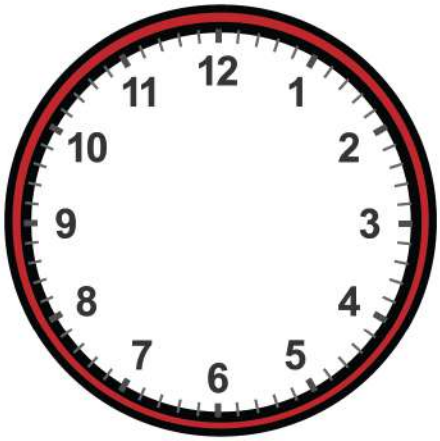

8:30

You've Got This Math