Name:

Comparing Fraction Game Using Diagrams

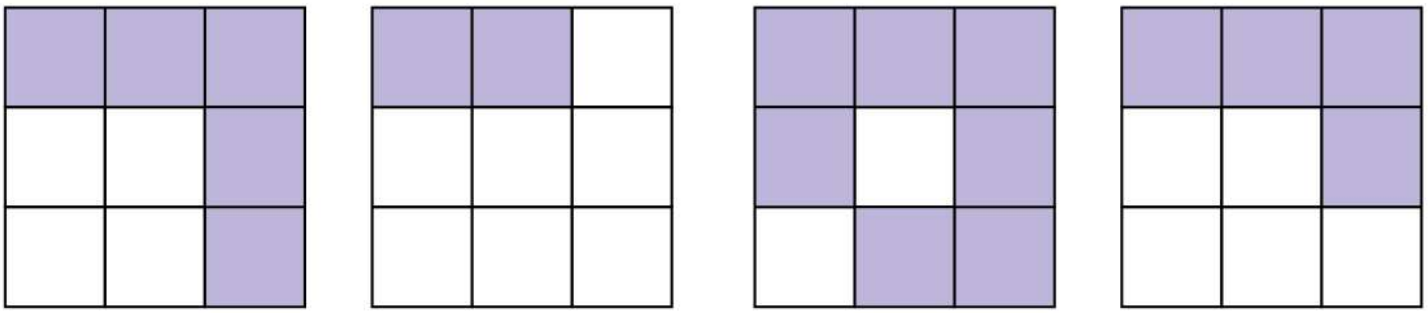

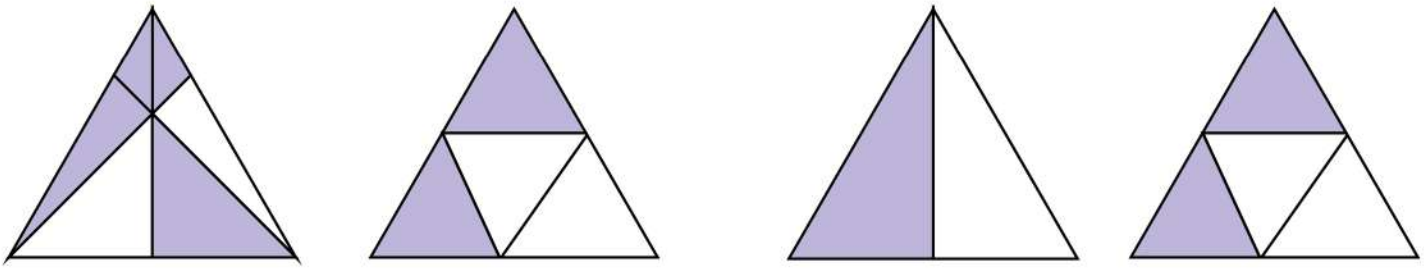

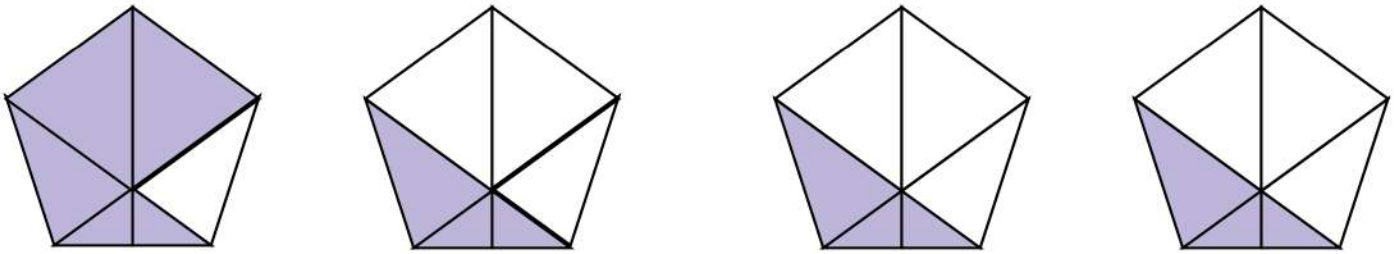

Write the actual fractions from the below figures. Compare them with appropriate symbols.

You've Got This Math

Name:

Comparing Fraction Game Using Diagrams

Write the actual fractions from the below figures. Compare them with appropriate symbols.

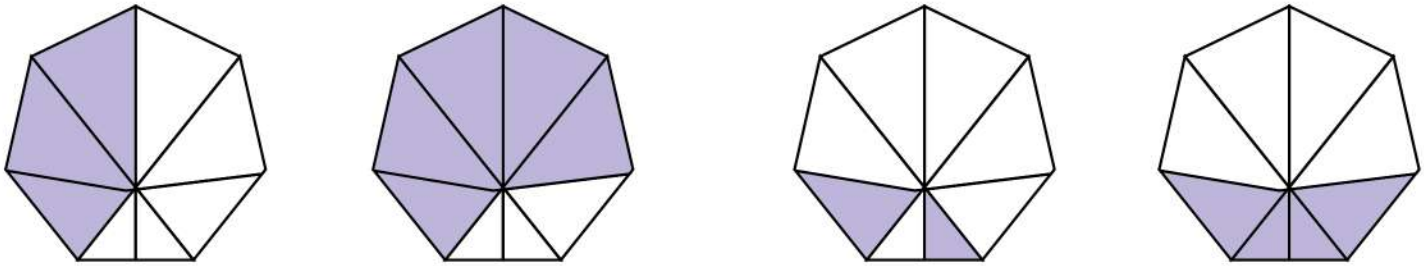

_____ ☐ _____ _____ ☐ _____

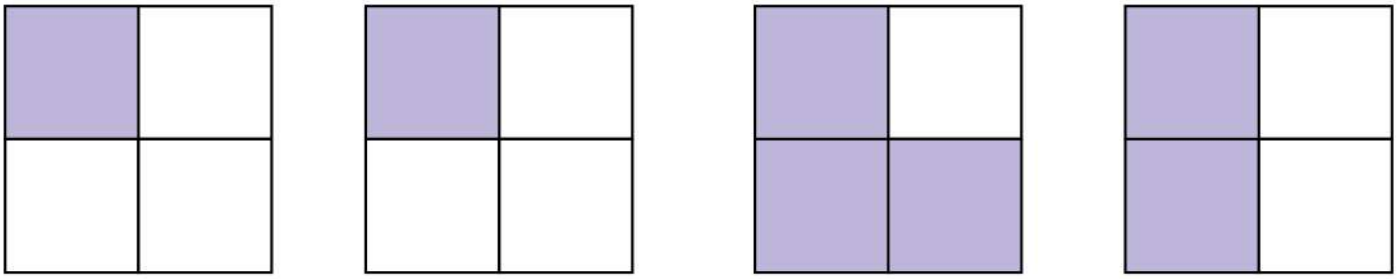

_____ ☐ _____ _____ ☐ _____

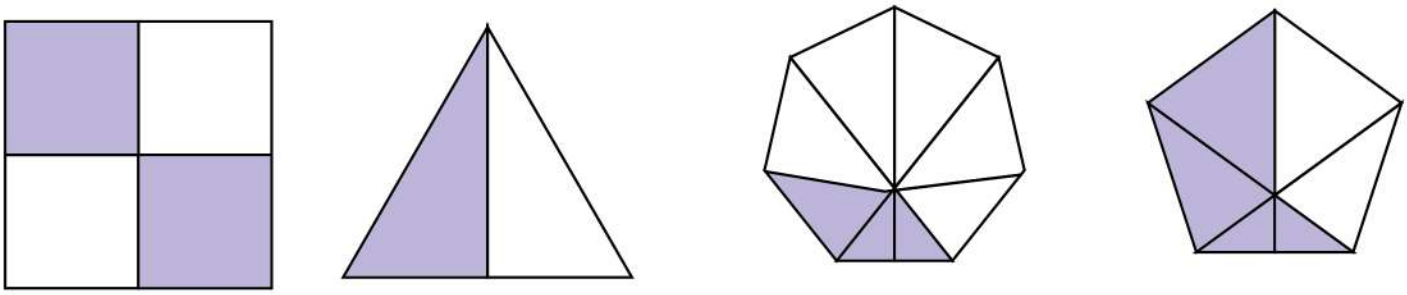

_____ ☐ _____ _____ ☐ _____

You've Got This Math