Name: _____

Worksheet for Drawing Tally Marks and Solving Word Problems

Food Items	Tally Marks
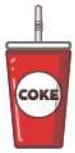 Coke	𝍸 𝍸 𝍸 𝍸 |||
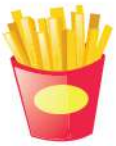 French fries	𝍸 𝍸 𝍸 𝍸 𝍸 𝍸 𝍸 𝍸
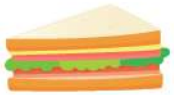 Sandwich	𝍸 𝍸 𝍸 𝍸 |
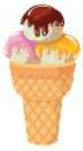 Ice-cream	||||

1. How many sandwich were sold? _____

2. Which item was sold least? _____

3. How many french fries were sold than coke? _____

4. Which item was sold most? _____

5. How many items were sold in total? _____

You've Got This Math
Math and More for Teachers and Parents

Name: _____

Worksheet for Drawing Tally Marks and Solving Word Problems

Sports	Tally Marks
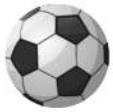 Football	𝍸 𝍸
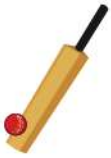 Cricket	𝍸 ||
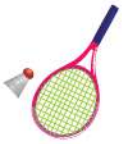 Badminton	|||
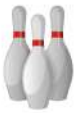 Bowling	𝍸

1. How many votes for football? _____

2. Which sport won the most votes? _____

3. Which sport won the fewest votes? _____

4. How many votes for cricket? _____

5. How many votes in total? _____

You've Got This Math

Math and More for Teachers and Parents