Dividing into Equal Groups

$30 \div 5 = \square$

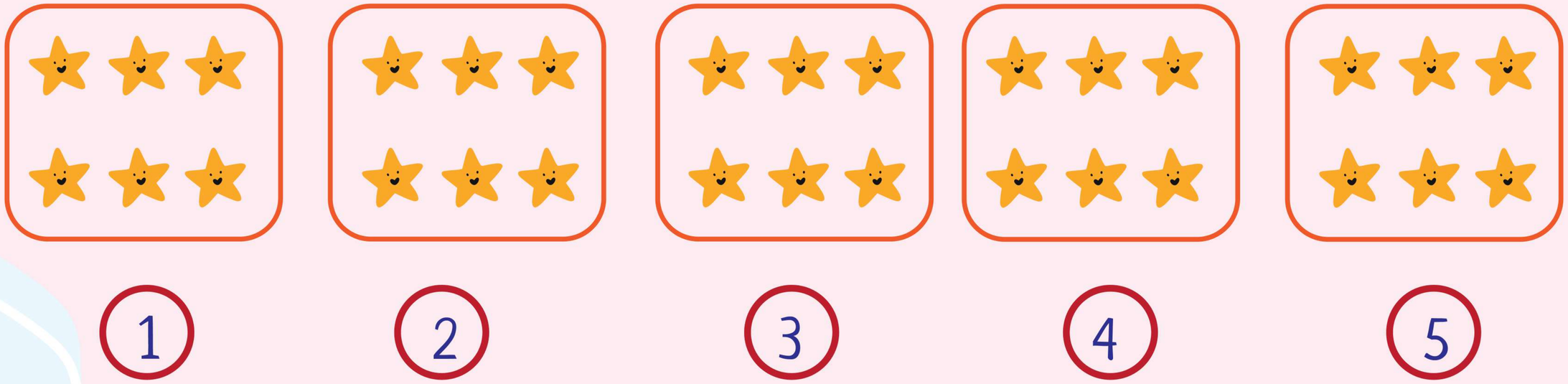

Share 30 equally into 5 groups.

Count the number of stars in each group.

So, $30 \div 5 = \boxed{6}$

You've Got This Math
Math and More for Teachers and Parents