Name :

Worksheet for Money Distribution by Dividing by Multiples of 10 100 and 1000

40000 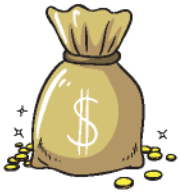 ÷ 400 = 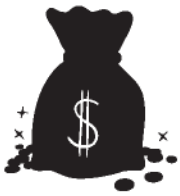

360000 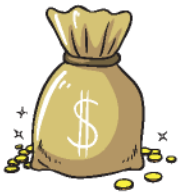 ÷ 9000 = 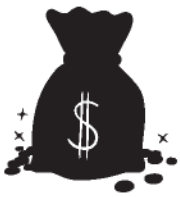

180000 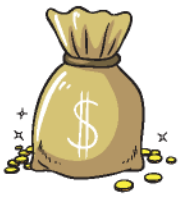 ÷ 1000 = 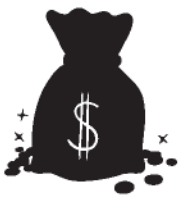

56000 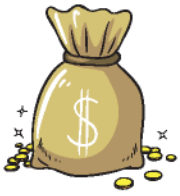 ÷ 7000 = 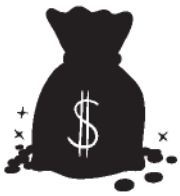

63000 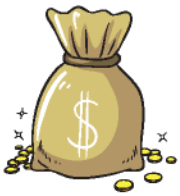 ÷ 9000 = 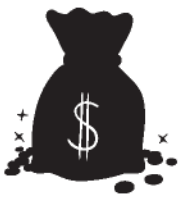

20000 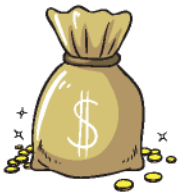 ÷ 500 = 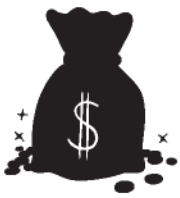

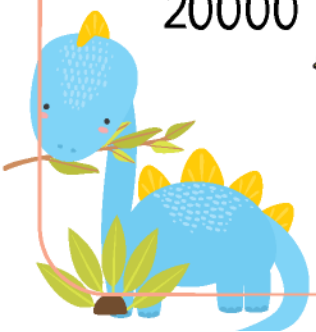

You've Got This Math

Math and More for Teachers and Parents

Name :

Worksheet for Money Distribution by Dividing by Multiples of 10 100 and 1000

50000 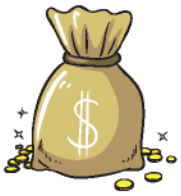 ÷ 500 = 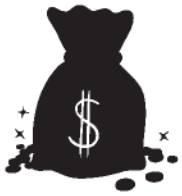

450000 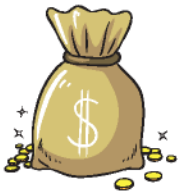 ÷ 9000 = 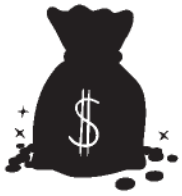

70000 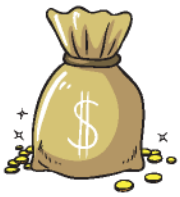 ÷ 1000 = 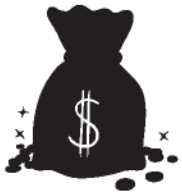

56000 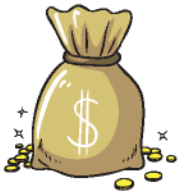 ÷ 7000 = 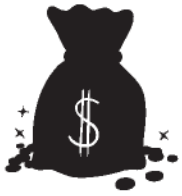

63000 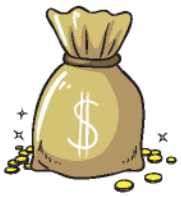 ÷ 9000 = 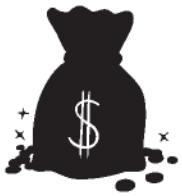

20000 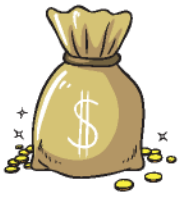 ÷ 500 = 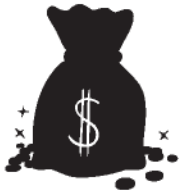

You've Got This Math
Math and More for Teachers and Parents