Count the following Pokemons

1. 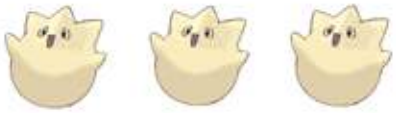 = ☐

2. 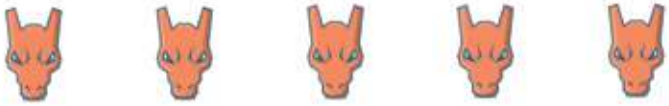 = ☐

3. 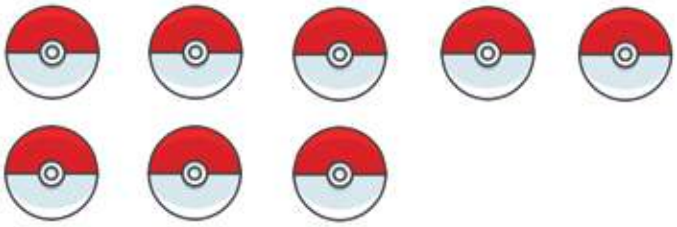 = ☐

4. 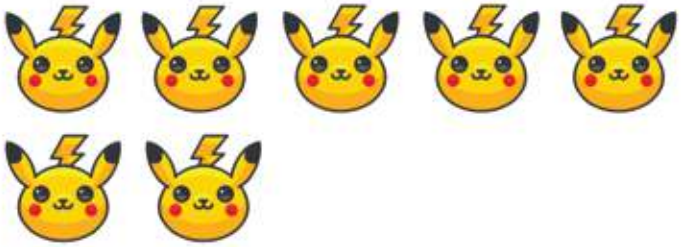 = ☐

5. 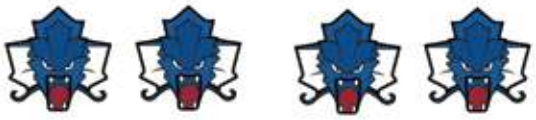 = ☐

You've Got This Math

Math and More for Teachers and Parents

1. 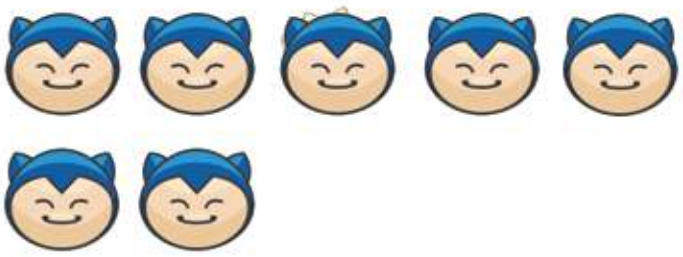 = ☐

2. 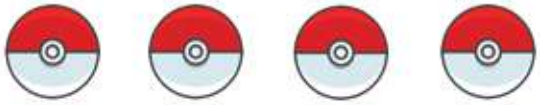 = ☐

3. 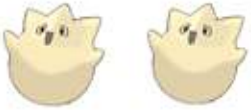 = ☐

4. 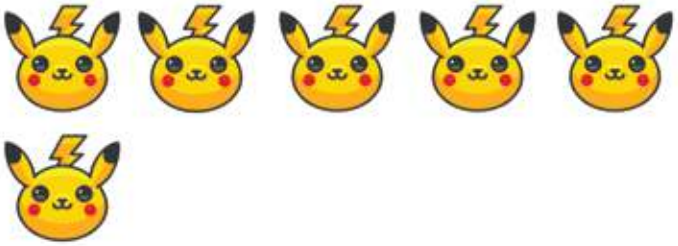 = ☐

5. 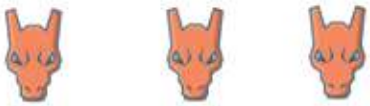 = ☐

You've Got This Math

Math and More For Teachers and Parents