Solve the Area Model

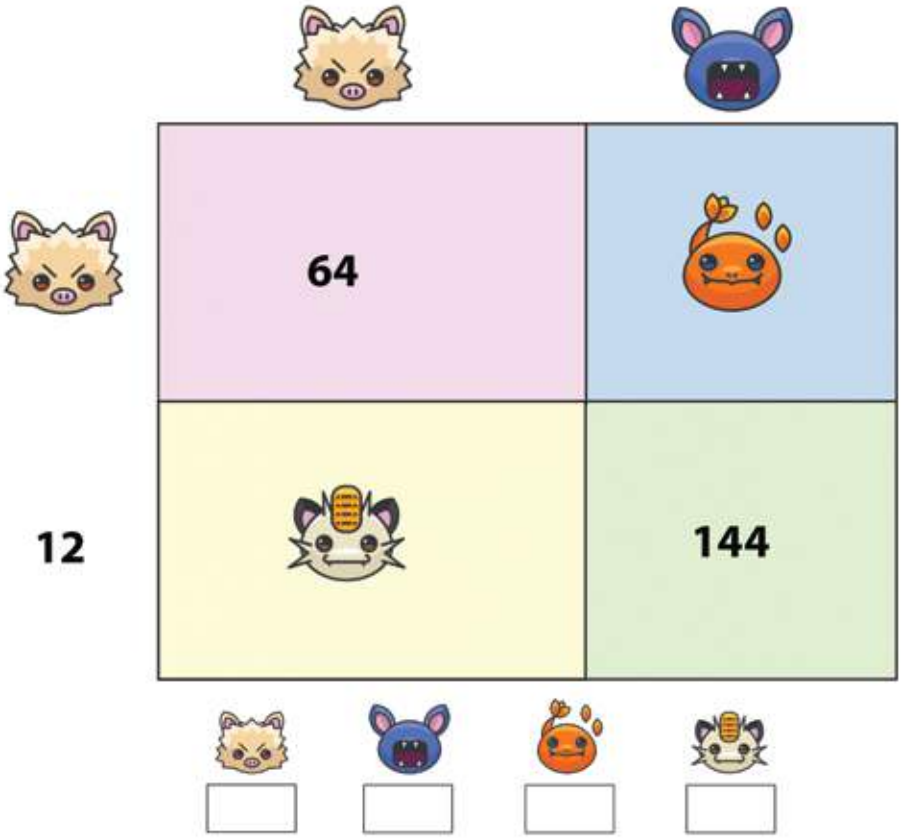

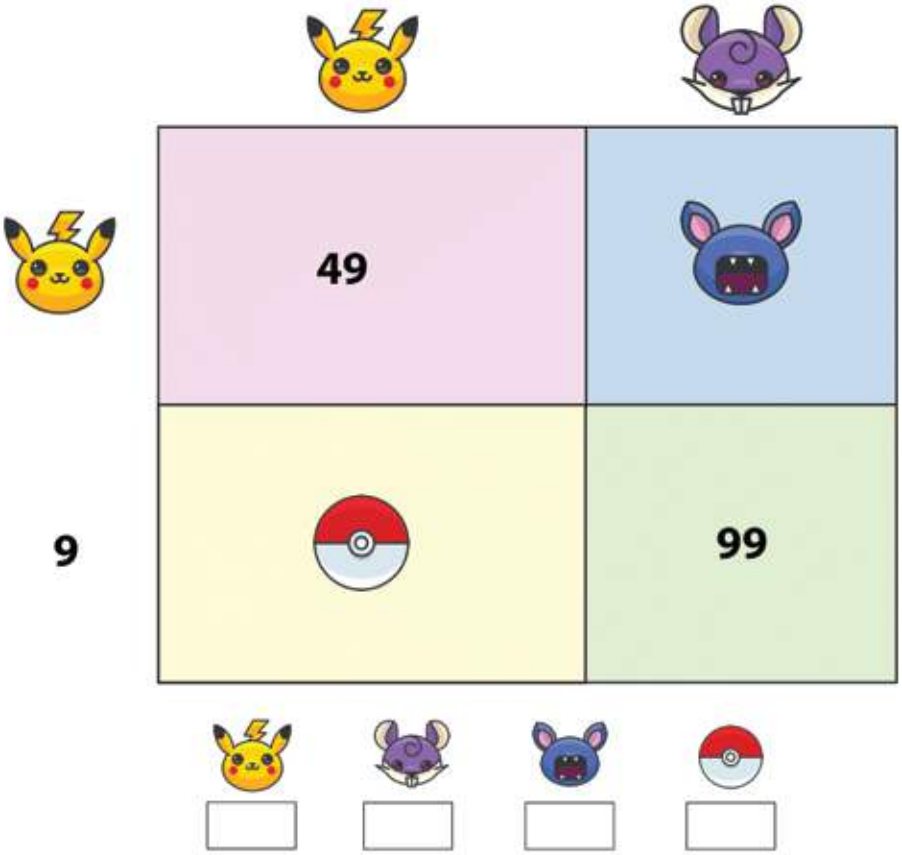

You've Got This Math
Math and More for Teachers and Parents

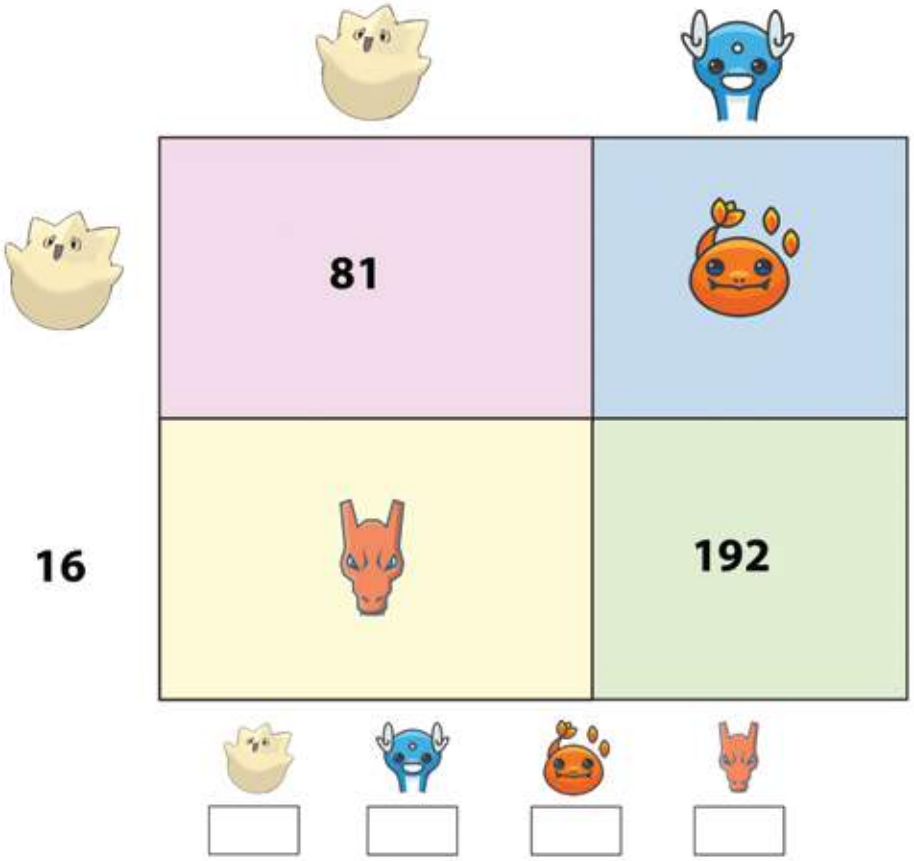

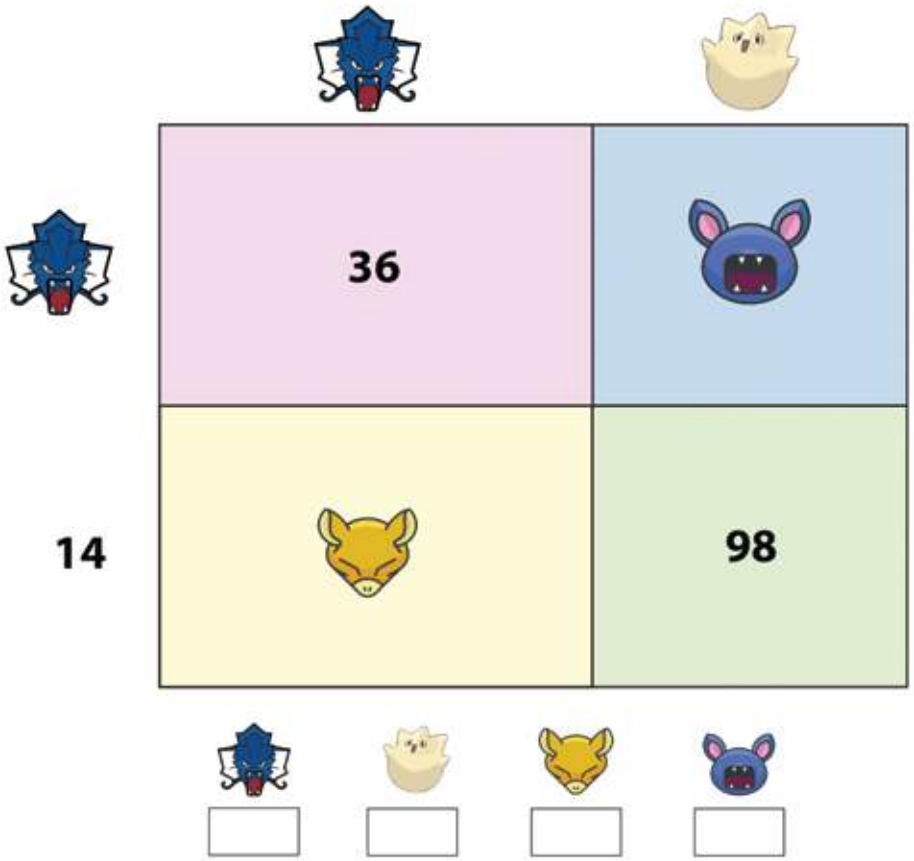

You've Got This Math
Math and More For Teachers and Parents