1.

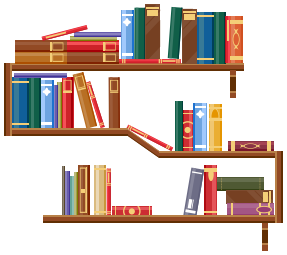

You want to place three books on each of your four shelves. How many books are required?

Answer:

2.

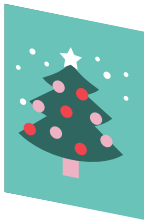

How many stickers are required overall if you want to offer each of your seven buddies two stickers?

Answer:

3.

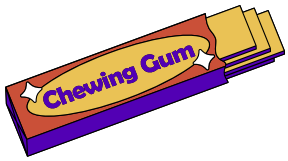

How many pieces of gum will you have overall if you buy three packs of gum, each of which contains 5 pieces?

Answer:

4.

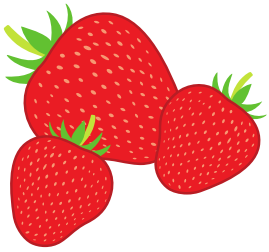

How many strawberries can you fit in both bowls if each one can hold six when you have two bowls?

Answer:

5.

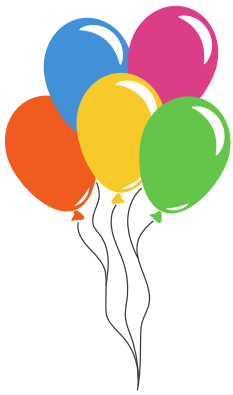

You wish to purchase 5 balloons, each of which costs $4. How much cash will it take to purchase all 5 balloons?

Answer:

6.

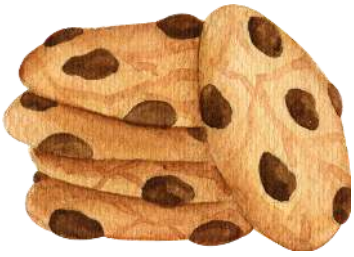

Ron has 8 friends. He wanted to give each of them 5 cookies. How many cookies did Ron needed?

Answer: