Name:

Counting Dots and Matching 1 to 20

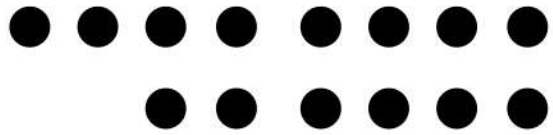

7

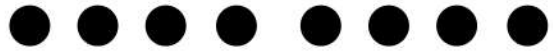

15

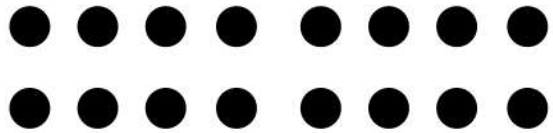

8

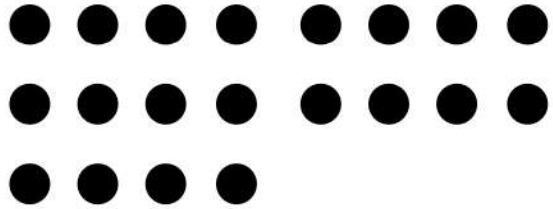

14

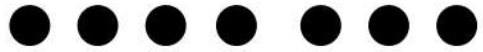

11

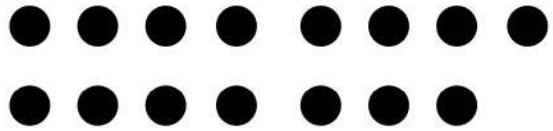

16

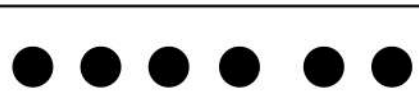

20

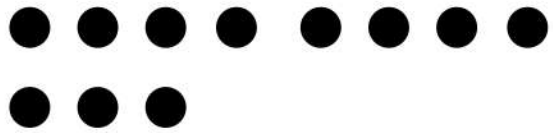

5

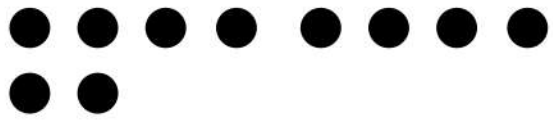

6

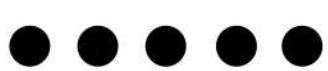

10

Name:

Counting Dots and Matching 1 to 20

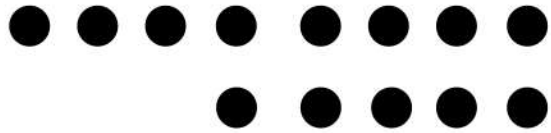

14

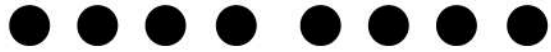

12

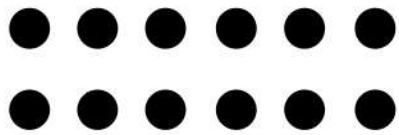

11

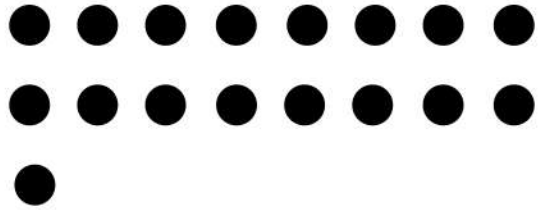

13

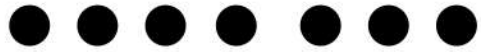

17

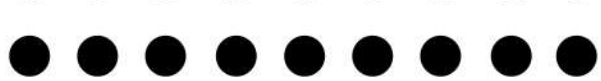

10

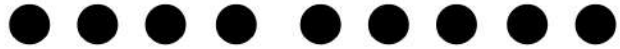

7

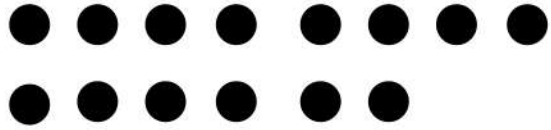

8

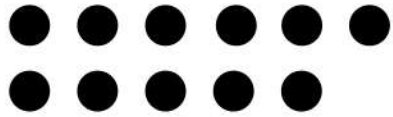

18

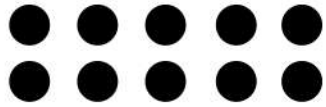

9

Name:

Counting Dots and Matching 1 to 20

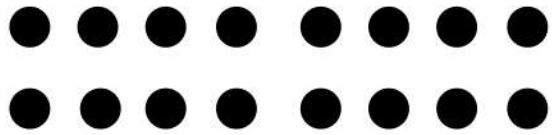

10

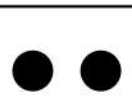

14

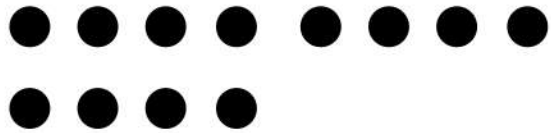

3

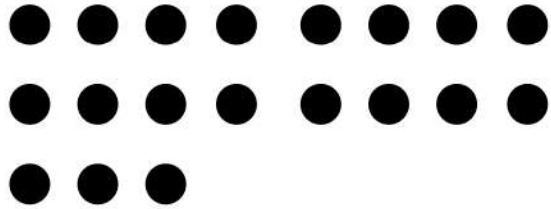

7

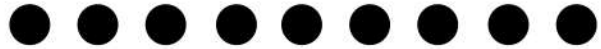

12

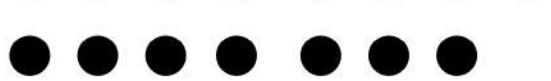

19

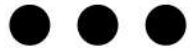

15

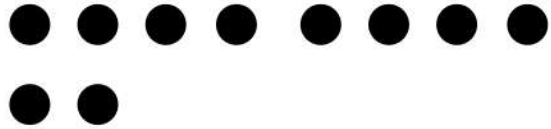

2

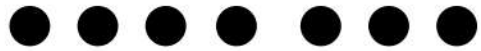

16

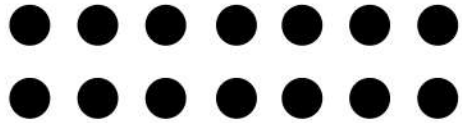

9

Name:

Counting Dots and Matching 1 to 20

● ● ● ● ● ● ● ● ● ● ●	20
●	11
● ● ● ● ● ● ● ● ● ● ● ● ●	17
● ● ● ● ● ● ● ● ● ● ● ● ● ● ● ● ● ●	13
● ● ● ●	18
● ● ● ● ● ● ● ● ● ● ● ● ● ● ● ● ●	1
● ● ● ● ● ● ● ●	5
● ● ● ● ● ●	8
● ● ● ● ● ● ● ● ● ● ● ● ● ● ● ● ● ● ● ●	4
● ● ● ● ●	6