1.

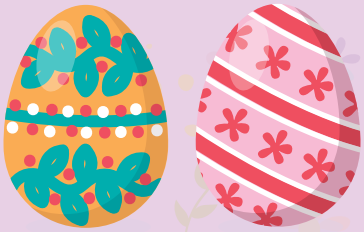

Kim buys 5 easter eggs in a day. How many eggs does she buy in 15 days ?

Answer : _____

2.

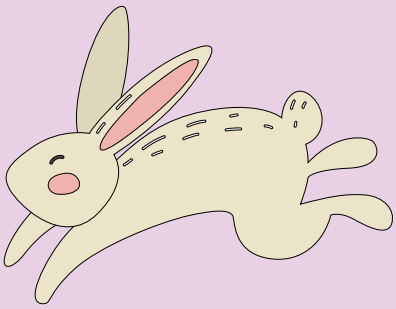

An Easter bunny has 2 legs, How many legs do 12 bunnies have?

Answer : _____

3.

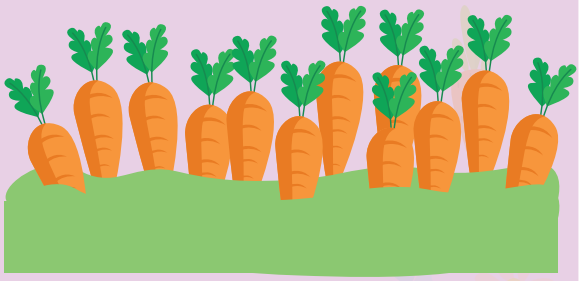

A farmer grows 16 carrots in a day . How many carrots does he grow in 7 days?

Answer : _____

4.

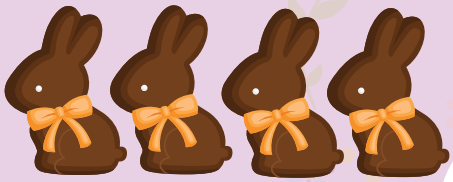

The price of 1 bunny chocolate $21, find the price of 2 bunny chocolates.

Answer : _____

You've Got This Math

5.

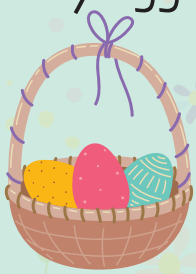

The kids collect 3 baskets of eggs at the Easter Sunday party. In one basket, there are 10 eggs. How many eggs do they collect?

Answer : _____

6.

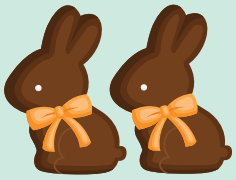

A sweet shop makes 42 bunny chocolates in 1 week. How many bunny chocolates does, the shopkeeper make in 1 month?

Answer : _____

7.

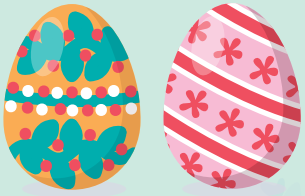

There are 23 mini Easter eggs in a packet. Robert buys 6 packets of mini eggs. How many mini eggs does he buy?

Answer : _____

8.

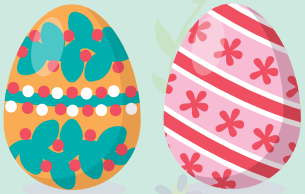

A packet of mini Easter egg costs $27. Find the total cost of 8 packets of mini eggs.

Answer : _____

You've Got This Math

9.

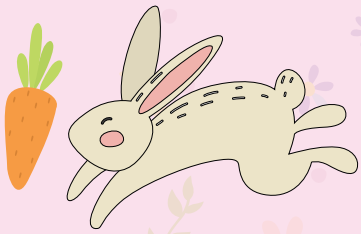

Little bunny eats 4 carrots in a day. How many carrots does bunny eat in 14 days?

Answer : _____

10.

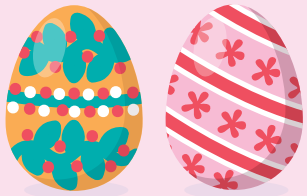

Dan needs 6 Easter eggs-to bake a cake. How many eggs does he need to bake 9 cakes?

Answer : _____

11.

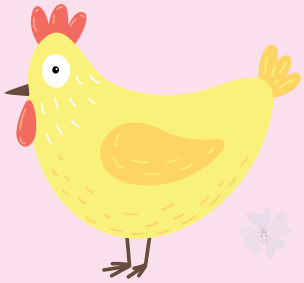

Dave buys 16 chickens for the Easter Sunday party. If the price of 1 chicken is $18, find the total cost of all the chickens.

Answer : _____

12.

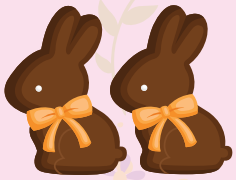

There are 20 bunny chocolates in a packet. How many bunny chocolates do 10 packets have?

Answer : _____

You've Got This Math