1.

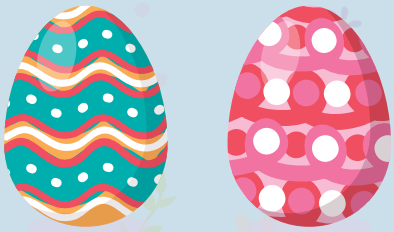

Dave buys 29. Easter eggs and gives 17 of them to his brother. How many eggs does he have?

Answer : _____

2.

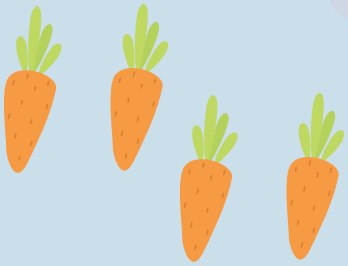

Peter buys 18 carrots and sells 9 of the carrots. How many carrots does he have now?

Answer : _____

3.

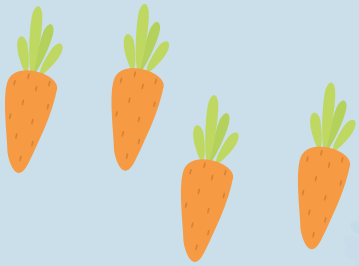

Richa grows 32 carrots and sells 15 of the carrots. How many carrots does he have ?

Answer : _____

4.

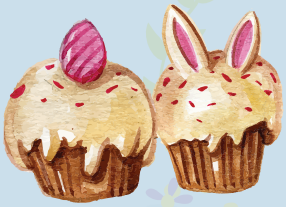

Claire bakes 10 Cakes for the Easter Sunday party. All her friends eat 6 cakes. How many cakes does she has?

Answer : _____

You've Got This Math

5.

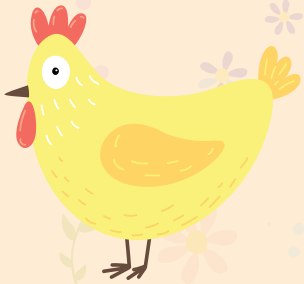

John buys 12 chickens for the Easter Sunday party. But he losts 4 chickens. How many chicken does he have now?

Answer : _____

6.

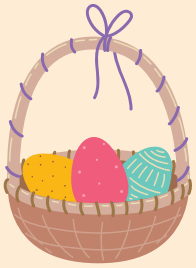

Jordan decorates 19 Easter baskets in art class. If he gives 12 of the baskets away to his friends, how many baskets does he left?

Answer : _____

7.

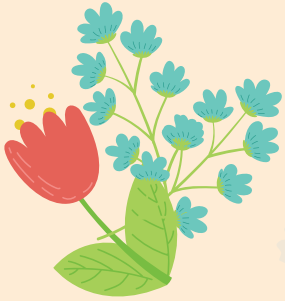

She picks 30 flower for Easter Sunday party, she gives 13 of them to her sister. How many flowers does she have?

Answer : _____

8.

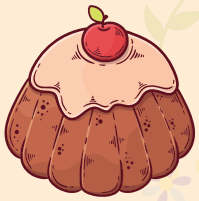

Wandy buys 15 Easter cookies for the Easter Sunday party. But she eats 5 of them. How many cookies does she have?

Answer : _____

You've Got This Math

9.

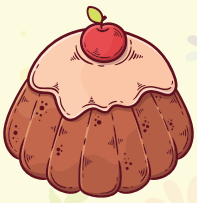

Peter buys 29 bunny cookies for Easter Sunday Party and eats 9 of them. How many cookies does he have?

Answer : _____

10.

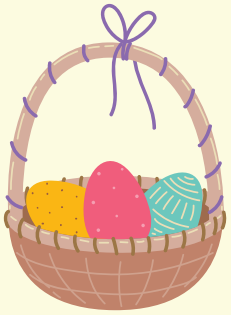

Dave decorates 16 Easter basket in Easter Sunday party and gives 2 of them. How many basket does he have left?

Answer : _____

11.

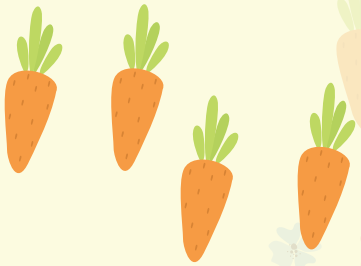

Claudia buys 15 carrots and sells 12 of them. How many carrots does she have?

Answer : _____

12.

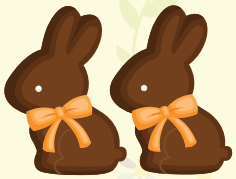

Jonny buys 62 bunny chocolates and gives 19 to her brother. How many chocolates does he have now ?

Answer : _____

You've Got This Math