Name: _____

Complete the addition sentences by counting the Objects

Count the objects and complete the addition sentences.

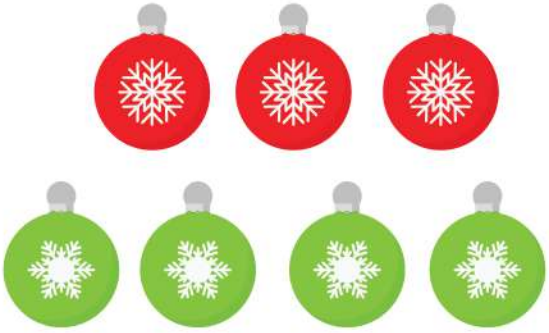

3 and 4 = 7

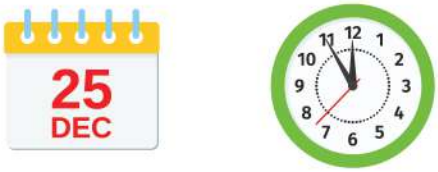

_____ and 1 = _____

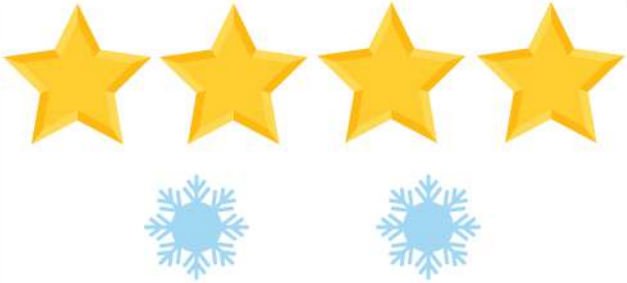

_____ and 2 = _____

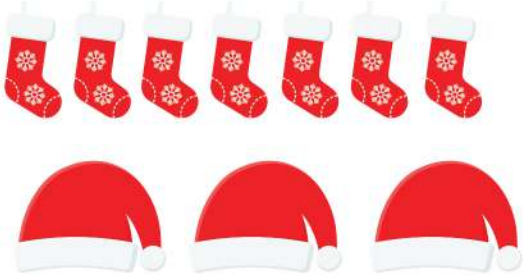

7 and _____ = _____

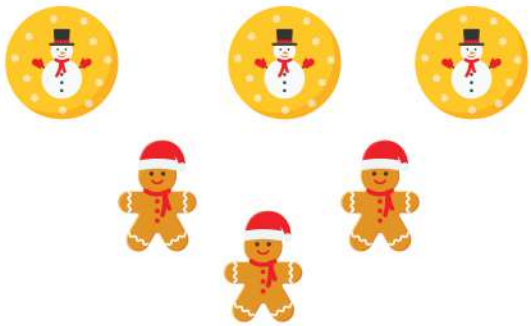

3 and _____ = _____

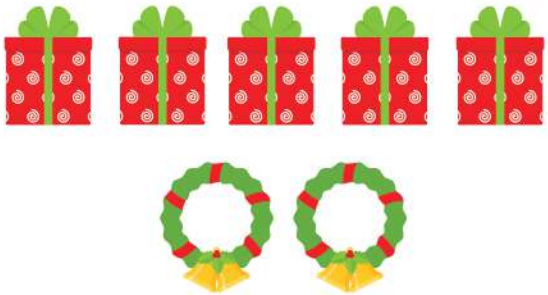

_____ and 2 = _____

Brainor Free Teaching Worksheets for Kids