Date:_____ Name:_____

Measurement of Length Using Scales

Cut the ruler from the worksheet and measure the following pictures

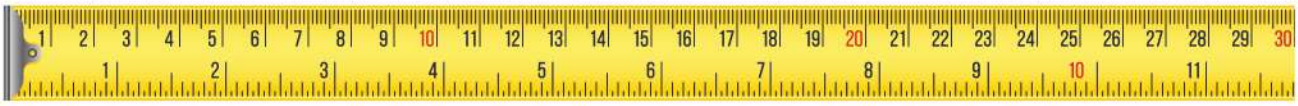

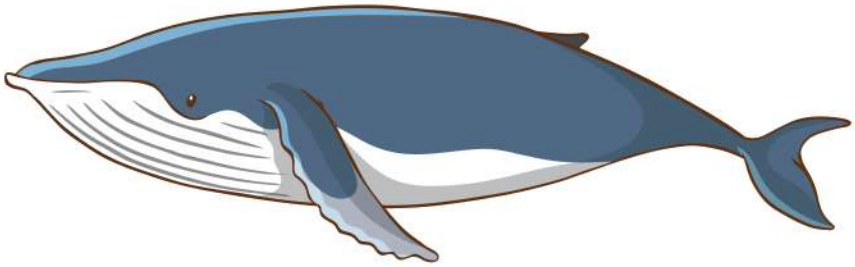

Length of the whale: 20 centimeters

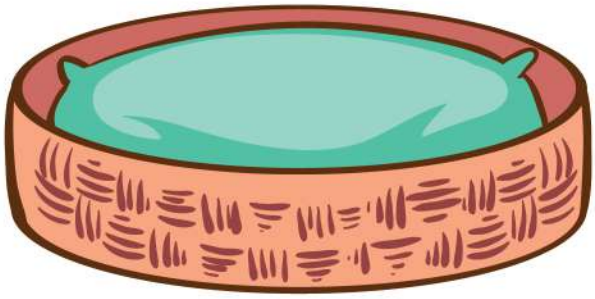

Length of the basket bed: _____ centimeters

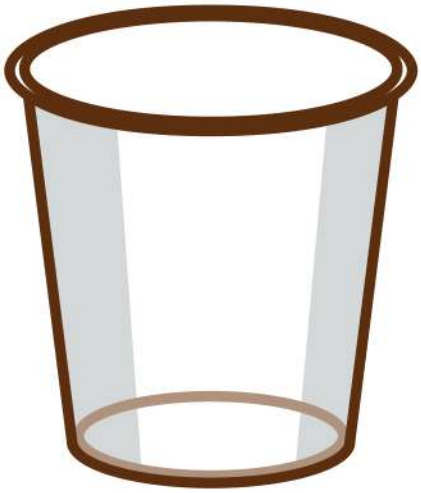

Height of the glass: _____ centimeters

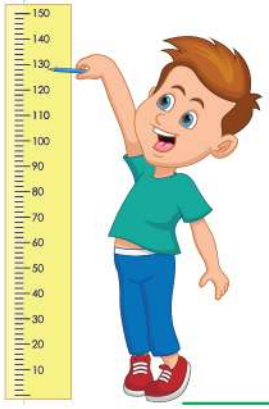

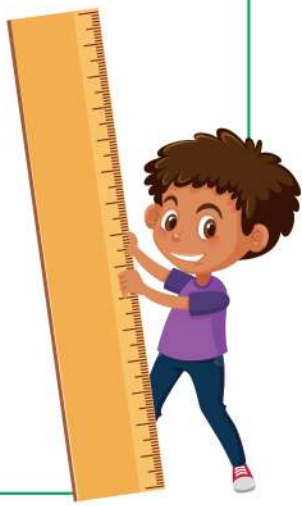