Name: _____

Count the Apples and Fill in the Gaps

Count the apples and then fill in the gaps with correct number of apples.

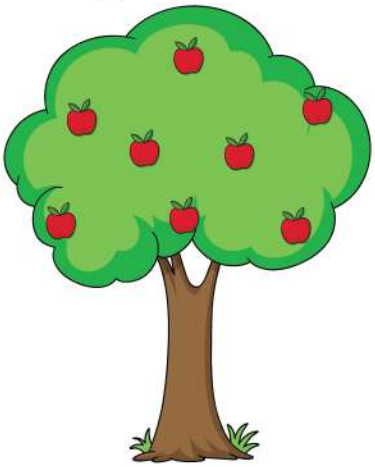

There are __8__ apples.

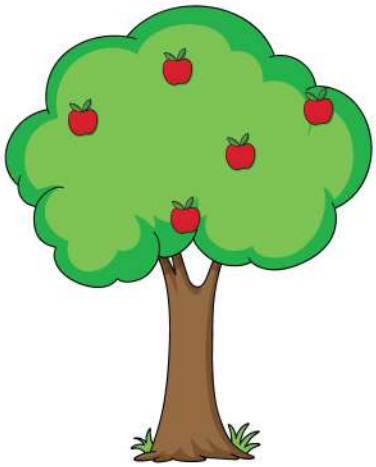

There are _____ apples.

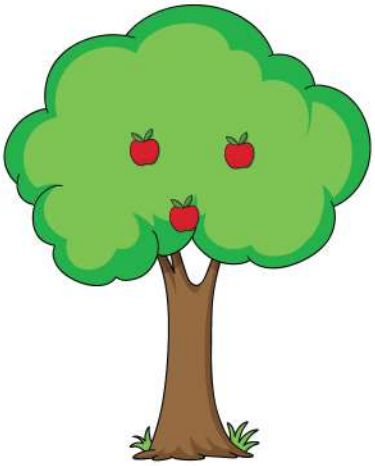

There are _____ apples.

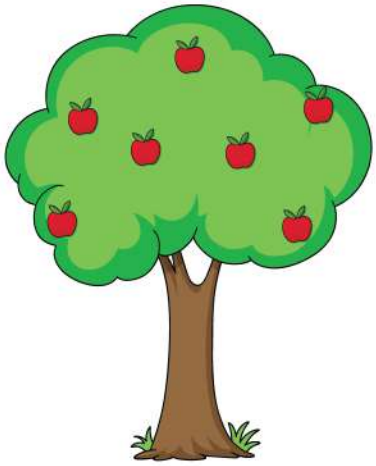

There are _____ apples.

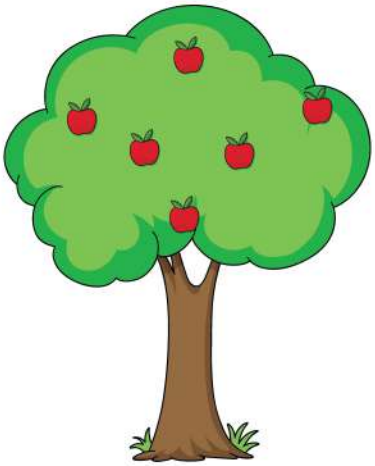

There are _____ apples.

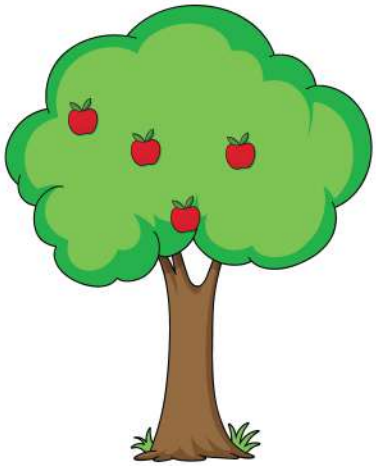

There are _____ apples.

You've Got This Math

Math and More for Teachers and Parents