Name:

Finding Missing Tally Marks from Patterns

1) 𝍸 𝍸 𝍸 || 𝍸 𝍸 𝍸 𝍸 𝍸 𝍸 𝍸 𝍸 ||||
𝍸 𝍸 𝍸 , _____ , 𝍸 𝍸 ||| , 𝍸 𝍸 | , 𝍸 𝍸

2) 𝍸 𝍸 𝍸 𝍸 𝍸 𝍸 𝍸 𝍸 𝍸 𝍸
𝍸 𝍸 ||| , 𝍸 𝍸 , _____ , 𝍸 |||| , 𝍸 |

3) 𝍸 𝍸 𝍸 𝍸
𝍸 |||| , 𝍸 || , _____ , 𝍸 𝍸 ||| , 𝍸 𝍸 |

4) 𝍸 𝍸 𝍸 𝍸 𝍸 𝍸 𝍸 || 𝍸 𝍸 𝍸 𝍸 |
𝍸 𝍸 𝍸 |||| , 𝍸 𝍸 𝍸 , _____ , 𝍸 ||| ,

5) 𝍸 𝍸 𝍸 𝍸 𝍸 𝍸 𝍸 𝍸 𝍸 𝍸 𝍸 𝍸 𝍸 𝍸
𝍸 𝍸 𝍸 𝍸 𝍸 , 𝍸 𝍸 𝍸 𝍸 , 𝍸 𝍸 𝍸 𝍸 , _____ ,
𝍸 𝍸 𝍸
𝍸 𝍸 𝍸

6) 𝍸 𝍸 𝍸 | 𝍸 𝍸 𝍸 𝍸 𝍸 𝍸 𝍸 𝍸 |||
𝍸 𝍸 𝍸 , 𝍸 𝍸 𝍸 , _____ , 𝍸 𝍸 𝍸 𝍸 ,
𝍸 𝍸 𝍸 𝍸 𝍸
𝍸 𝍸 𝍸 𝍸 ||