Name:

Flower in a Garden for Bar Graph

Complete the bar graph according to the table.

Flowers	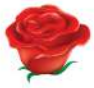	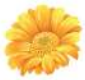	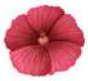	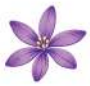	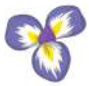
Numbers	70	55	75	90	65

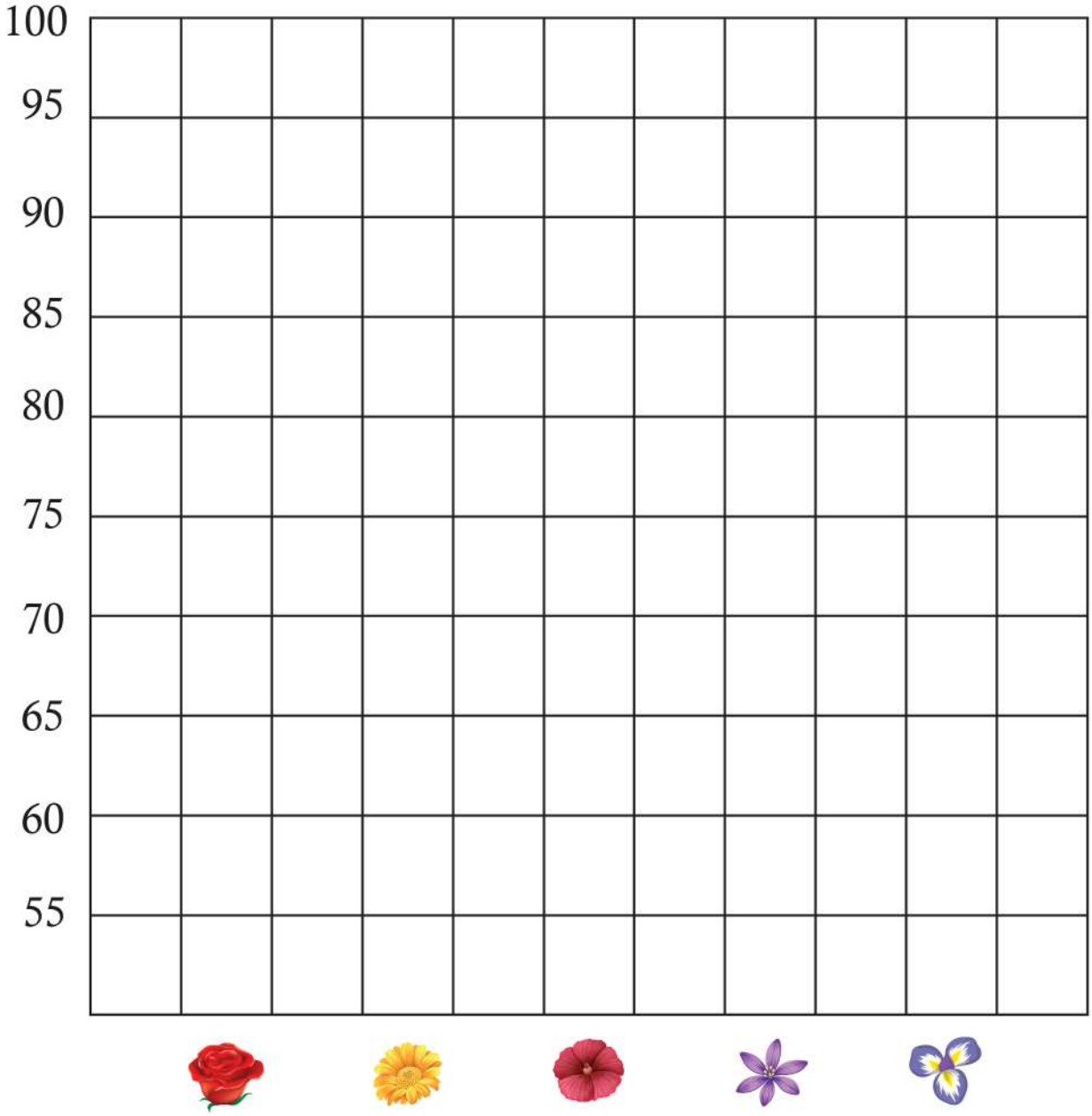

You've Got This Math