Name:

Worksheet for Counting Backwards from 10 and Filling Gaps

1) Counting by 1 from 6 to 1

6		4			1

2) Counting by 1 from 7 to 2

	6		4		2

3) Counting by 1 from 8 to 3

	7			4	

4) Counting by 1 from 10 to 5

10	9		7		

5) Counting by 1 from 9 to 4

	8			6	

6) Counting by 1 from 7 to 2

		5		3	

You've Got This Math