Name:

Worksheet for Writing Missing Numbers from 100 Backwards

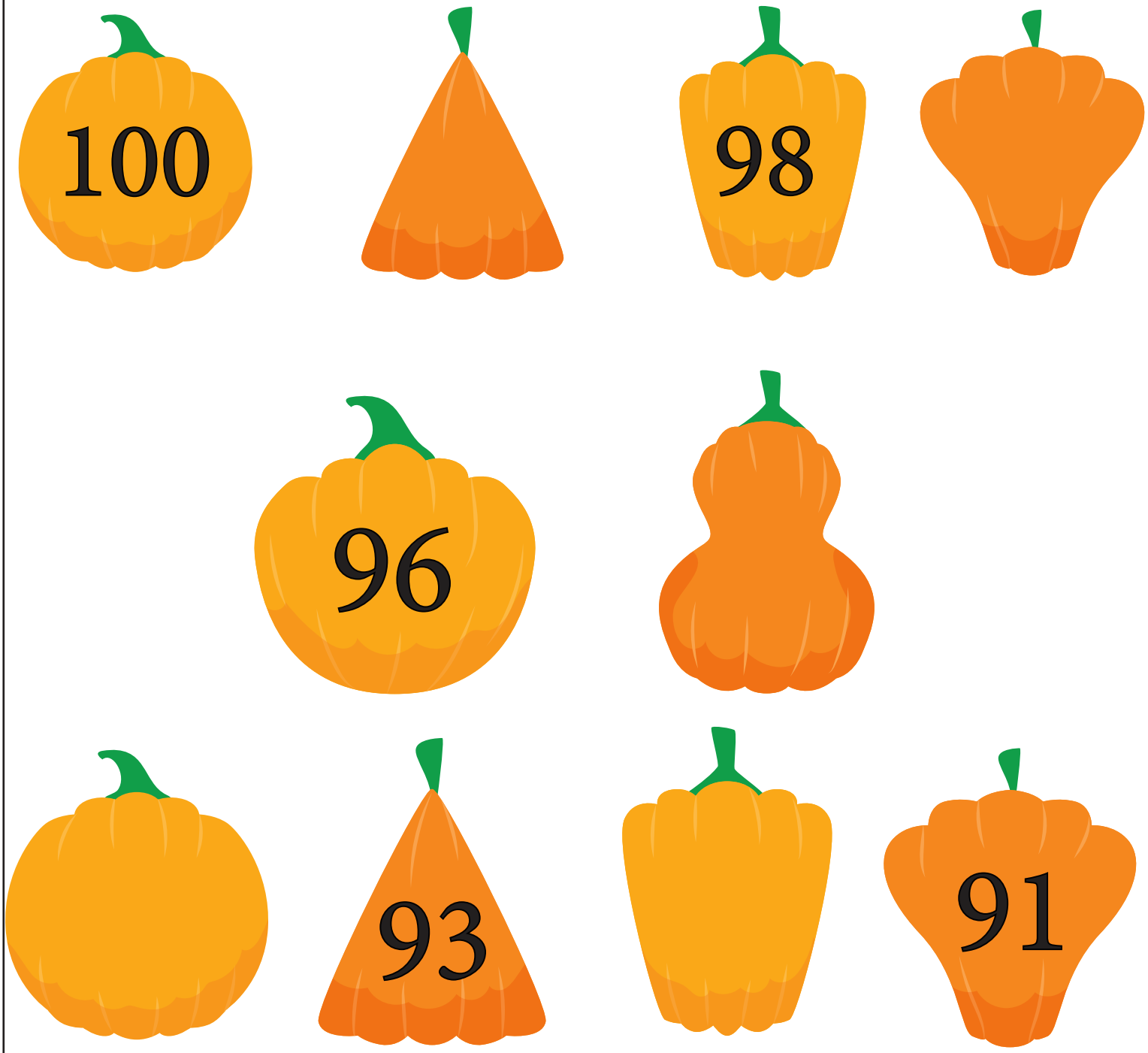

Name:

Worksheet for Writing Missing Numbers from 100 Backwards

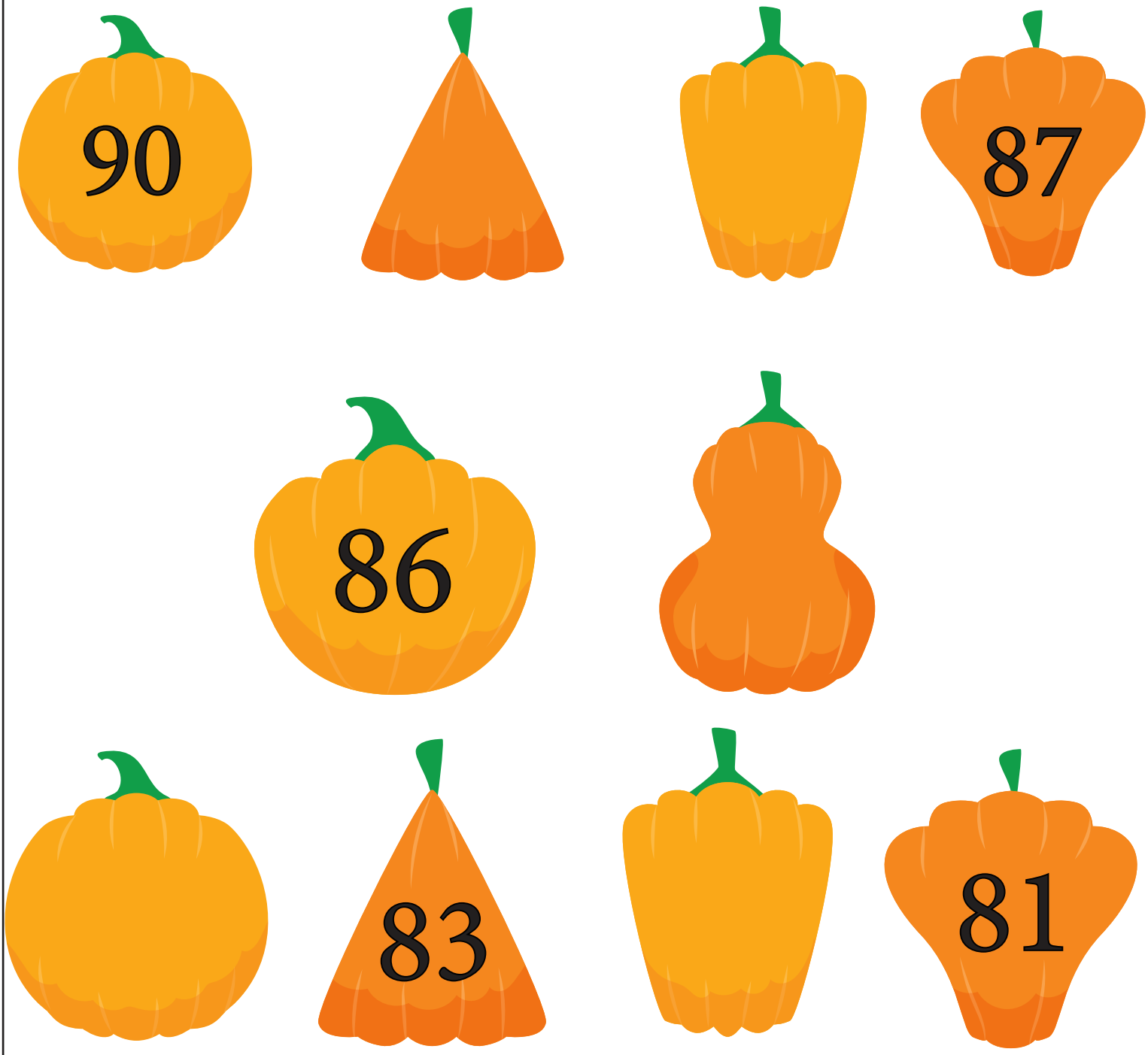

You've Got This Math

Name:

Worksheet for Writing Missing Numbers from 100 Backwards

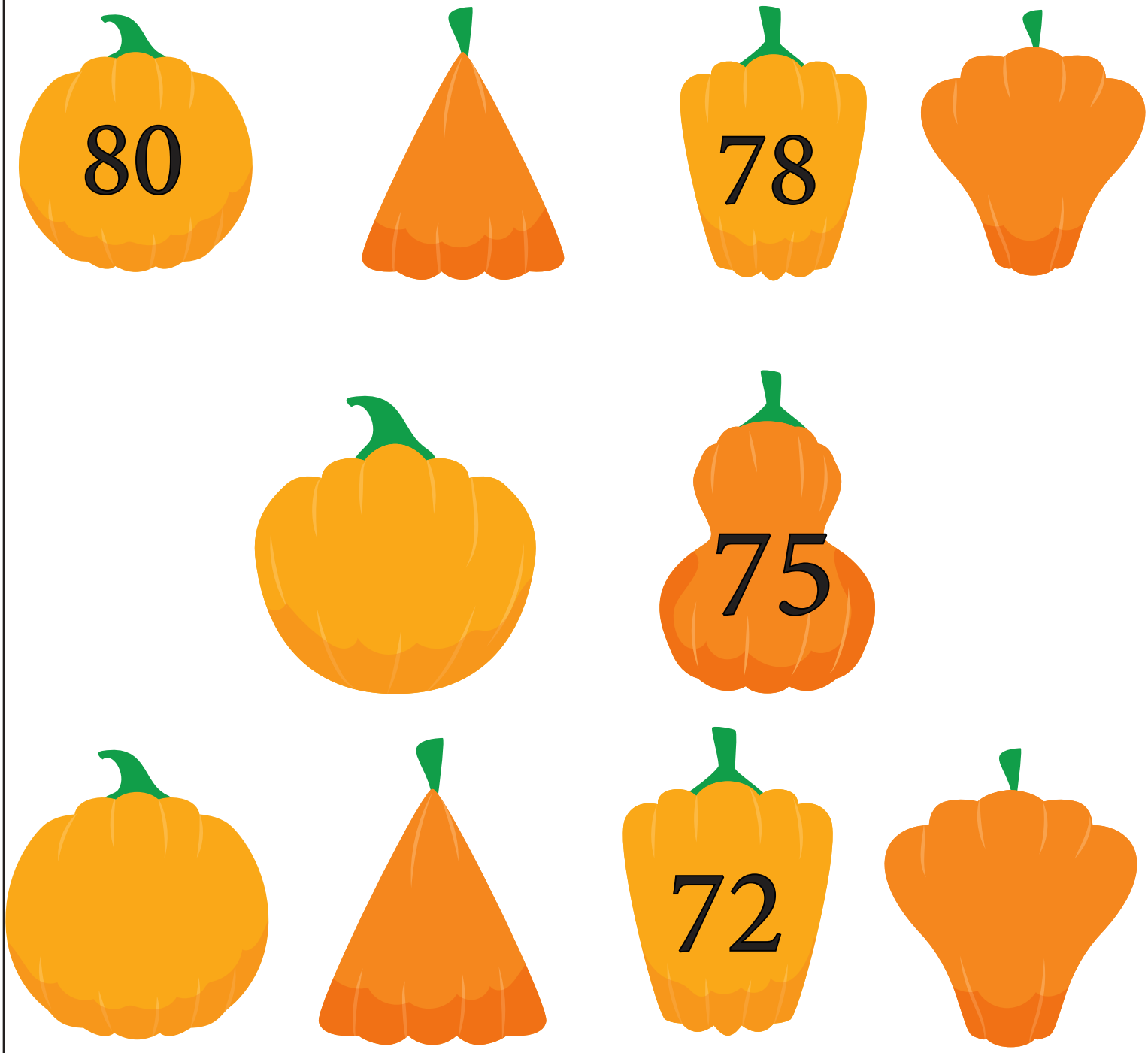