Name:

Worksheet for Counting Backwards from 100 and Filling Gaps

1) Counting by 1 from 55 to 50

55		53			50

2) Counting by 1 from 48 to 43

48			45		43

3) Counting by 1 from 45 to 40

	44		42		40

4) Counting by 1 from 42 to 37

42	41		39		

5) Counting by 1 from 40 to 35

40	39			36	

6) Counting by 1 from 38 to 33

38	37				33

You've Got This Math

Name:

Worksheet for Counting Backwards from 100 and Filling Gaps

1) Counting by 1 from 20 to 15

20		18			15

2) Counting by 1 from 16 to 11

16			13		11

3) Counting by 1 from 18 to 13

	17		15		13

4) Counting by 1 from 7 to 2

7	6		4		

5) Counting by 1 from 13 to 8

13	12			7	

6) Counting by 1 from 9 to 4

9	8				4

You've Got This Math