Name:

Worksheet for Counting Backwards from 50 and Filling Gaps

1) Counting by 1 from 22 to 17

22		20			18

2) Counting by 1 from 20 to 15

20			17		15

3) Counting by 1 from 19 to 14

	18		16		14

4) Counting by 1 from 15 to 10

15	14		12		

5) Counting by 1 from 12 to 7

12	11			8	

6) Counting by 1 from 9 to 4

9	8				4

You've Got This Math