Name:

Worksheet for Writing Missing Numbers from 50 Backwards

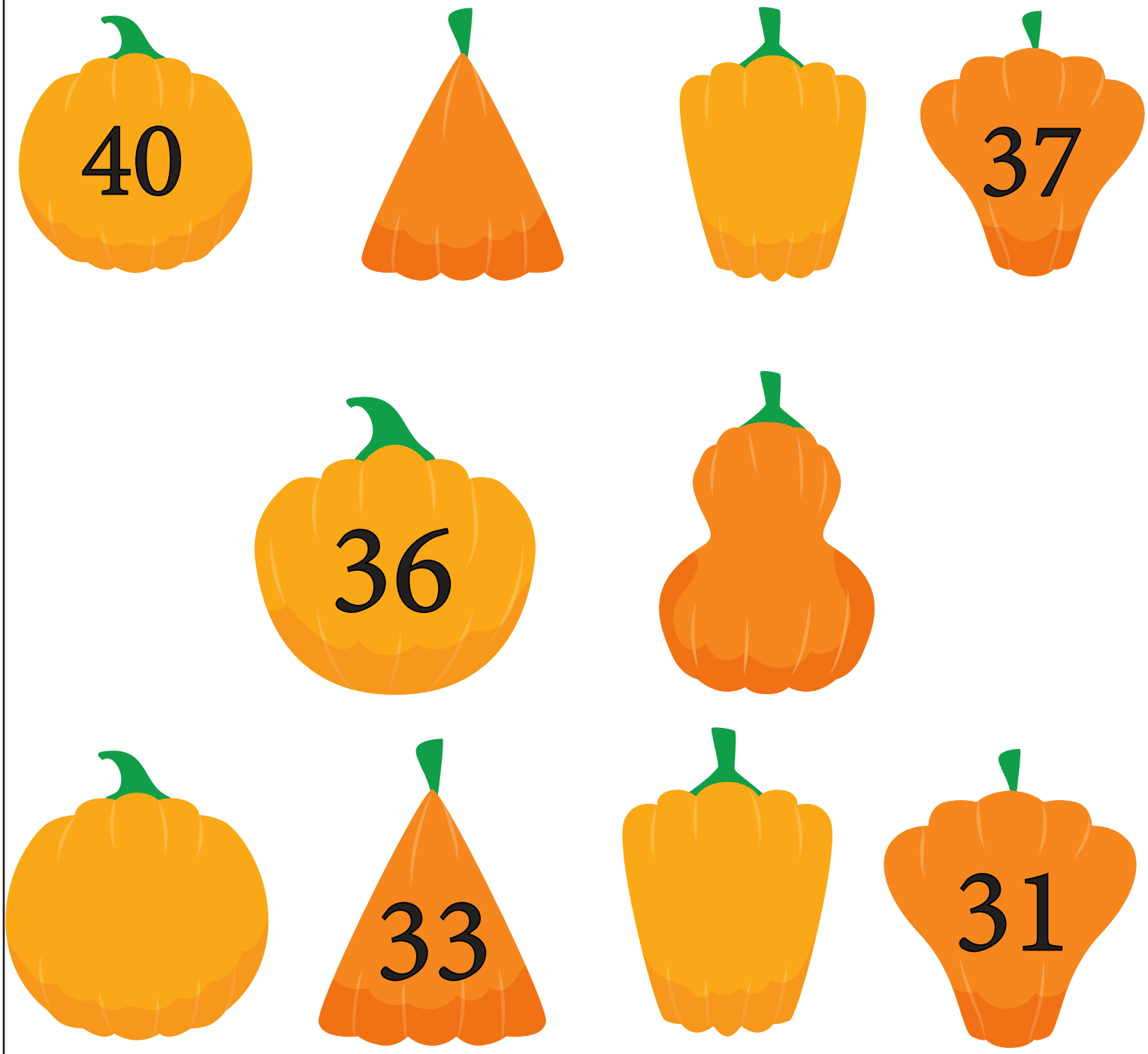

You've Got This Math

Name:

Worksheet for Writing Missing Numbers from 50 Backwards

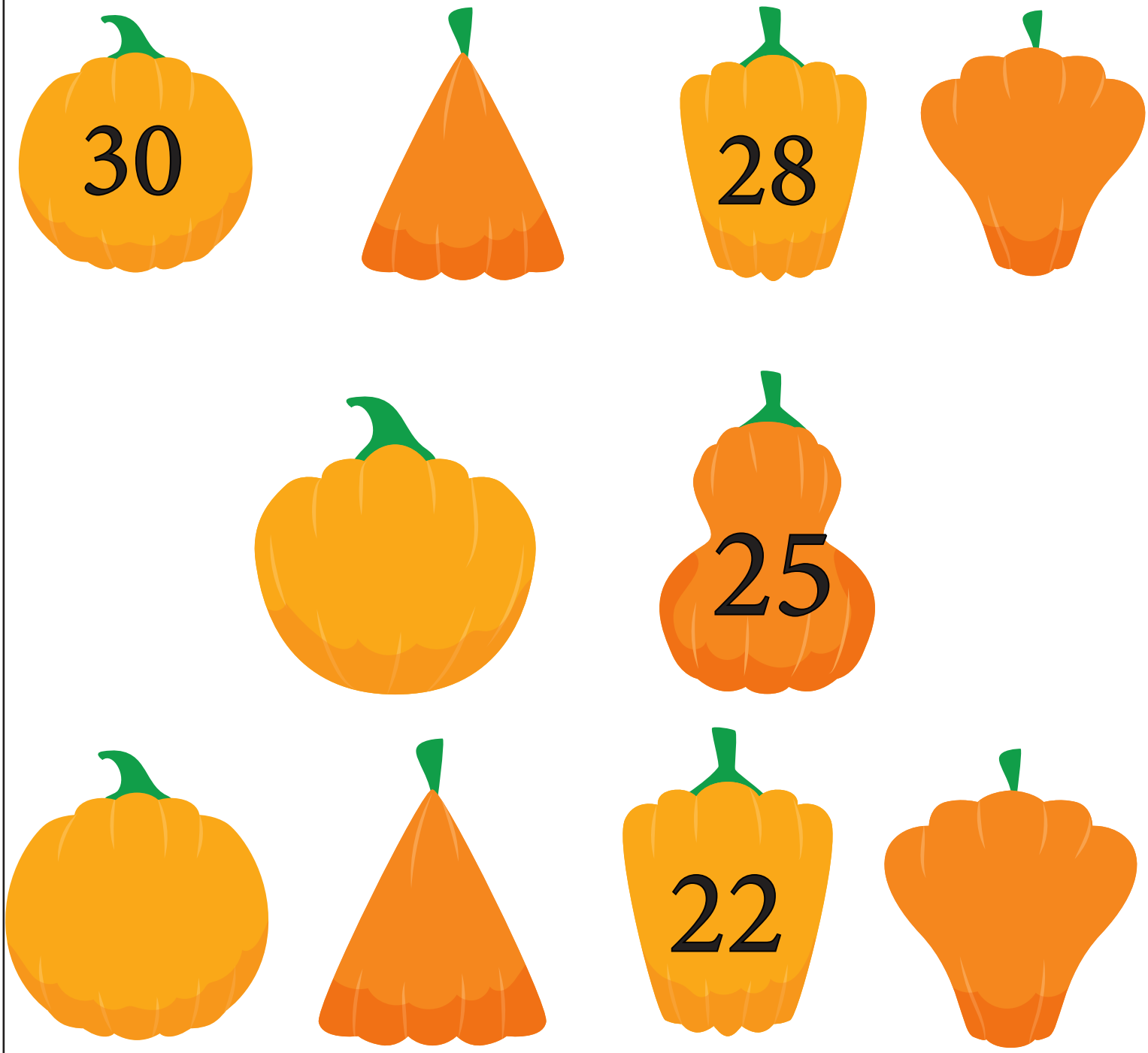