Date :

Name :

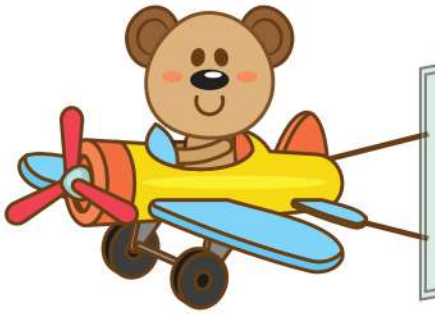

Counting Dots and Circling Correct Answers Using Ten Frames

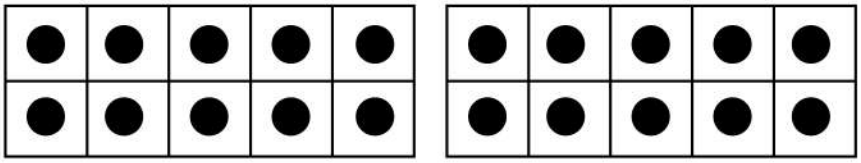

20 11 18

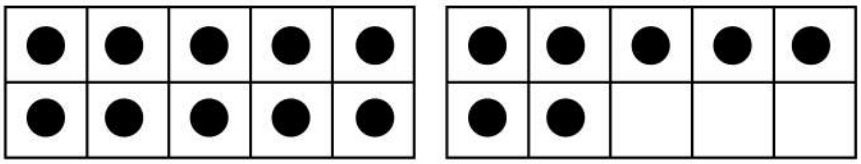

17 13 18

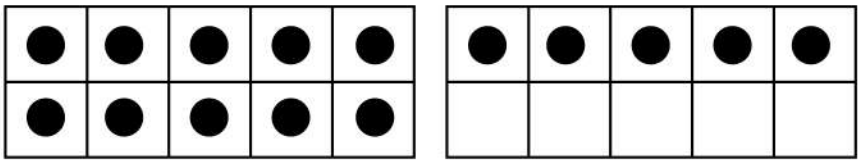

15 11 19

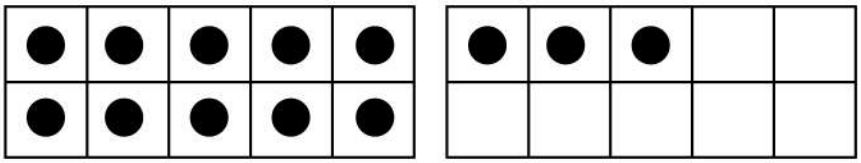

20 13 15

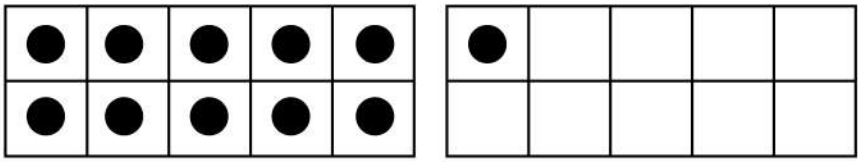

11 12 18

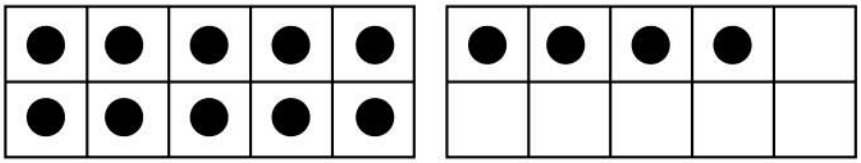

20 14 15

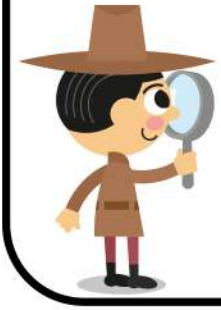

You've Got This Math