Date :

Name :

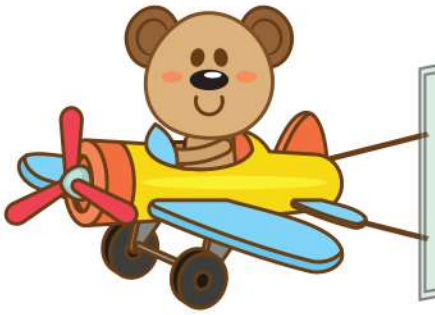

Counting Dots and Circling Correct Answers Using Ten Frames

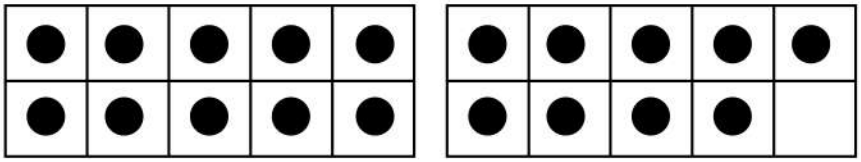

20 11 19

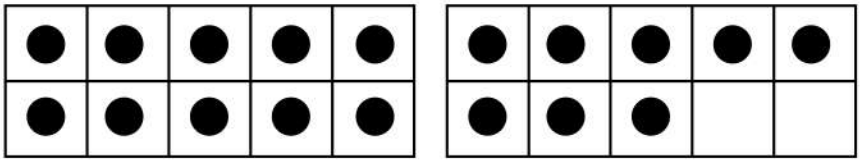

17 13 18

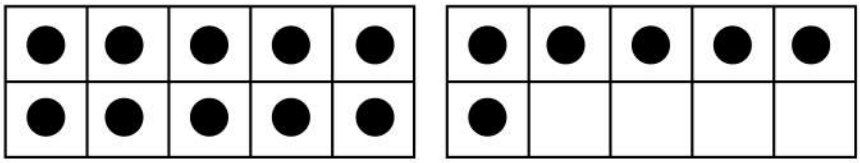

16 11 19

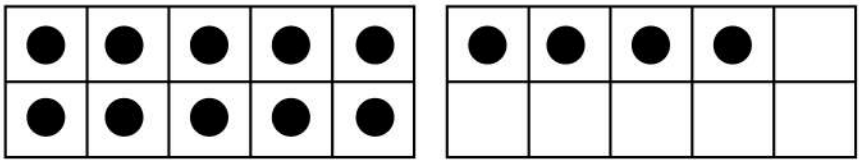

20 14 15

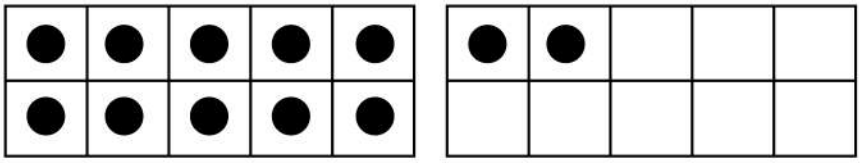

13 12 18

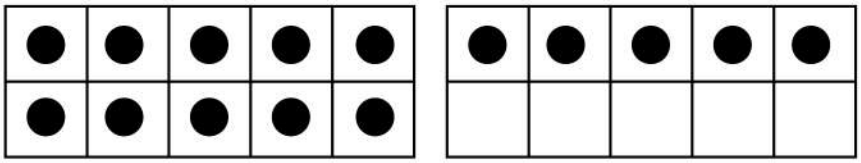

20 11 15

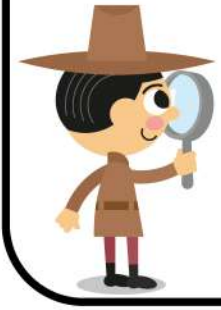

You've Got This Math