Date:

Name:

Drawing Hands of Clocks to the Quater Hours Worksheet

Draw hands for each clock for the time given below:

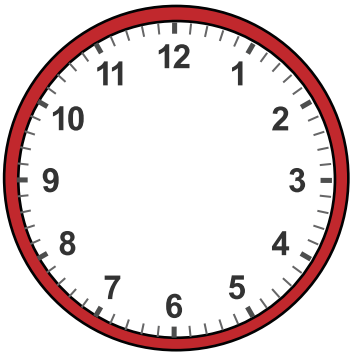

1:45

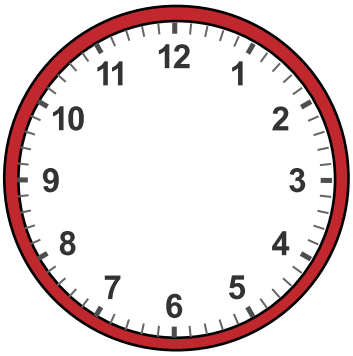

11:45

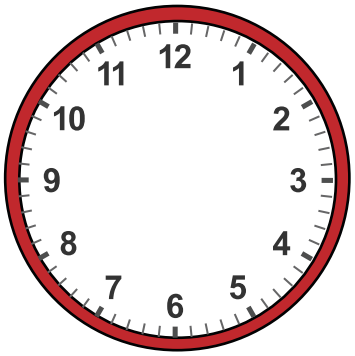

13:45

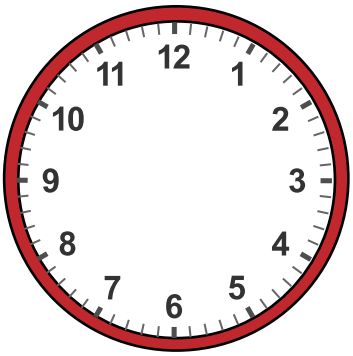

15:45

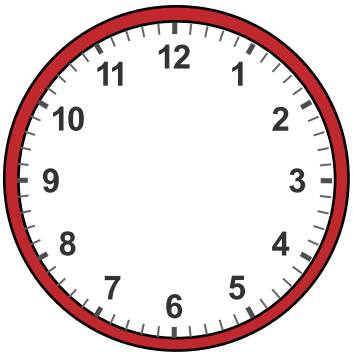

21:45

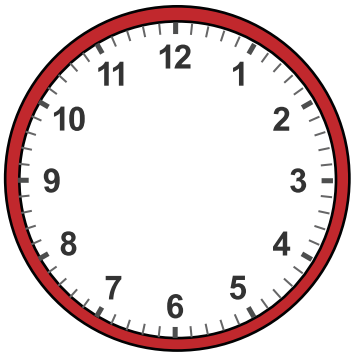

9:45

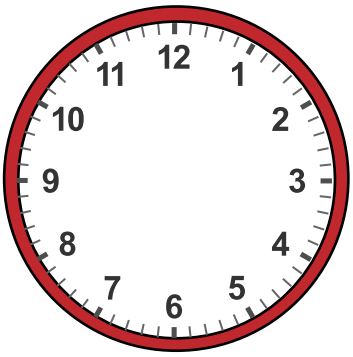

10:45

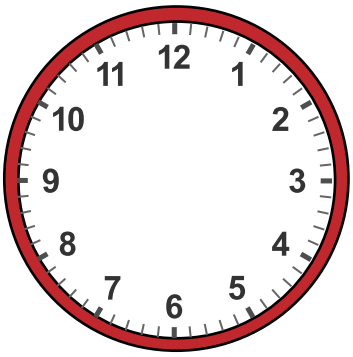

7:45

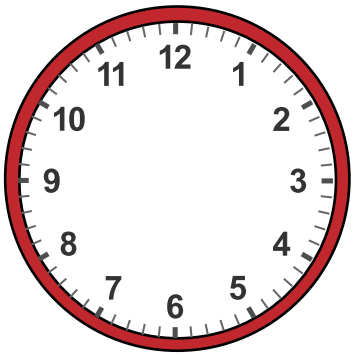

4:45

You've Got This Math