Date:

Name:

Drawing Hands of Clocks to the Quater Hours Worksheet

Draw hands for each clock for the time given below:

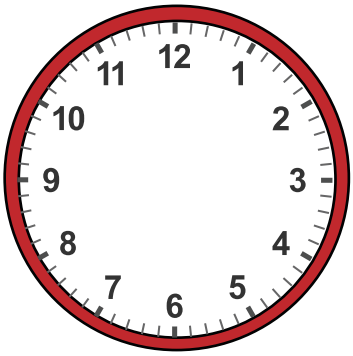

22:45

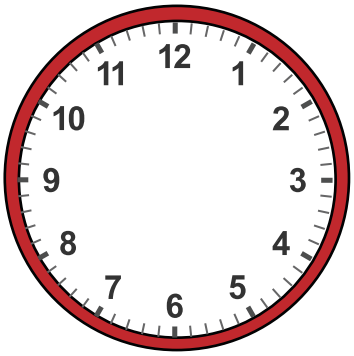

13:45

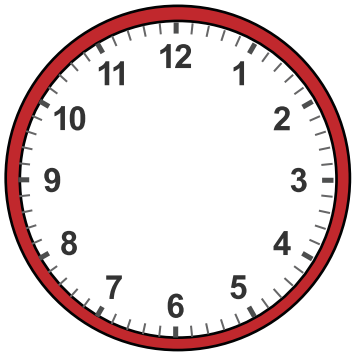

12:45

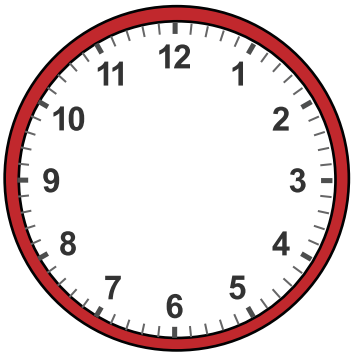

14:45

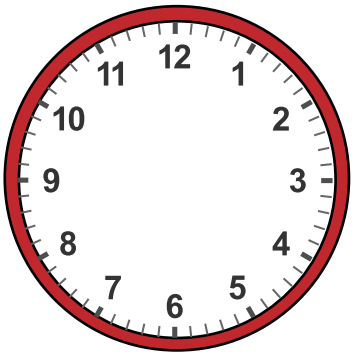

23:45

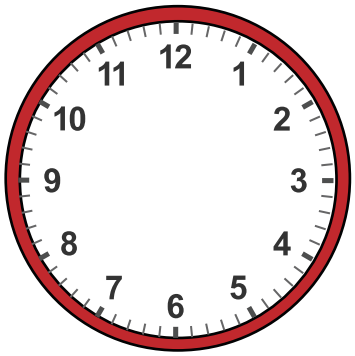

8:45

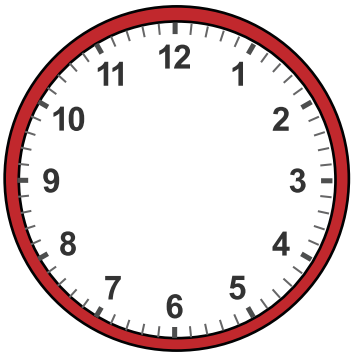

6:45

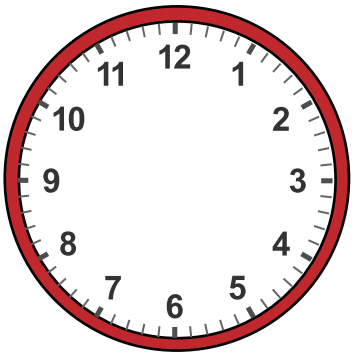

8:45

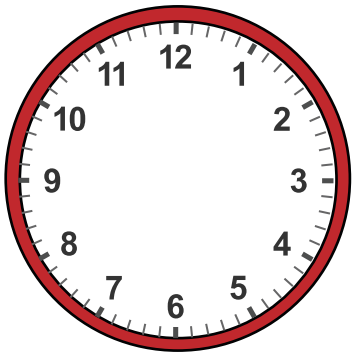

17:45

You've Got This Math