Date:

Name:

Finding Forward and Backward Elapsed Time to the Quater Hour Worksheet

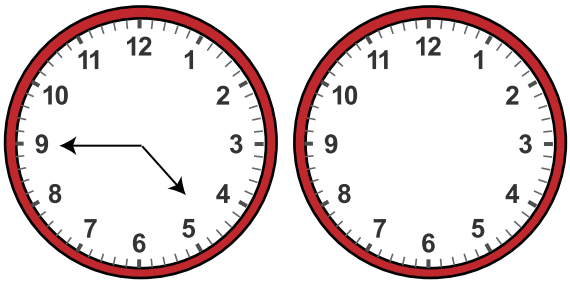

Draw hands for each clock for the time it was or it will be:

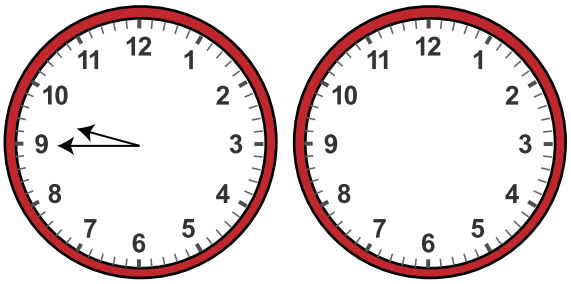

What time it will be in 2 hours?

Answer:

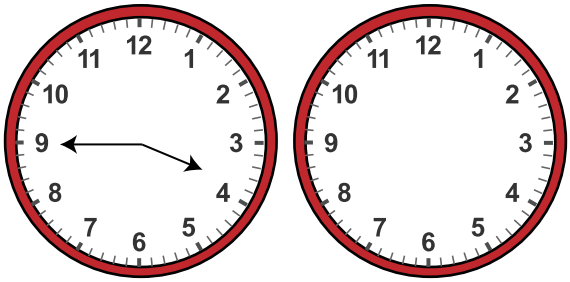

What time was it 1 hour ago?

Answer:

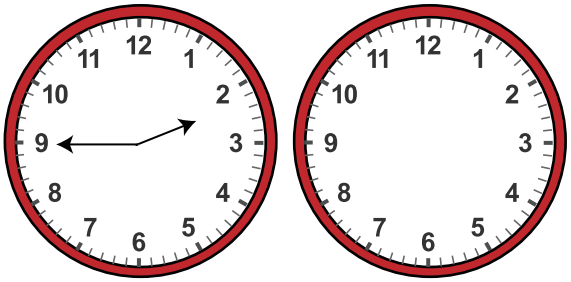

What time it will be in 4 hours?

Answer:

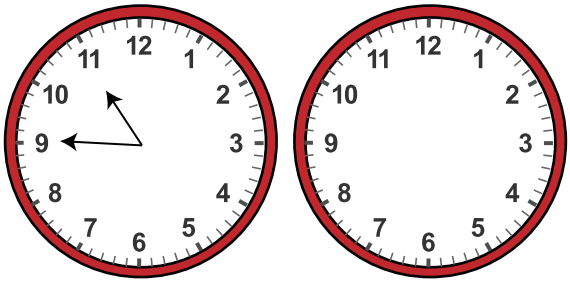

What time was it 3 hour ago?

Answer:

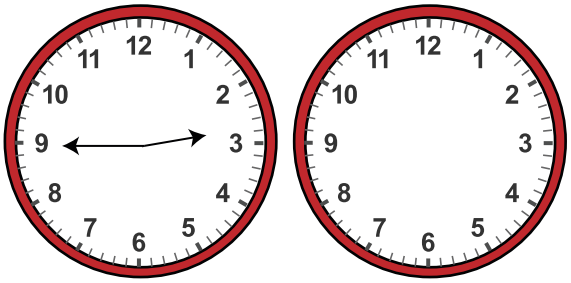

What time it will be in 3 hours?

Answer:

What time was it 6 hour ago?

Answer:

You've Got This Math