Directions:

Cut out clip cards on card stock paper.

Have students place clips on all correct answers. There may be more than one on each card.

Review answers with children to make sure there are no misunderstandings.

Needed: (affiliate)

Card stock

Clothes pins

Terms of use:

YOU MAY…

- Print as many copies as you would like for your OWN personal use
- Save this file on YOUR computer
- Share on a blog, facebook page, ect as long as there is a direct link to You've Got This

PLEASE DO NOT…

- Make copies to give to your fellow teachers or friends. Please share the link with them so they can download their own personal copy.
- Save to any file that can be accessed by anyone besides you. This includes dropbox, 4shared, facebook groups, shared drives, ect
- E-mail just the PDF
- Claim this printable as your own
- Post just the PDF on your blog, facebook page, ect
- Sell or profit in any way from the PDF

Clip art by https://www.teacherspayteachers.com/Store/Catherine-S and

Thank you for downloading!

This was created by
You've Got This Math

YOU MAY…
Print as many copies as you would like for your OWN personal use
Save this file on YOUR computer
Share on a blog, facebook page, ect as long as there is a direct link to You've Got This

PLEASE DO NOT…
Make copies to give to your fellow teachers or friends. Please share the link with them so they can download their own personal copy.
Save to any file that can be accessed by anyone besides you. This includes dropbox, 4shared, facebook groups, shared drives, ect
E-mail just the PDF
Claim this printable as your own
Post just the PDF on your blog, facebook page, ect
Sell or profit in any way from the PDF

You May Also Like:

Time Clip Cards

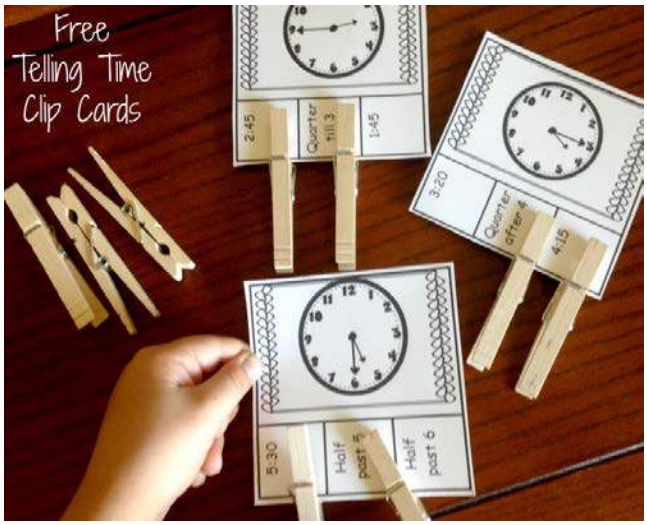

Connect Four

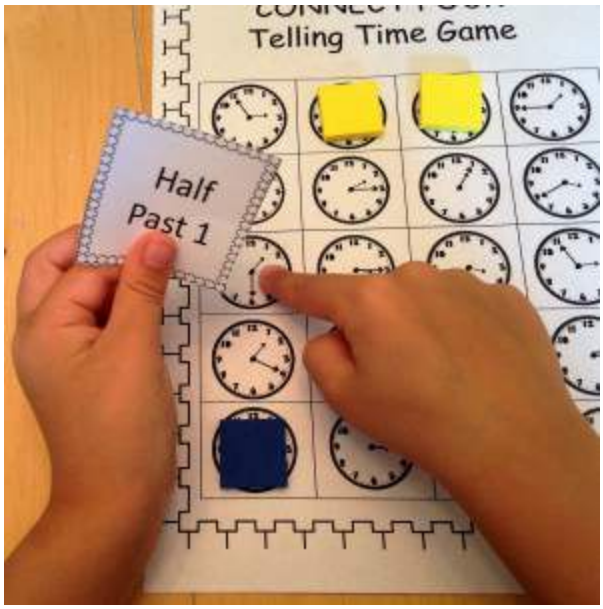

Elapsed Time Word Problem

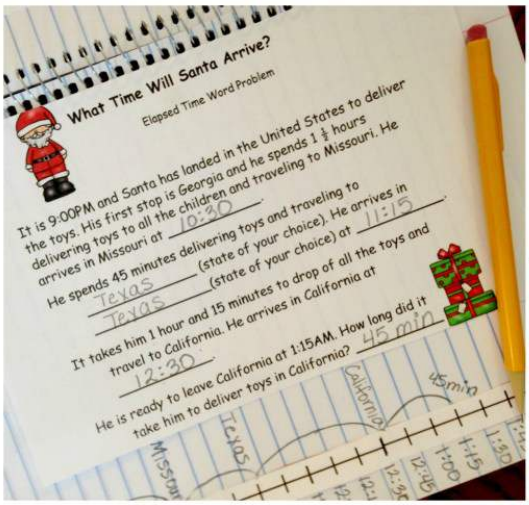

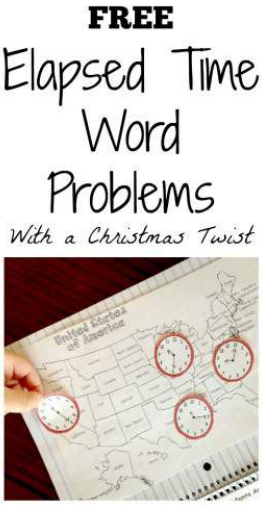

Time BINGO

Prep – Work

1. Print off cards on card stock
2. Gather up clothes pins

How To Play

1. Have children figure out what the time is on the clock
2. Have children mark the correct answer using a clothes pin

http://www.teacherspayteachers.com/Store/Zip-a-dee-doo-dah-Designs

1:00	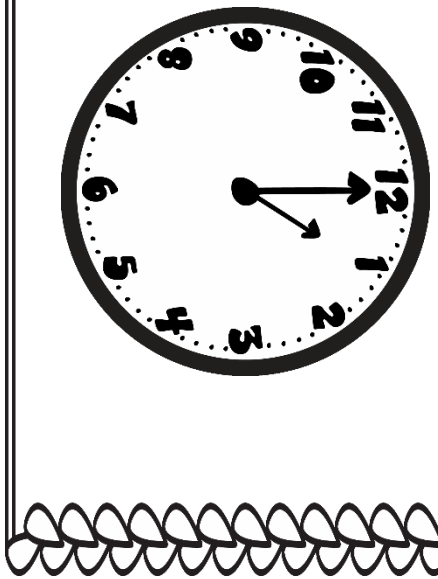
12:05	
2:00	

1:20	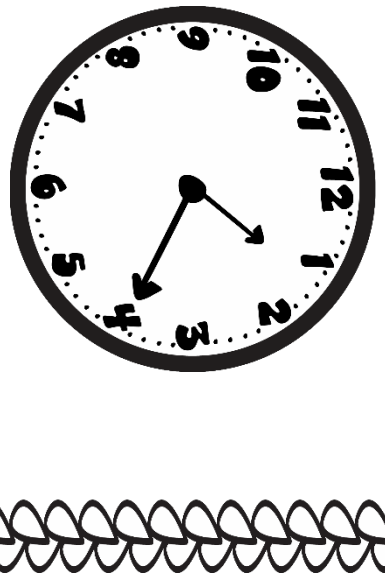
Quarter after 1	
4:05	

Quarter till 12	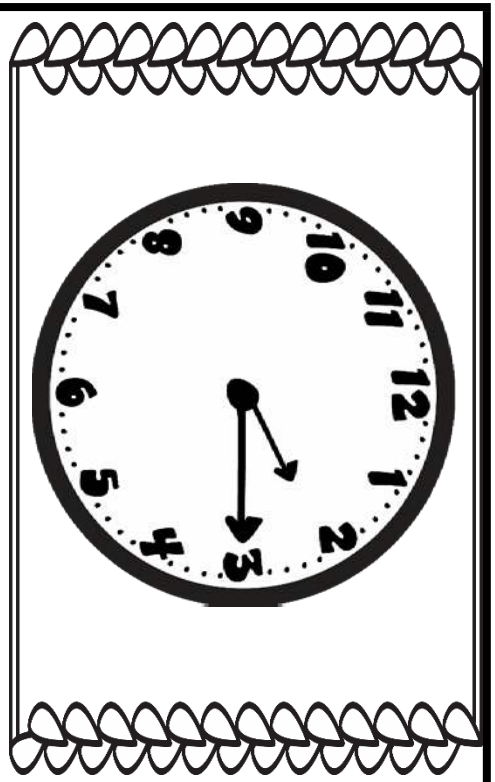
Quarter after 2	
2:15	

1:30	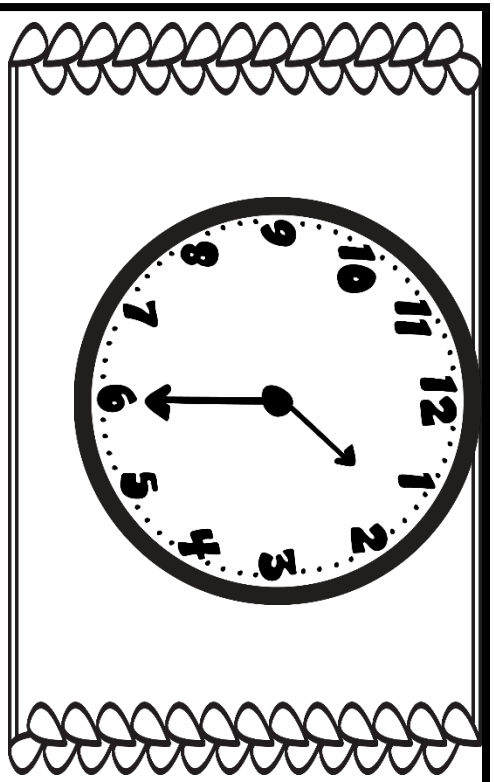
Half past 1	
2:30	

5:05	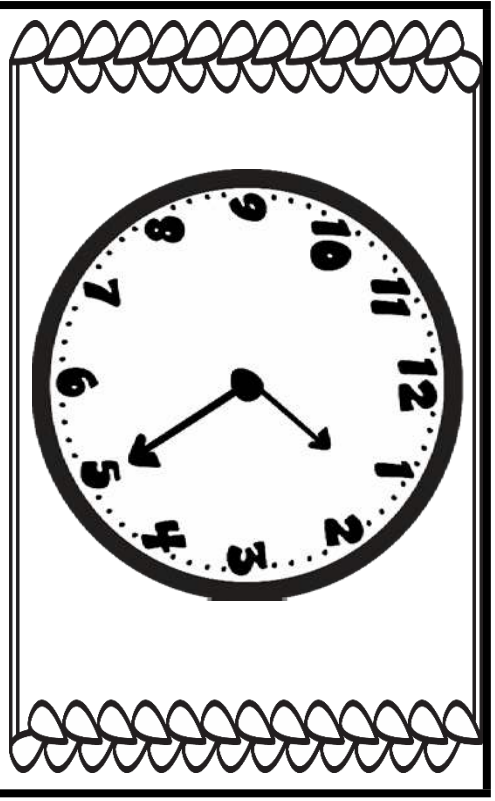
1:25	
2:25	

2:45	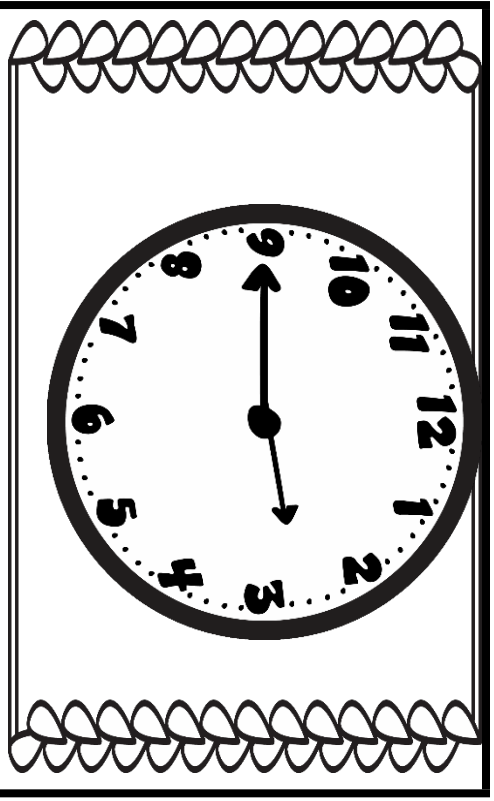
Quarter till 3	
1:45	

4:20	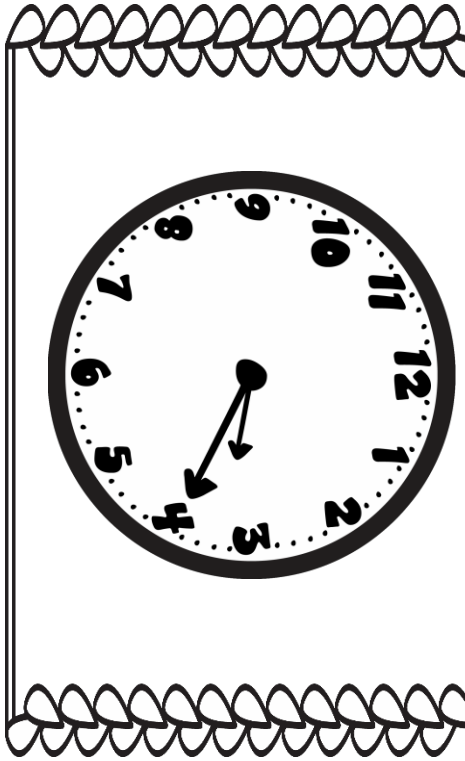
4:15	
3:20	

4:00	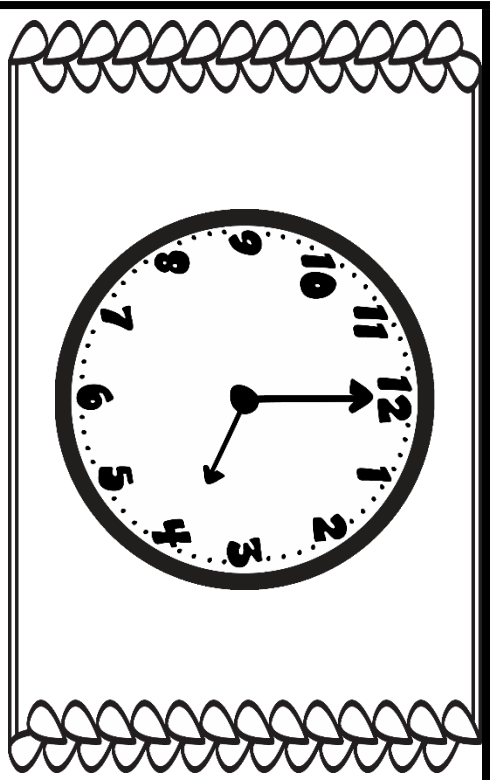
12:04	
12:20	

3:20	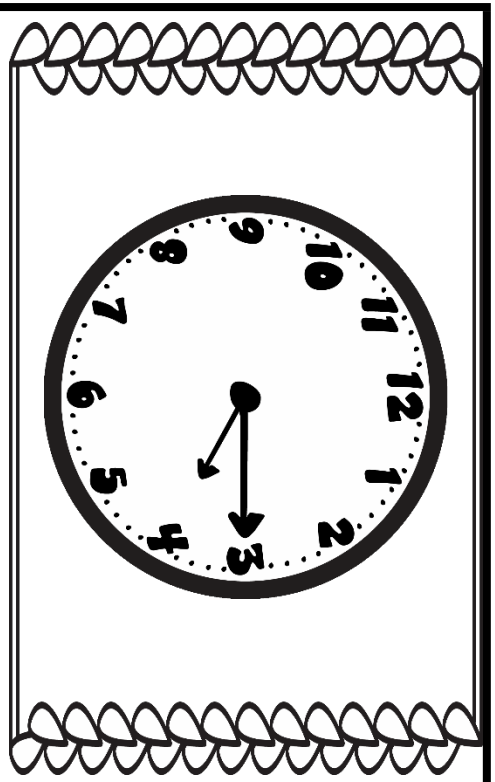
Quarter after 4	
4:15	

3:15	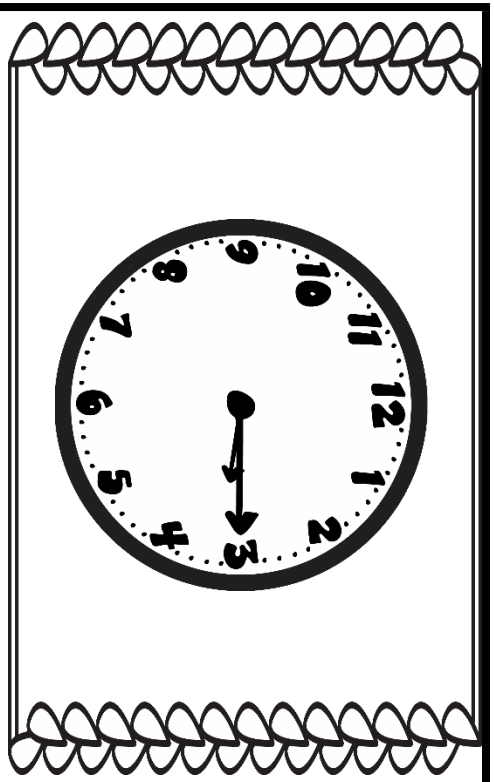
Quarter after 3	
Quarter till 3	

Quarter after 3	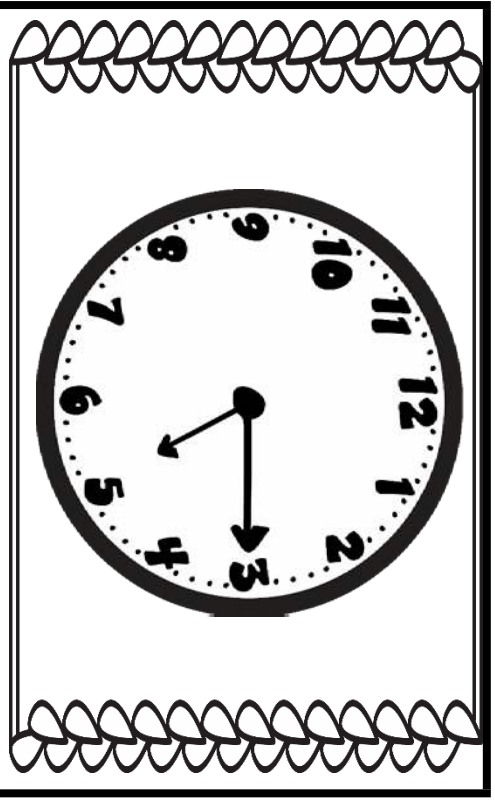
Quarter after 5	
Quarter till 5	

5:30	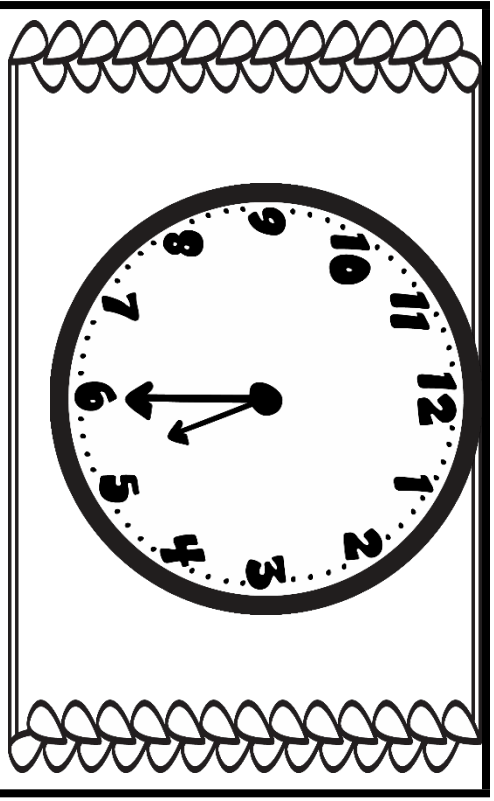
Half past 5	
Half past 6	

6:30	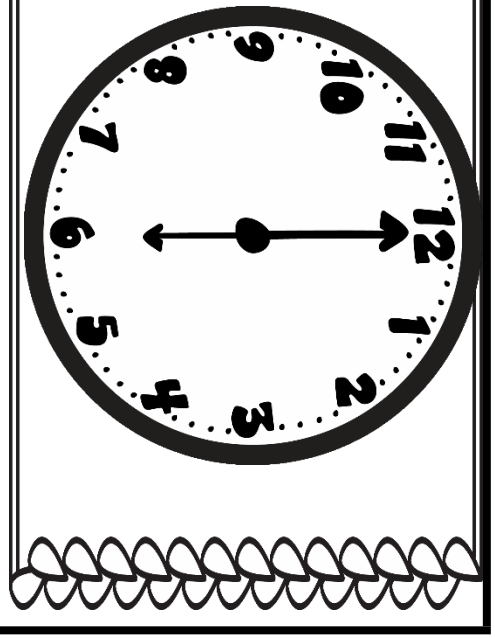
6:00	
5:00	

6:50	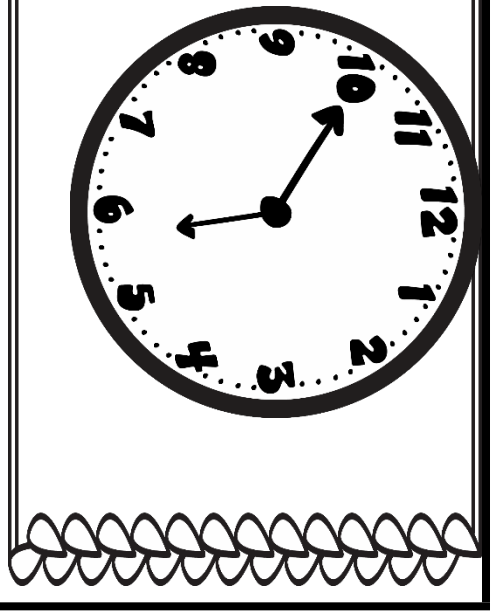
10 till 6	
5:50	

6:25	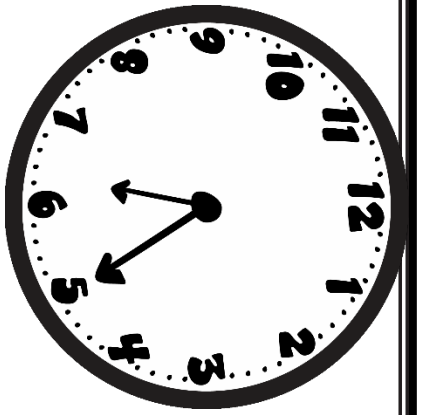
5:30	
7:25	

6:15	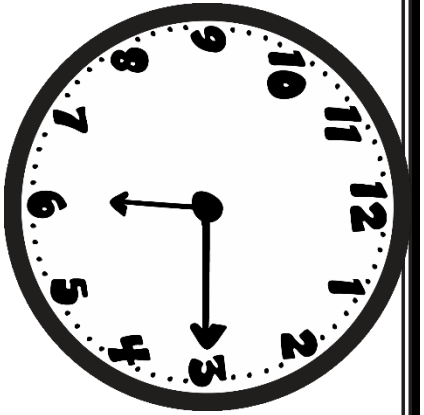
Quarter after 6	
Quarter till 6	

20 till 8	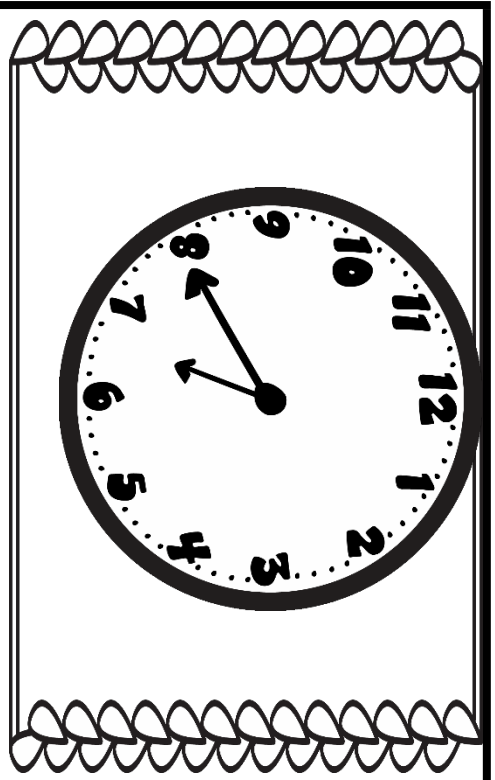
7:40	
6:40	

Half past 6	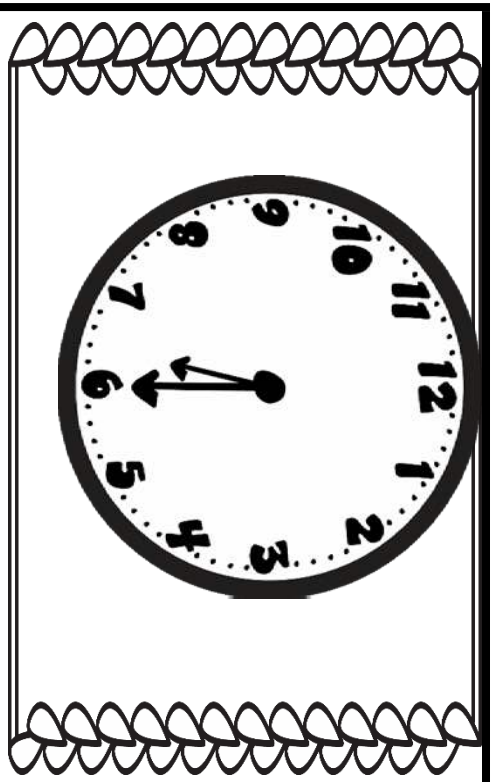
Half past 7	
6:30	

Quarter till 1	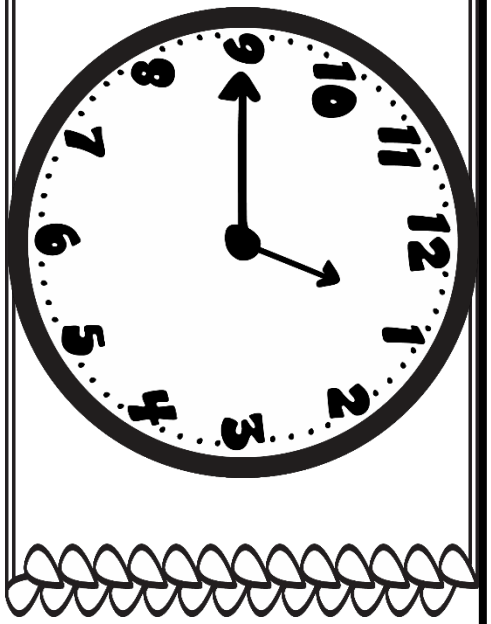
Quarter after 1	
Quarter till 12	

12:30	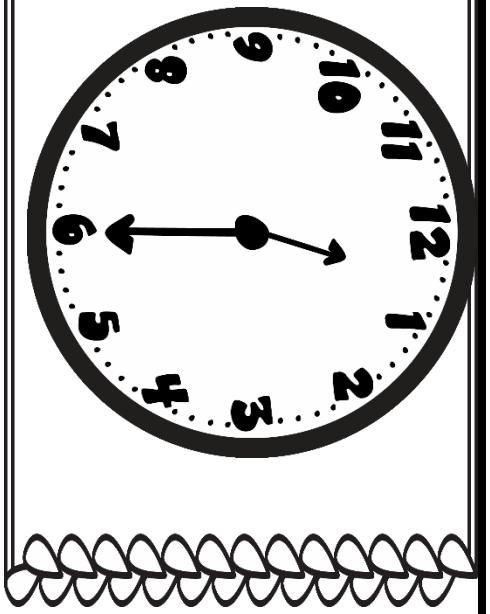
1:30	
6:05	

11:30	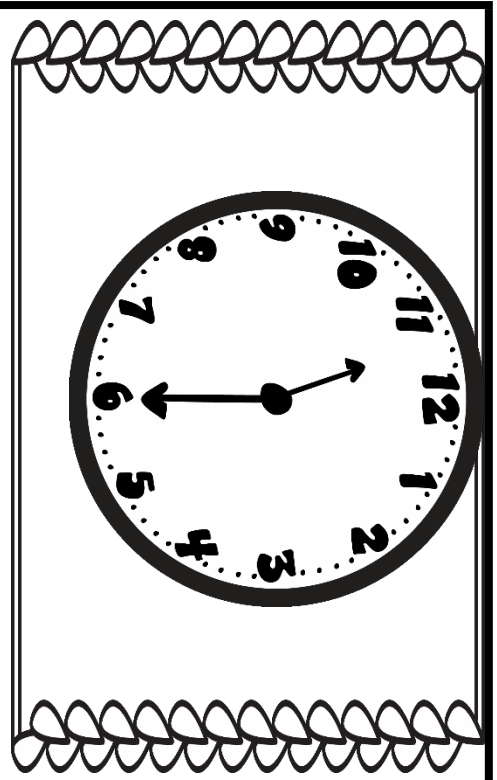
Half past 11	
Half past 10	

11:40	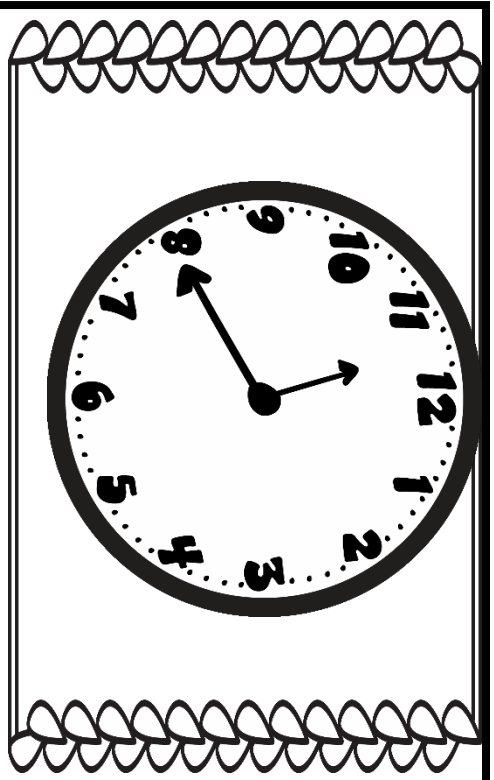
Quarter after 12	
11:45	

12:00

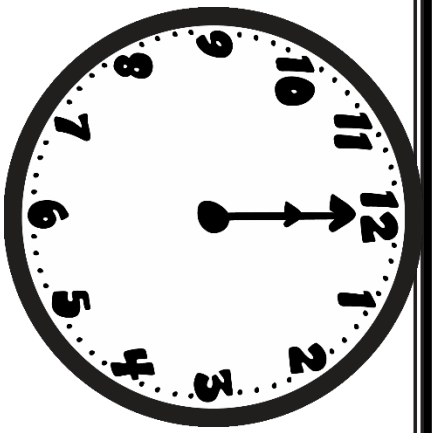

Quarter after 12

Half past 12

11:15

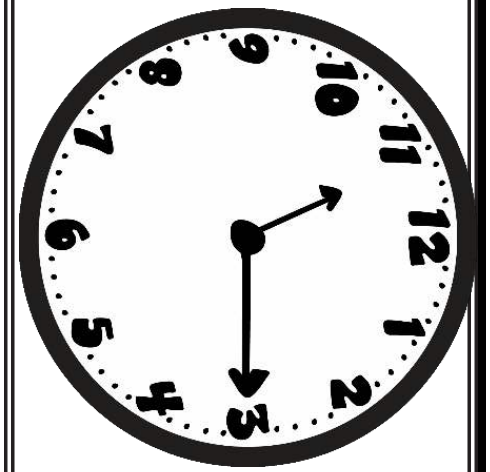

3:55

Quarter after 11

10:55

Quarter till 11

11:50

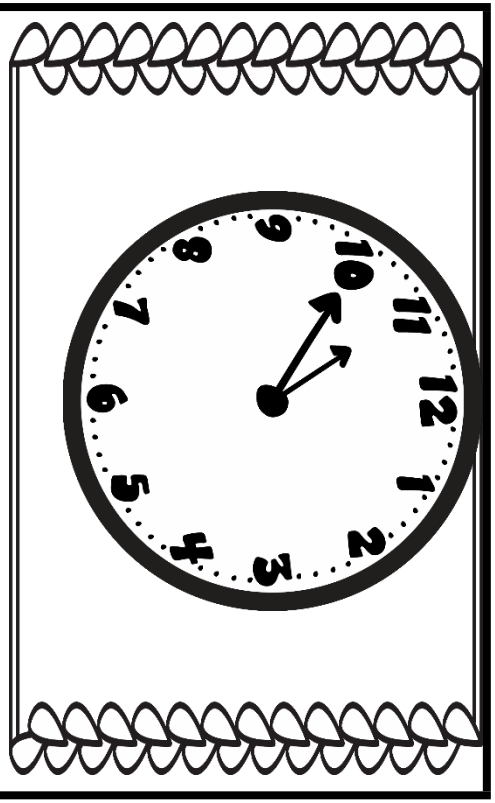

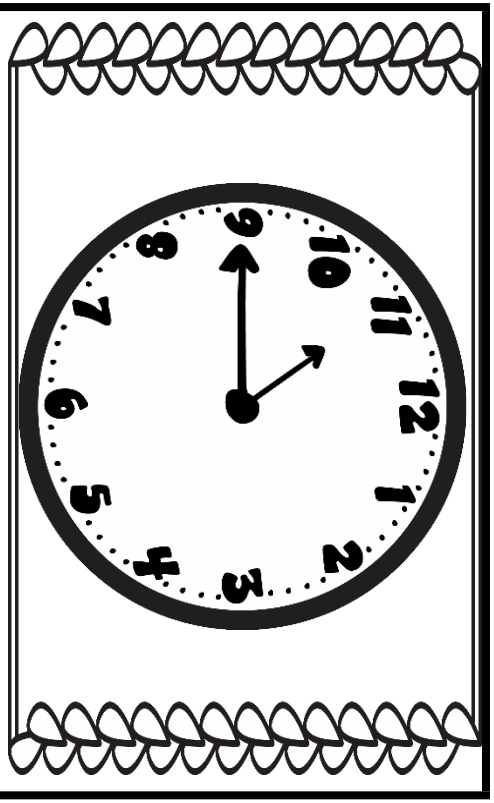

Quarter till 11

Quarter after 11

Half past 11

1:50	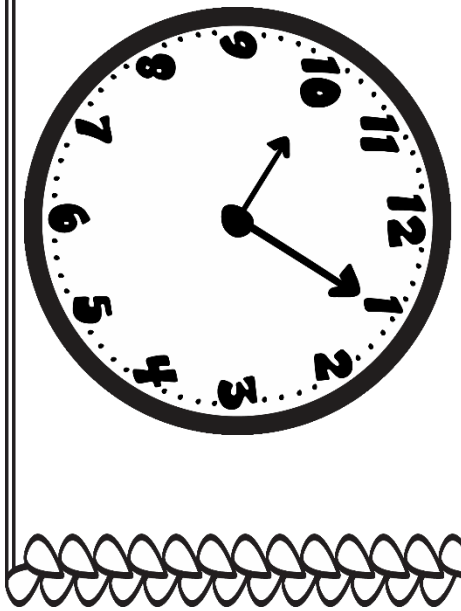
10:05	
Quarter after 10	

Half past 10	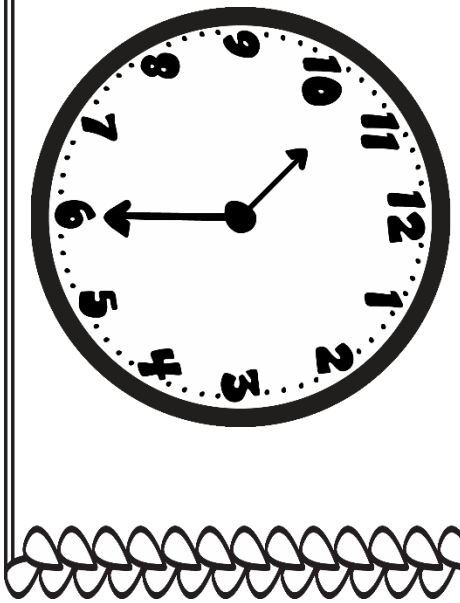
6: 50	
10:30	

7:50	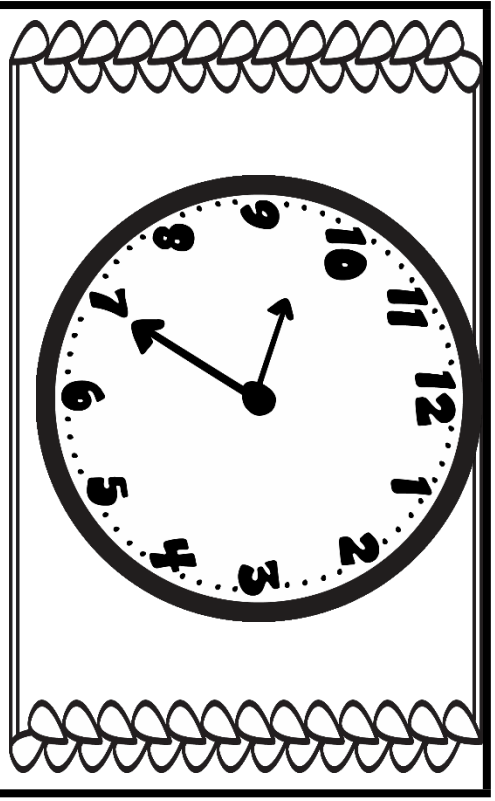
Quarter after 7	
9:35	

9:15	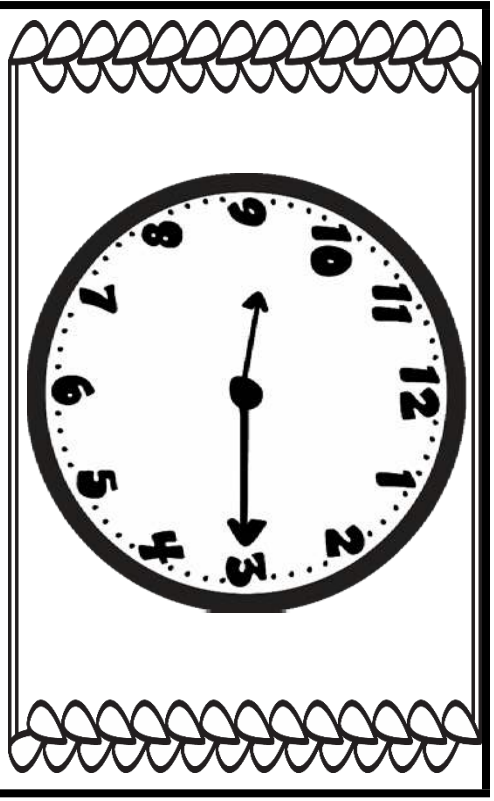
Quarter after 9	
Quarter till 9	

9:55	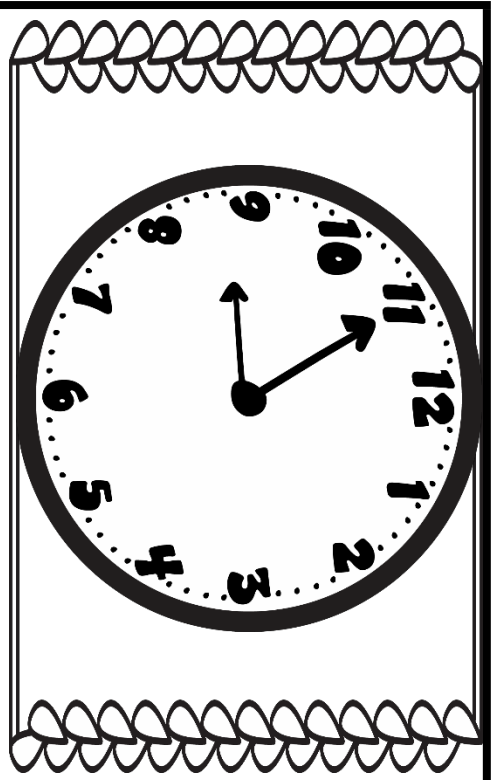
5 till 9	
8:55	

9:00	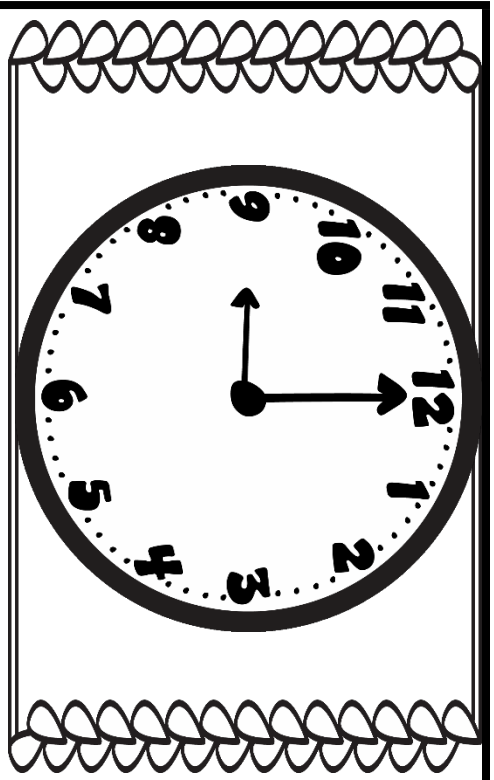
9:30	
Half past 9	

9: 40	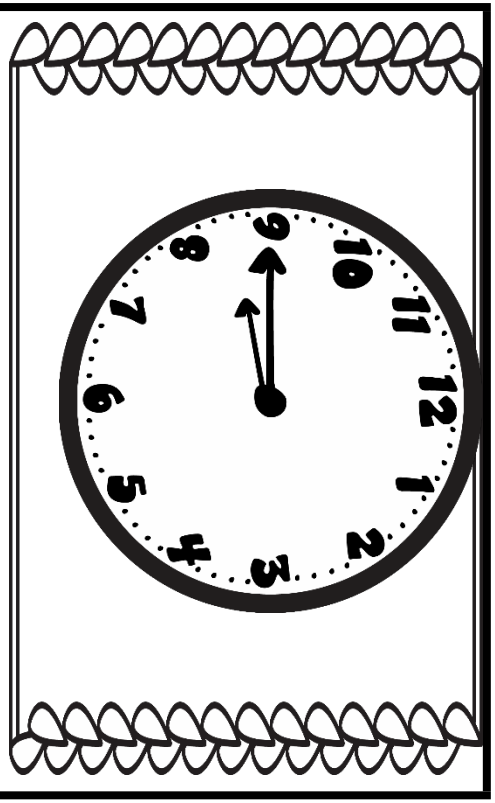
8:45	
9:45	

8:20	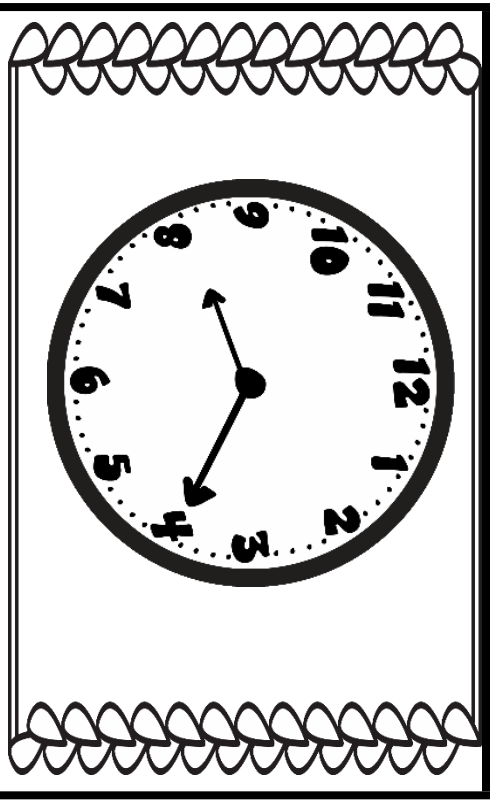
Half past 8	
Quarter after 8	

8:00	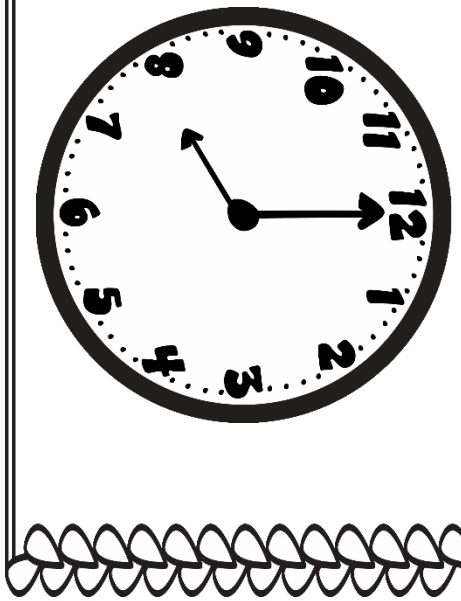
9:00	
7:00	

8:30	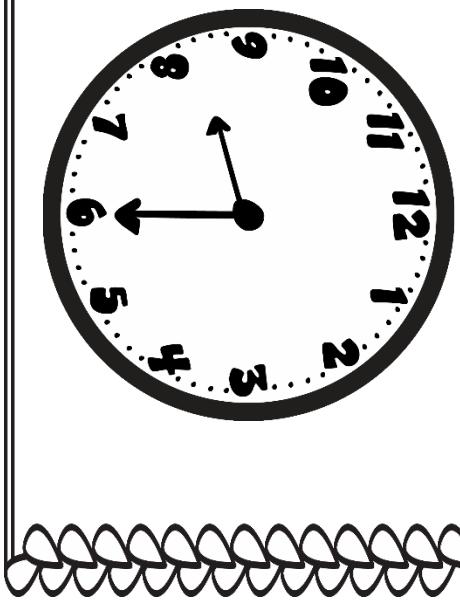
Half past 8	
6:40	

Quarter till 8

Quarter after 9

8:45

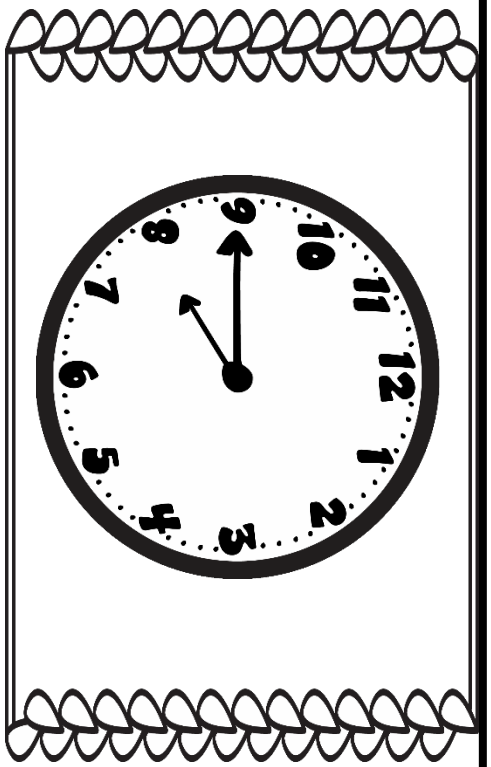

5 till 7

7:55

8:55

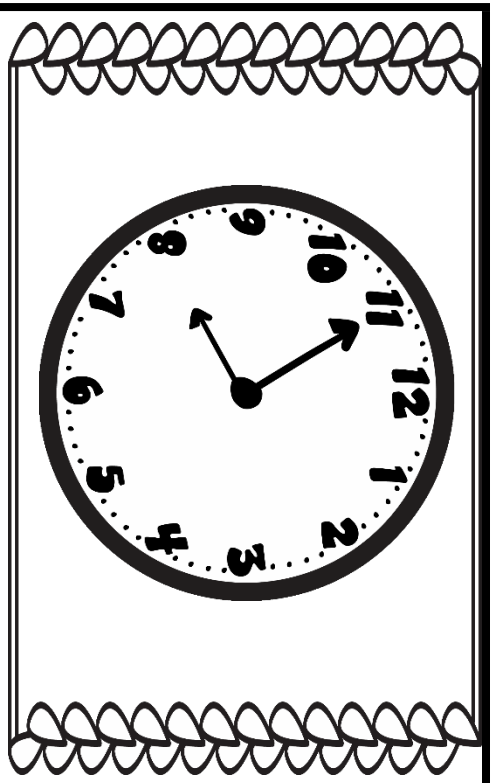

Half past 6	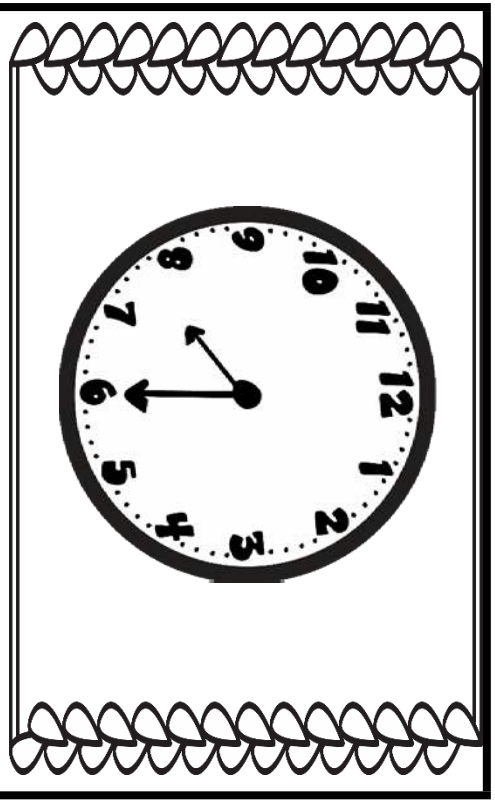
Half past 7	
6:30	

Quarter till 7	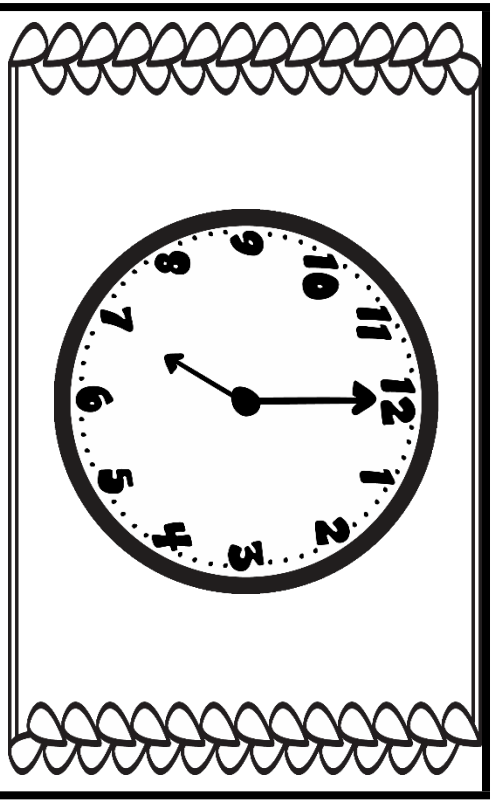
Quarter after 7	
7 o'clock	